Name _____ Date _____

## Telling Time – Half Hour Lesson and Practice

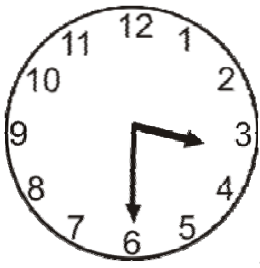

Write the time using the expression half past.

_____

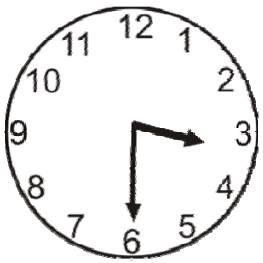

First, find the hour hand. The hour hand is between the 3 and the 4.The hour is 3.

Next, find the minute hand. The minute hand is at 6. It means half past.
When the minute hand points 6 it shows half past always.

This clock shows half past 3

____Half past 3____

Practice Problems

1

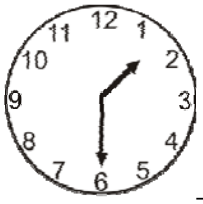


_____

2

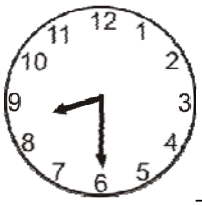


_____

Tons of Free Math Worksheets at: © www.mathworksheetsland.com