Name _____ Date _____

Telling Time – By Thirty Minutes Practice Worksheet

What time is it? Answer using digits and a colon (for example, *11:30*).

1	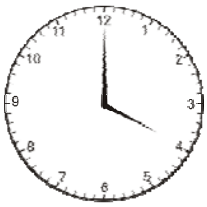 _____	2	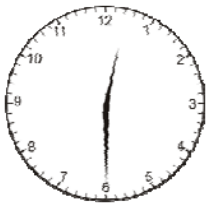 _____
3	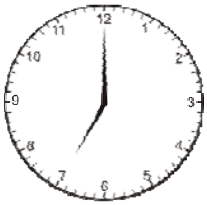 _____	4	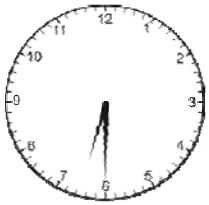 _____
5	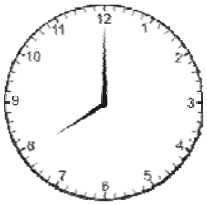 _____	6	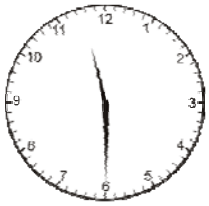 _____
7	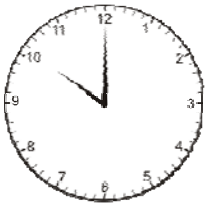 _____	8	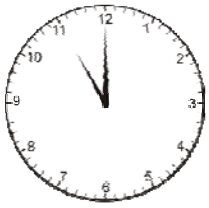 _____
9	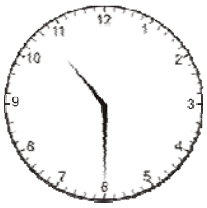 _____	10	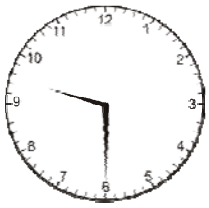 _____

Tons of Free Math Worksheets at: © www.mathworksheetsland.com