


Name _____

Date _____


Multiplication as Repeated Addition - Independent Practice Worksheet

Write each problem as an addition and multiplication problem to find the total number of objects in each set.

1.



2.



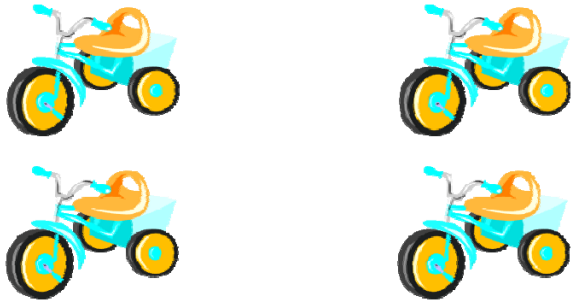
3.



Name _____

Date _____


4.



5.



6.




7.



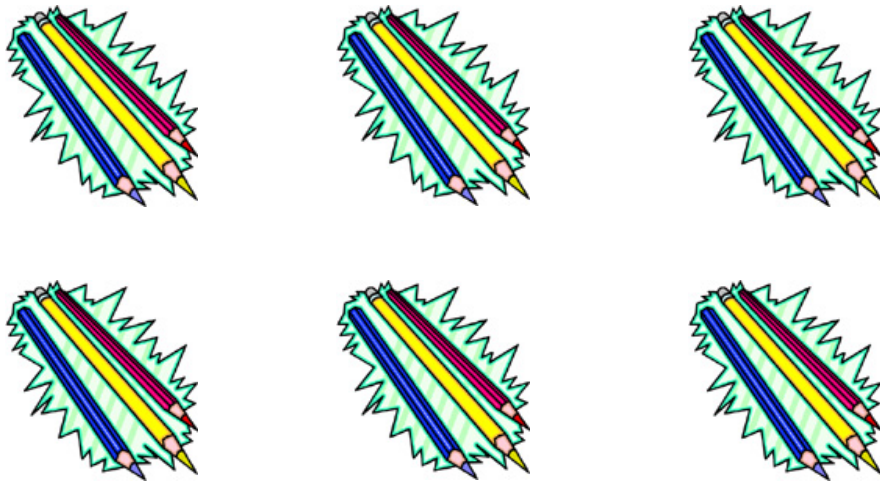
Name _____

Date _____

8.



9.



10.

