Name _____ Date _____

Who Weighs More or Less - Independent Practice Worksheet

Complete all the problems.

1)

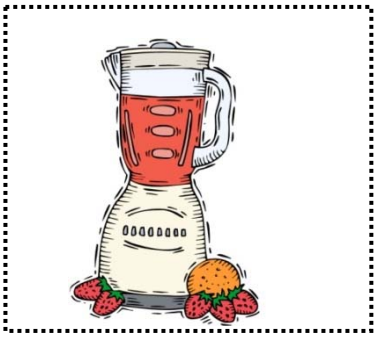

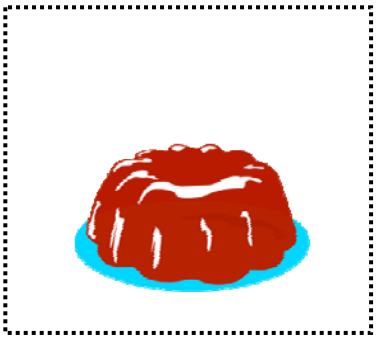

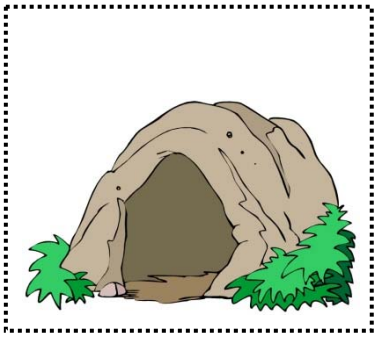

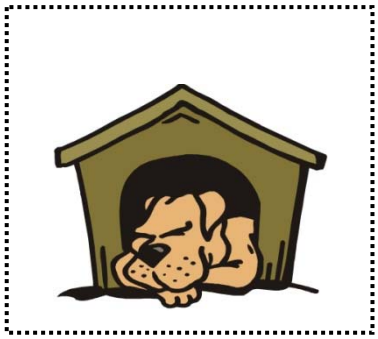

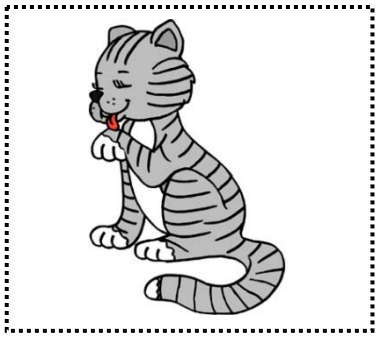

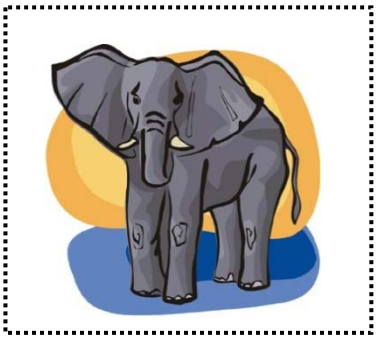

Circle the item that weighs more in each row.

Tons of Free Math Worksheets at: © www.mathworksheetsland.com

Name _____ Date _____

2)

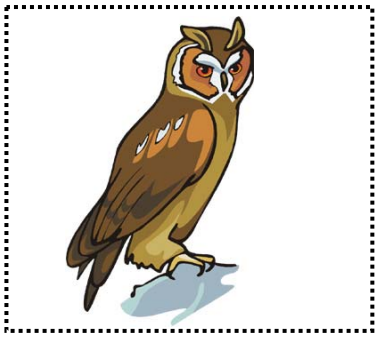

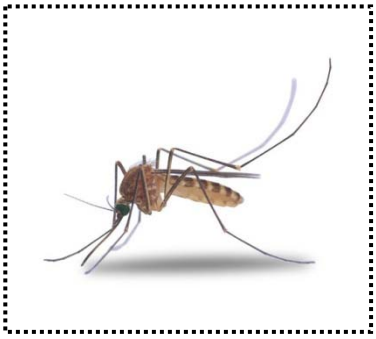

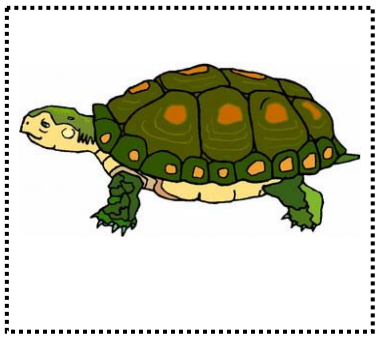

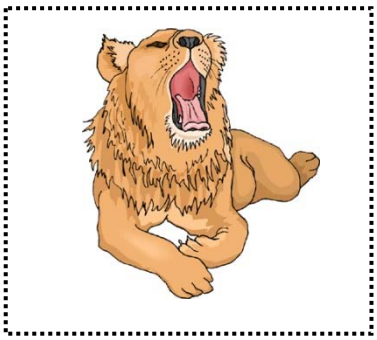

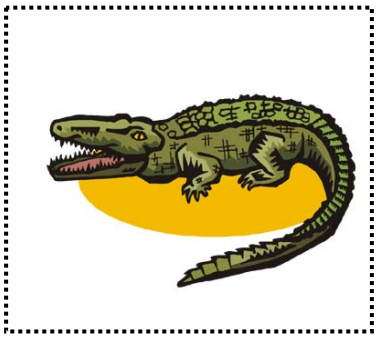

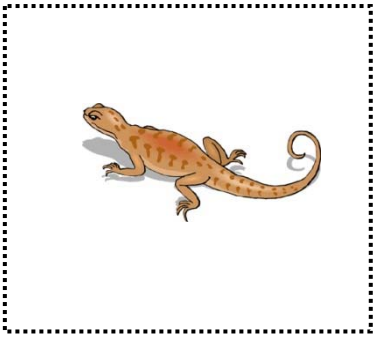

Circle the item that weighs more in each row.

Name _____ Date _____

3)

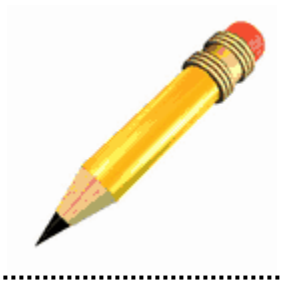

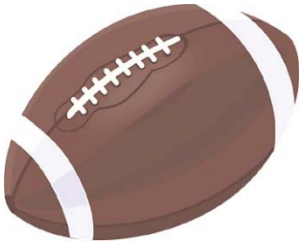

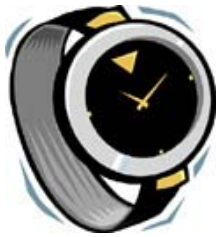

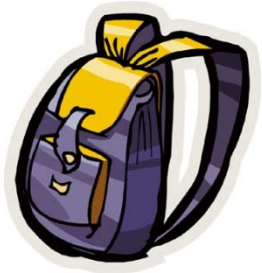

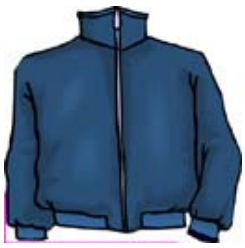

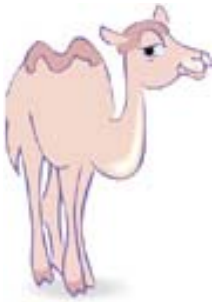

Circle the item that weighs more in each row.

Tons of Free Math Worksheets at: © www.mathworksheetsland.com

Name _____ Date _____

4)

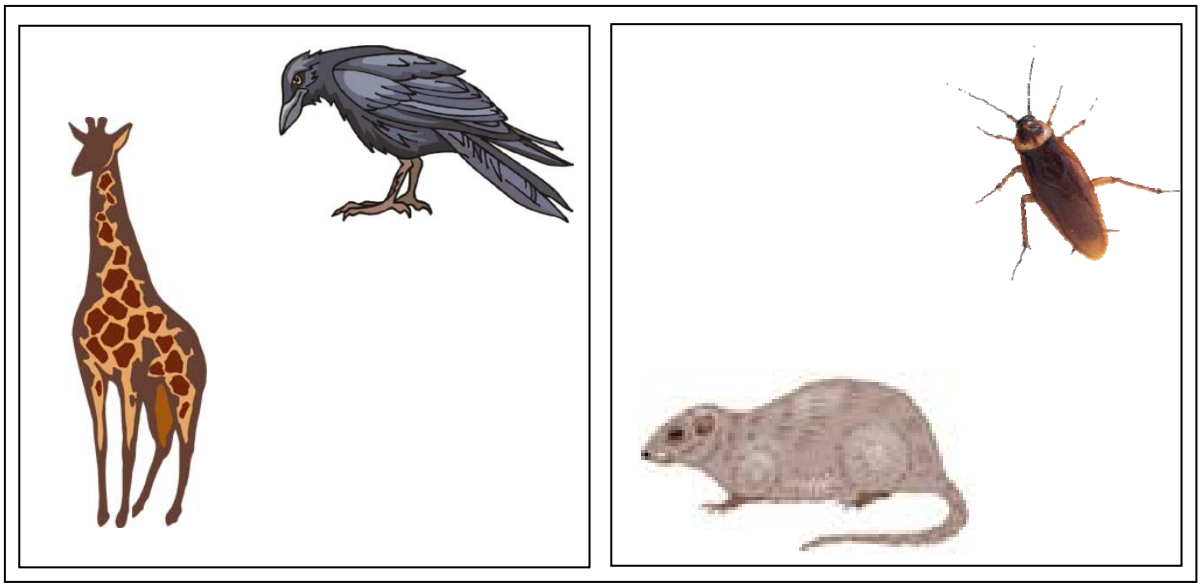

Circle the item that weighs less in each column.

5)

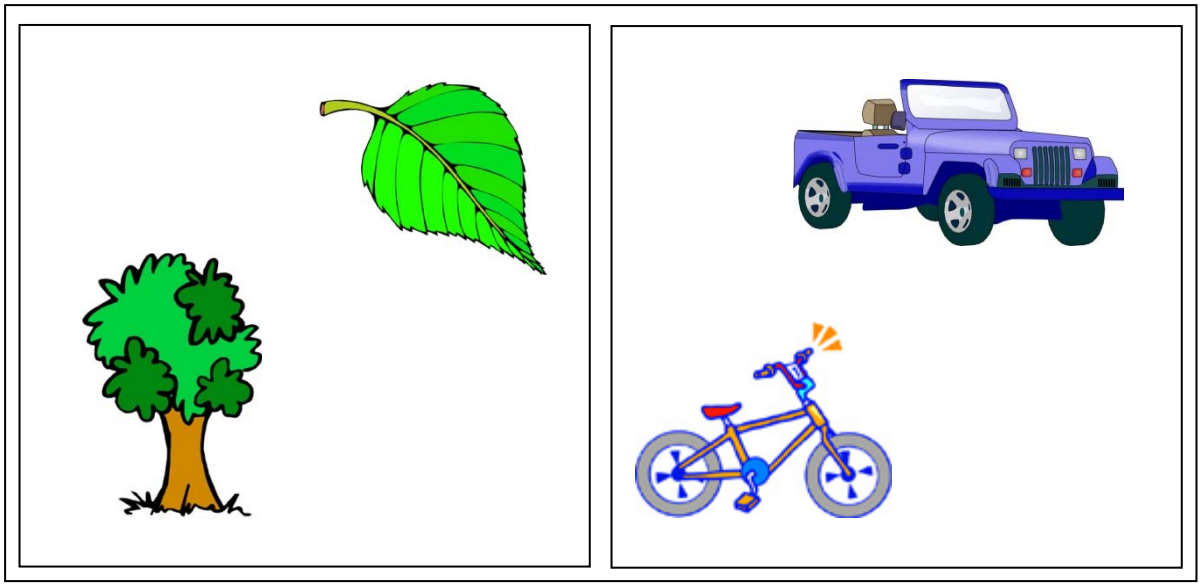

Circle the item that weighs less in each column.

Tons of Free Math Worksheets at: © www.mathworksheetsland.com

Name _____ Date _____

6)

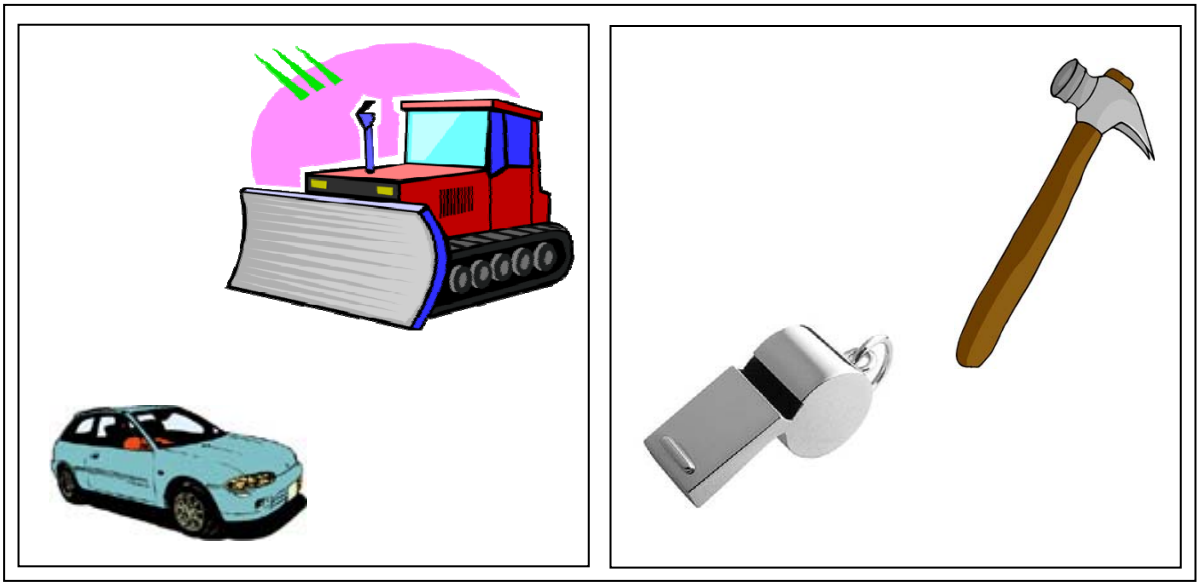

Circle the item that weighs less in each column.

7)

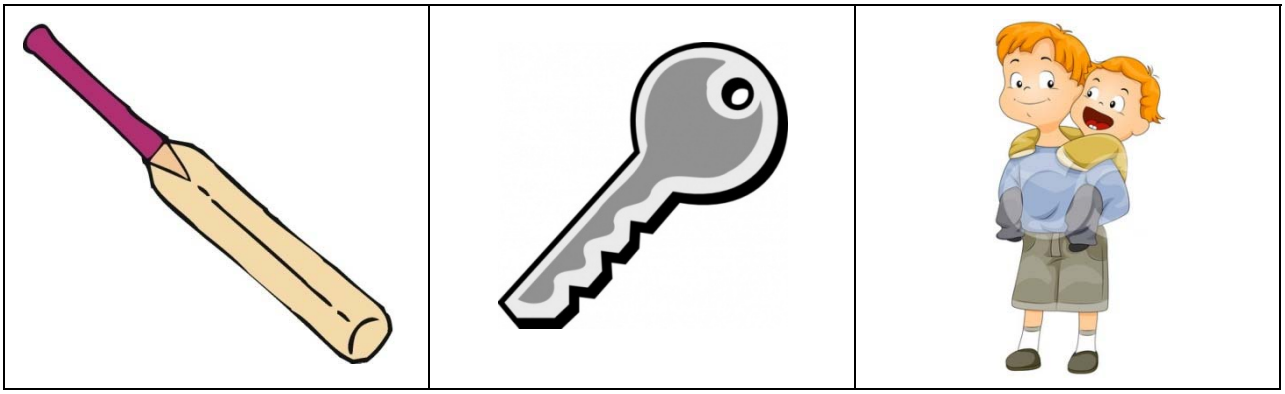

Write the numbers 1, 2, and 3 to order the objects from heaviest to lightest.

Tons of Free Math Worksheets at: © www.mathworksheetsland.com

Name _____ Date _____

8)

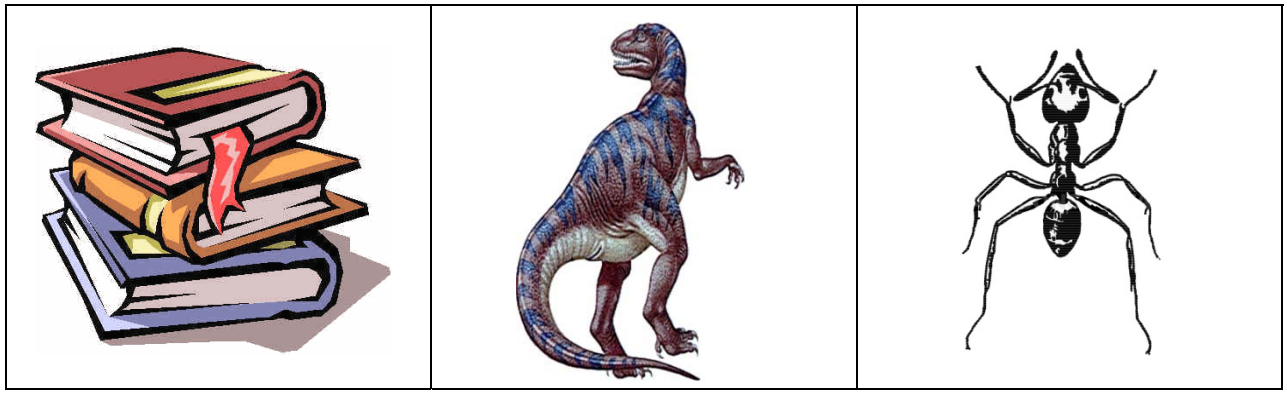

Write the numbers 1, 2, and 3 to order the objects from heaviest to lightest.

9)

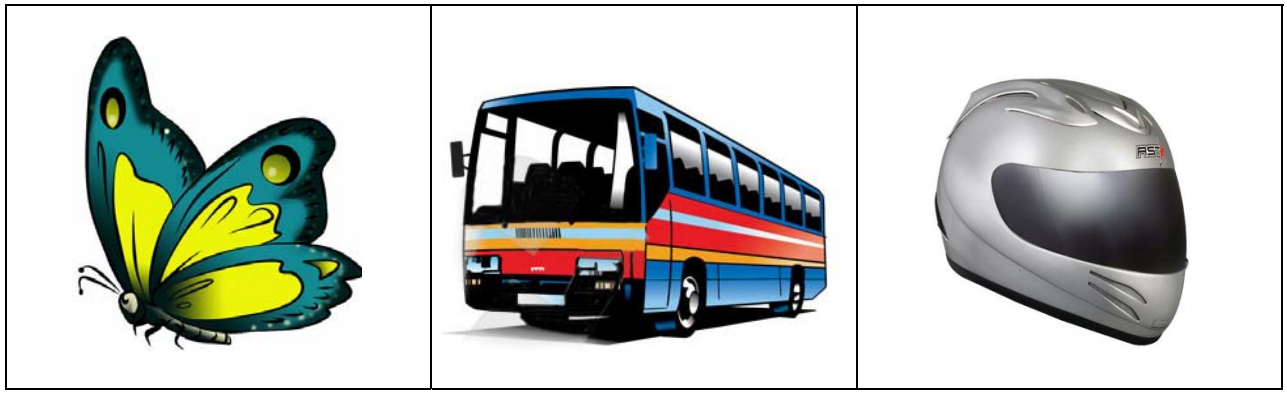

Write the numbers 1, 2, and 3 to order the objects from heaviest to lightest.

Tons of Free Math Worksheets at: © www.mathworksheetsland.com

Name _____ Date _____

10) Write the numbers 1, 2, and 3 to order the objects from heaviest to lightest.

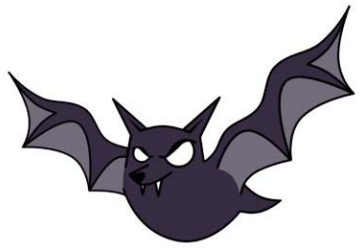	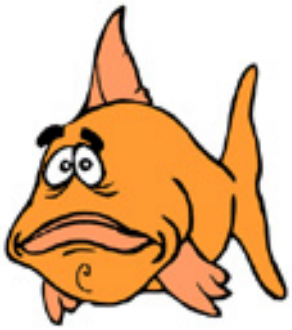	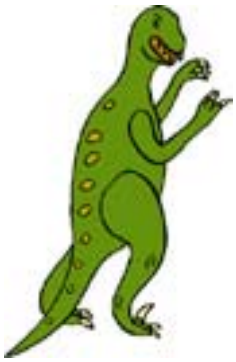

Tons of Free Math Worksheets at: © www.mathworksheetsland.com