Name _____ Date _____

Who Weighs More or Less - Guided Lesson

Complete the following problems:

1)

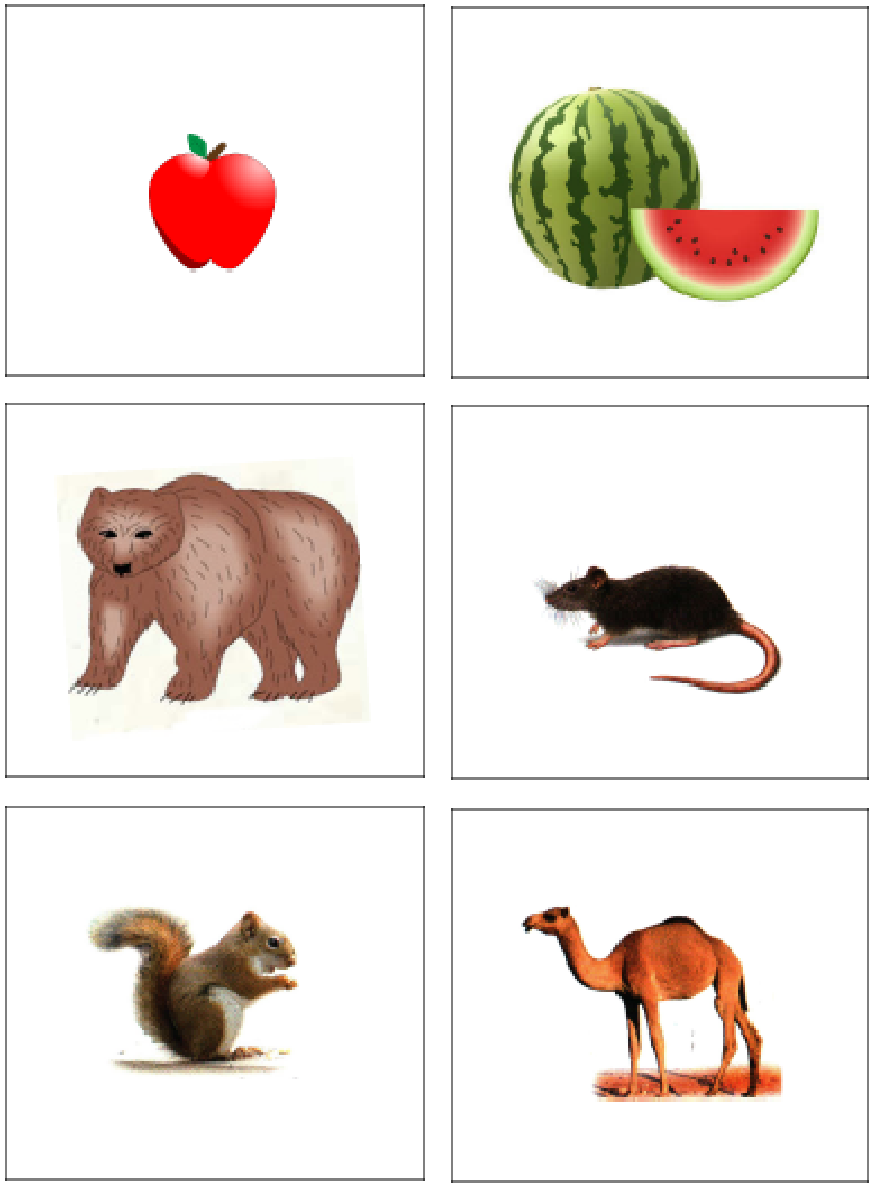

Circle the item that weighs more in each row.

Tons of Free Math Worksheets at: © www.mathworksheetsland.com

Name _____ Date _____

2)

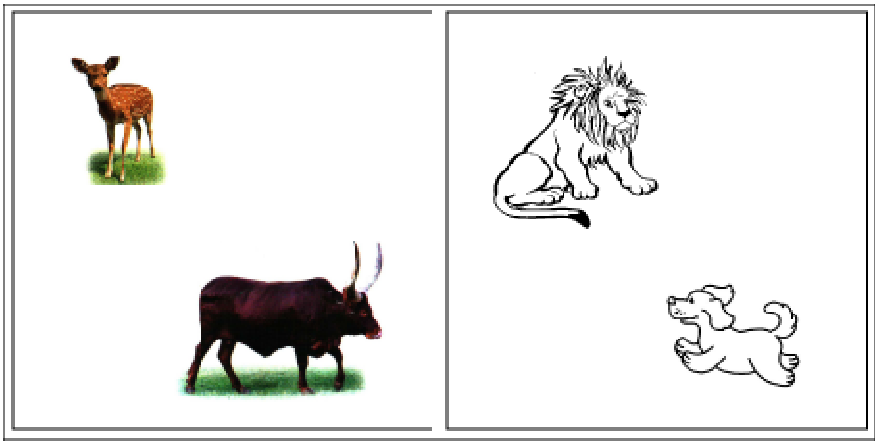

Circle the item that weighs less in each column.

3)

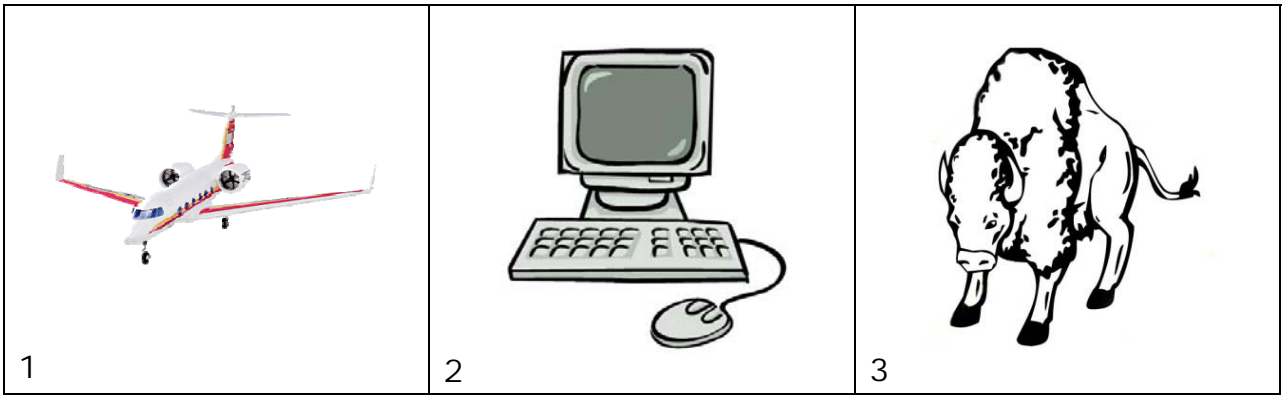

Write the numbers 1, 2, and 3 to order the objects from heaviest to lightest.

Tons of Free Math Worksheets at: © www.mathworksheetsland.com