Name _____ Date _____

Reading Graduated Cylinders Worksheet

Color the cup to fill it to the correct measurement.

1	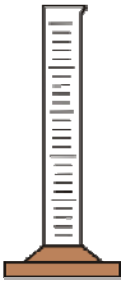 120 ml	2	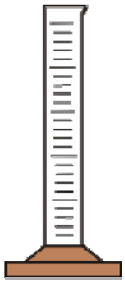 500 ml
3	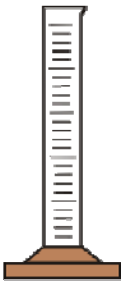 320 ml	4	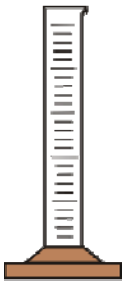 120 ml
5	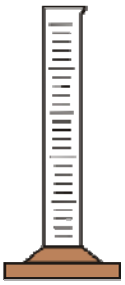 480 ml	6	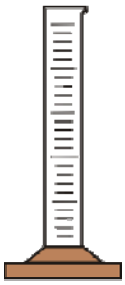 200 ml
7	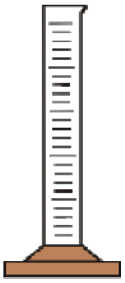 340 ml	8	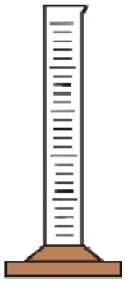 160 ml
9	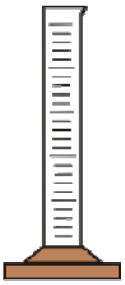 400 ml	10	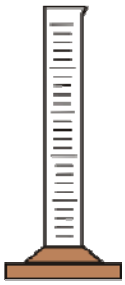 300 ml

Tons of Free Math Worksheets at: © www.mathworksheetsland.com