Name _____ Date _____

Measuring Liquid Volume - Guided Lesson Explanation

Explanation#1

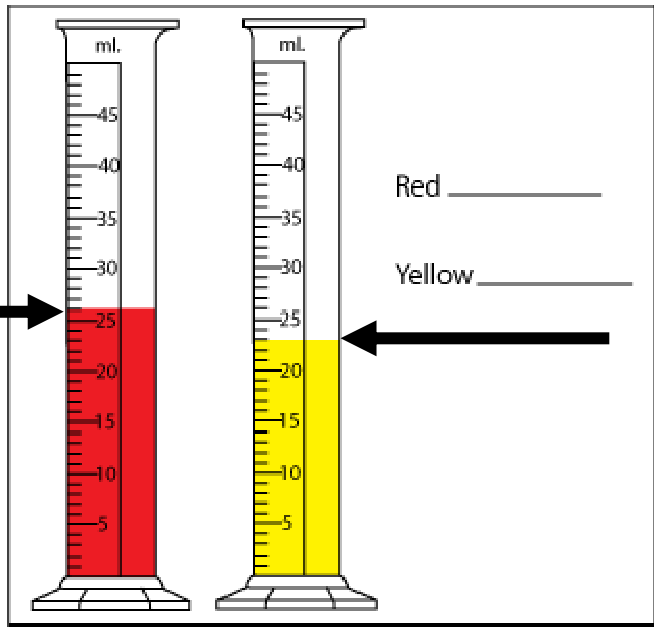

As we can see that in Red have 26ml liquid and in Yellow have 23 ml liquid.

The answer is

Red = 26 ml.

Yellow = 23 ml.

Explanation#2

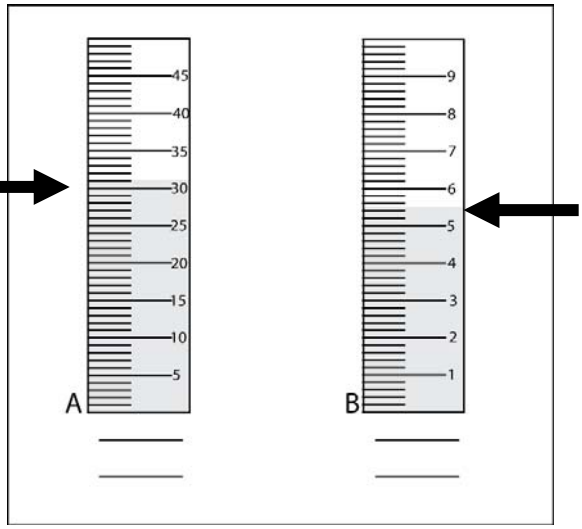

As we can see that in cylinder A have 31 ml liquid and in cylinder B have 5.5 ml liquid.

The answer is

A= 31 ml. B= 5.5 ml.

Explanation#3

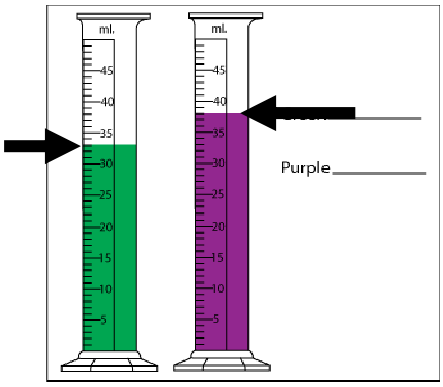

As we can see that in Green have 33 ml liquid and in Purple have 38 ml liquid.

The answer is

Green = 33 ml.

Purple = 38 ml.

Tons of Free Math Worksheets at: © www.mathworksheetsland.com