Name _____ Date _____

Above and Below, Left and Right - Step-by-Step Lesson

a)

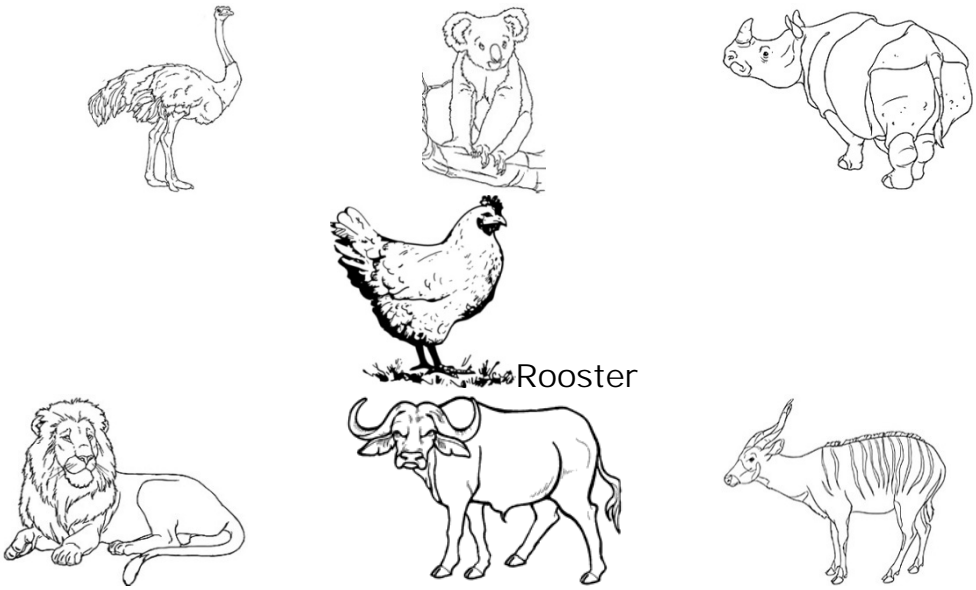

Circle all the objects above the Rooster. Draw a rectangle around all the objects below the rooster.

b)

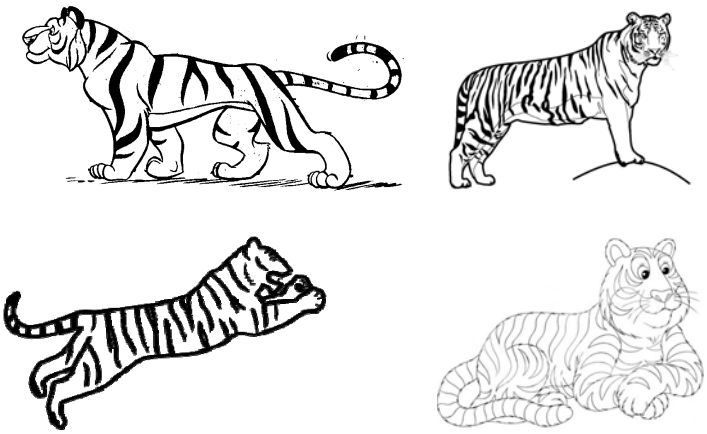

Circle the Tiger that is facing to the left.

Tons of Free Math Worksheets at: © www.mathworksheetsland.com

Name _____ Date _____

Explanation:

This lesson covers basic direction and position. If you look at the chart below we sum up the directional position.

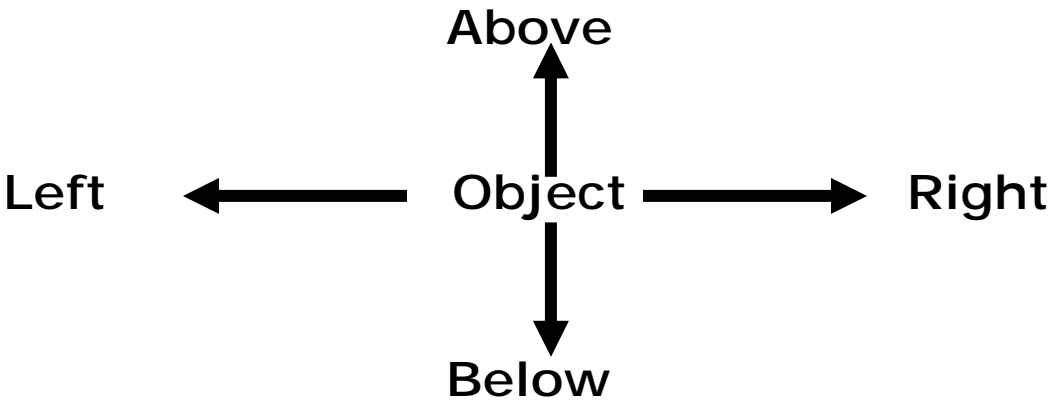

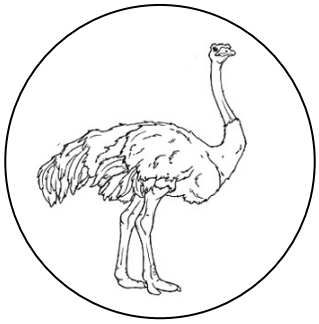

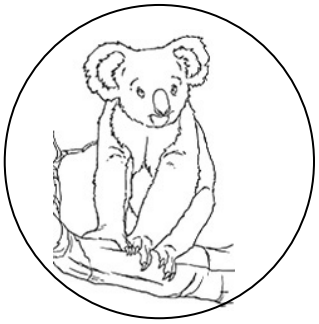

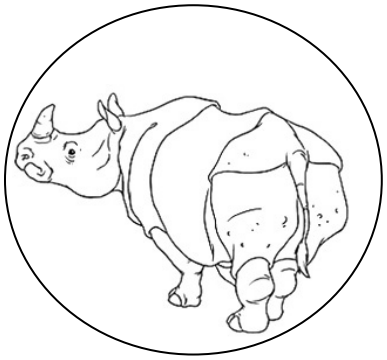

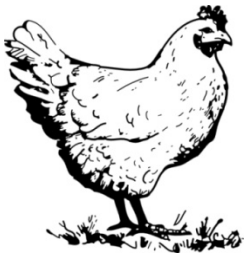

Rooster

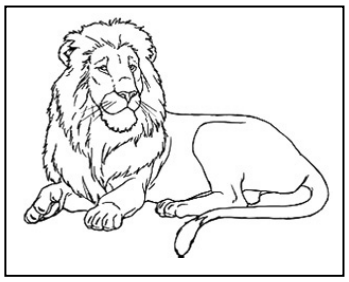

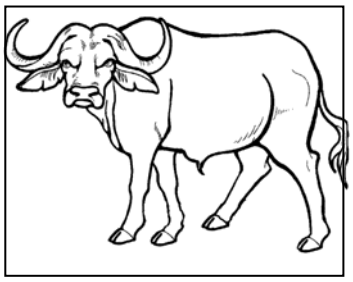

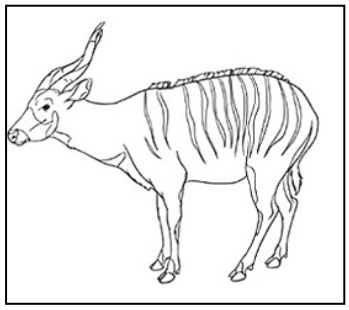

Tons of Free Math Worksheets at: © www.mathworksheetsland.com

Name _____ Date _____

Left ←

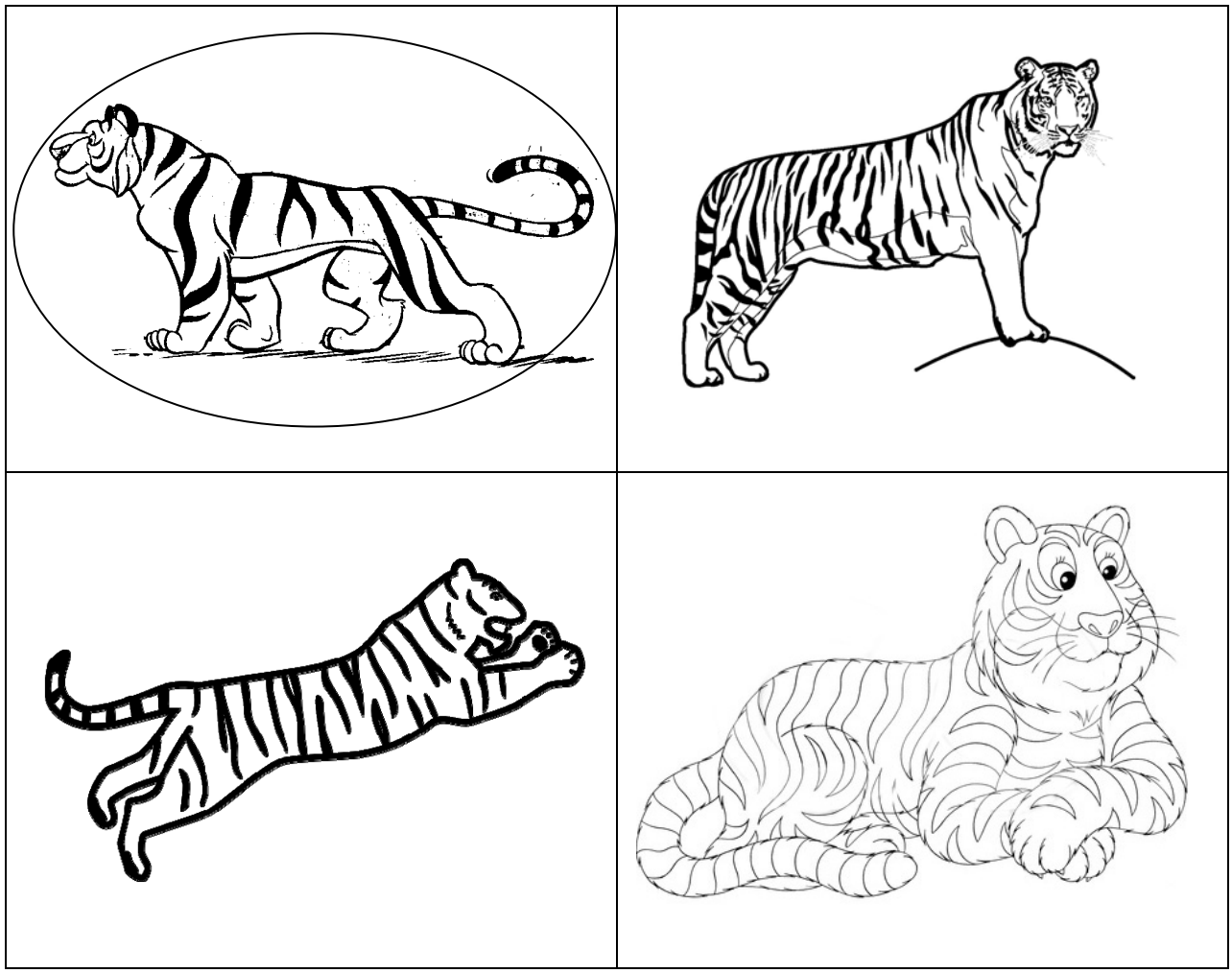

Use your left hand to find the left facing tiger.

Tons of Free Math Worksheets at: © www.mathworksheetsland.com