Name _____ Date _____

Line Graph Fill In Worksheet

1	Add a label for the vertical axis that says Sale of Cinema Tickets.	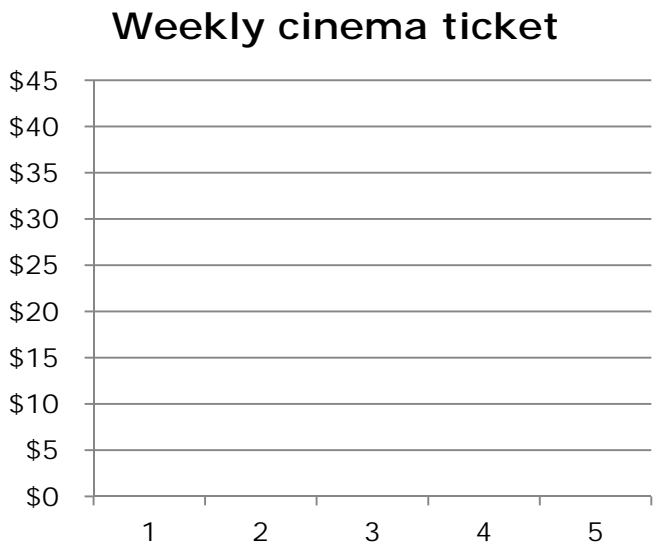
2	Add a label for the horizontal axis that says week.	
3	Draw the graph (Points and lines).	
4	Count no. of weeks on which no. of tickets sold was less than 28.	
5	In which week, the sale of tickets was minimum.	
6	Add a label for the horizontal axis that says Years.	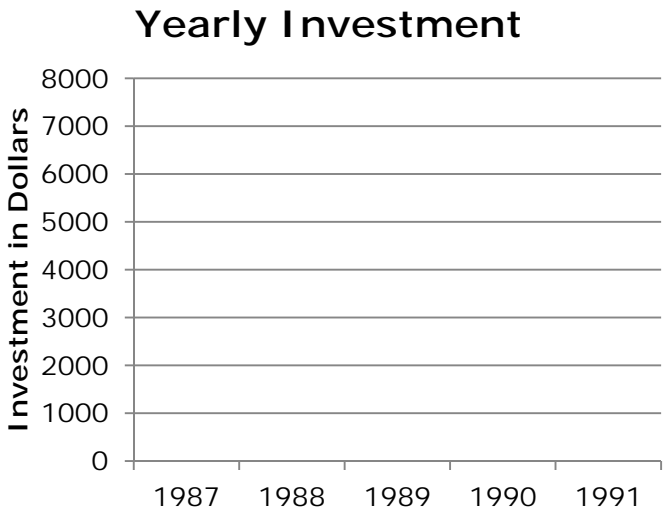
7	Count no. of years having investment more than 5000 dollar.	
8	Draw the graph (Points and lines).	
9	In which year was the investment highest?	
10	On which year the investment was lowest?	

Tons of Free Math Worksheets at: © www.mathworksheetsland.com

Name _____ Date _____

Answer Key

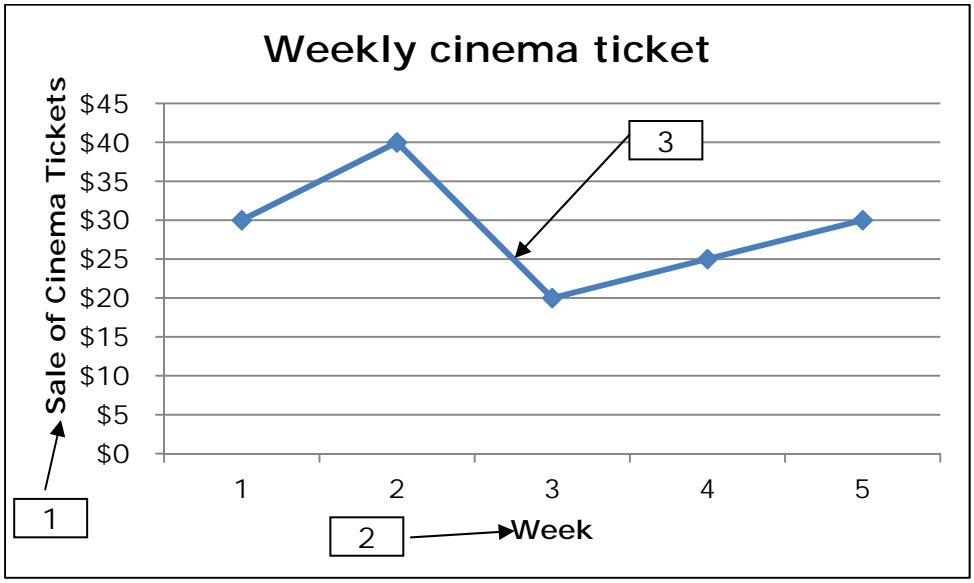

4 2 5 3

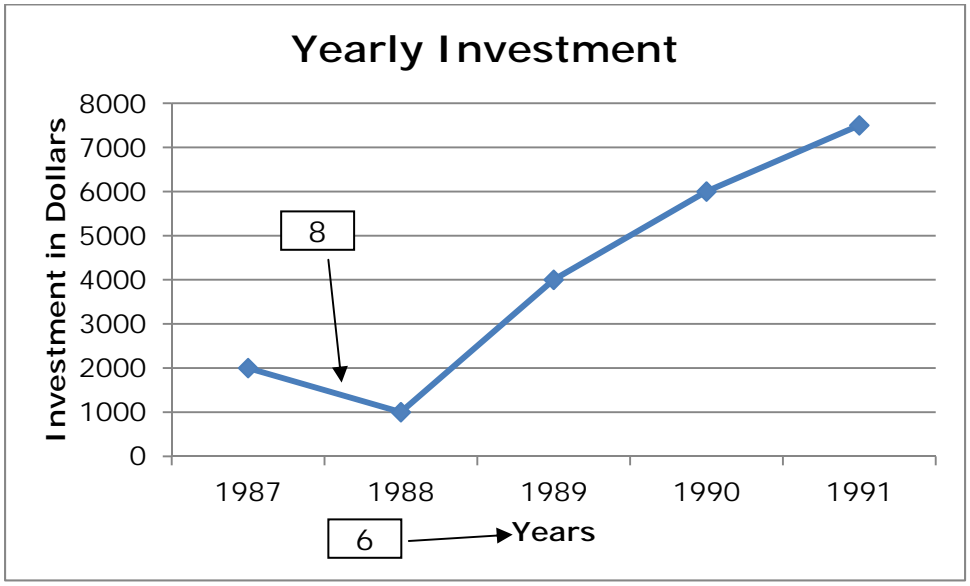

7 2 9 1991

10 1988

Tons of Free Math Worksheets at: © www.mathworksheetsland.com