Name _____ Date _____

Horizontal Bar Charts - Independent Practice Worksheet

Complete all the problems. Make sure to draw pictures to help you solve the problems.

A.

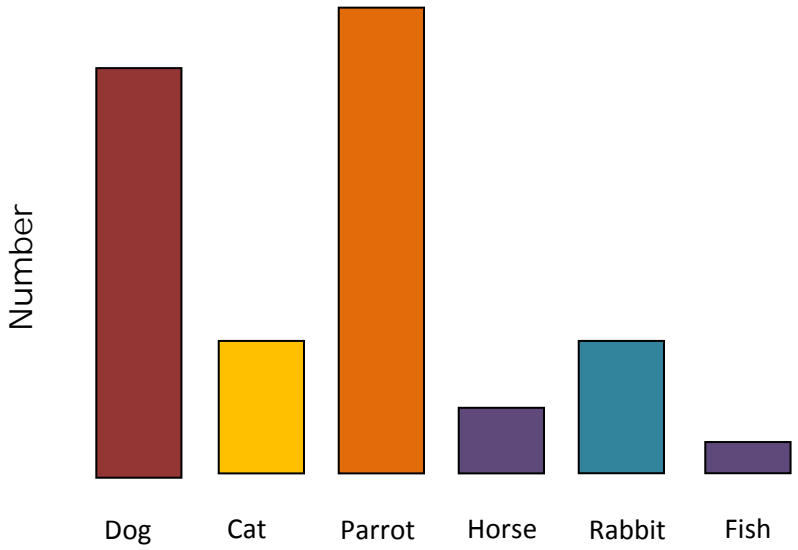

1. Which is the most popular animal?

2. Which is the least popular animal?

3. Which two animals are equally as popular?

4. Which is more popular, rabbits and horses?

Tons of Free Math Worksheets at: © www.mathworksheetsland.com

Name _____ Date _____

B.

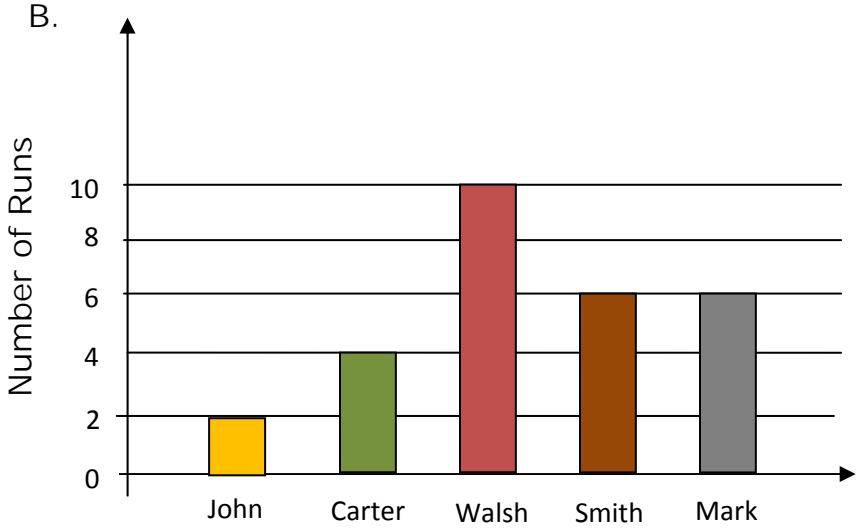

5. How many runs did Smith scored?

6. Who scored the most runs?

7. Who scored the least runs?

8. Which two players scored same number of runs?

9. How many more runs did Carter than John?

10. List the players in order from fewest runs to most runs?

Tons of Free Math Worksheets at: © www.mathworksheetsland.com