Plotting Line Segments on Coordinate Planes Worksheet 2

Name _____ Score _____

Plot each set of ordered pairs. Join the points and find the length of the line segment.

1)

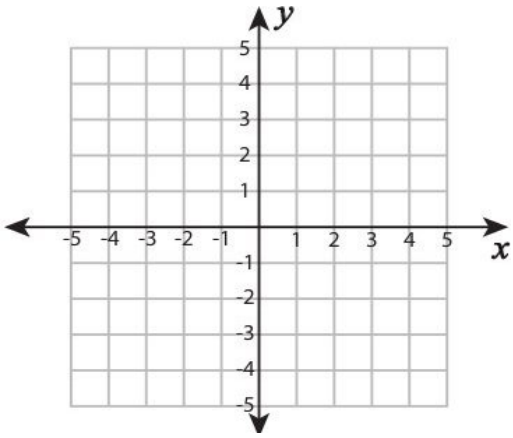

(-3,1), (-4,1)

Length of the line segment = _____

2)

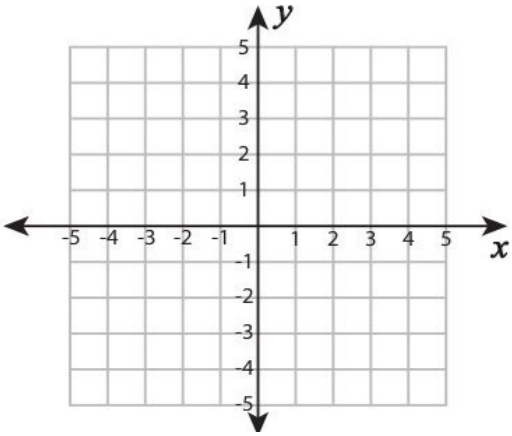

(-4,3), (3,3)

Length of the line segment = _____

3)

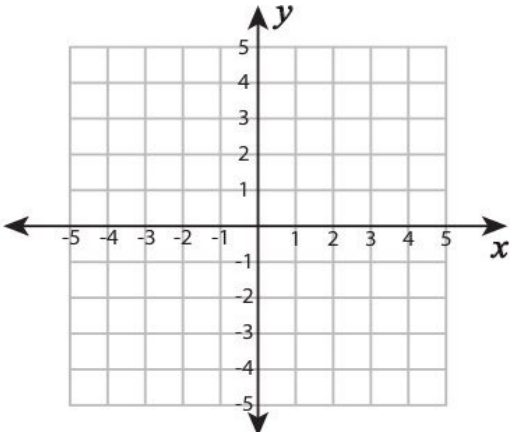

(-4,2), (-4,-4)

Length of the line segment = _____

4) (-1,-3), (3,-3)

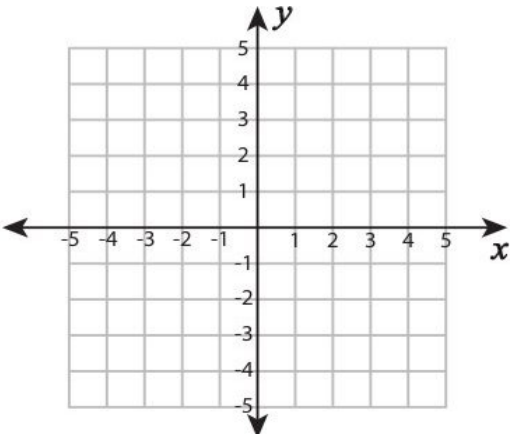

Length of the line segment = _____

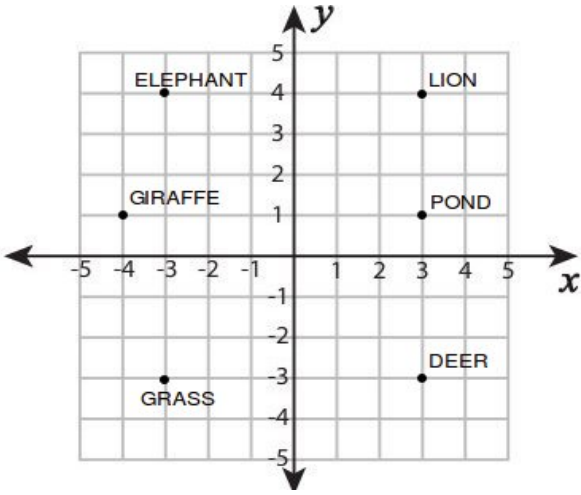

5) How far an elephant is away from the grass?

_____

6) Which is closer to the pond, giraffe or deer?

_____

7) How many units does the lion move to catch the deer? _____

Tons of Free Math Worksheets at: © www.mathworksheetsland.com