Complementary and Supplementary Angles Guided Lesson

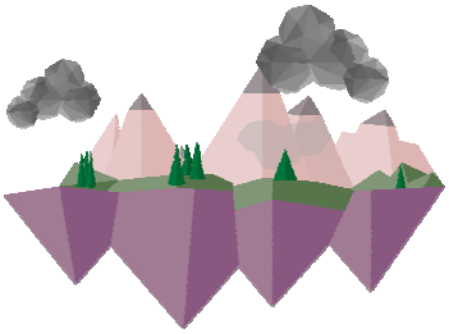

Find the missing value marked x. Assume that all horizontal lines a perfectly straight.

1.

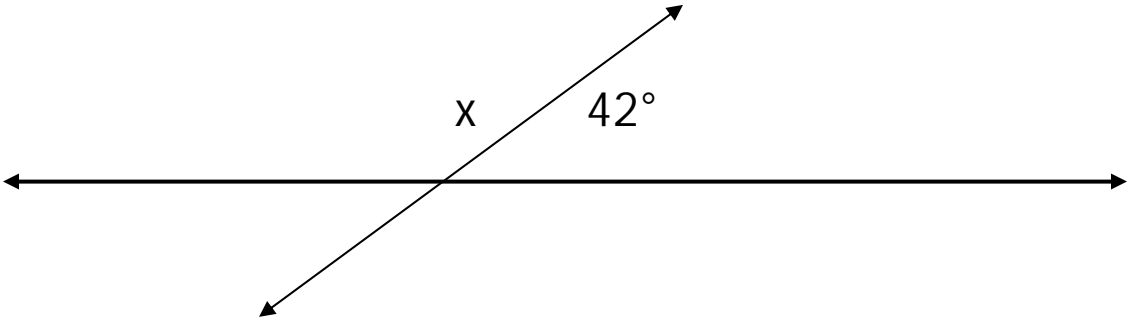

2.

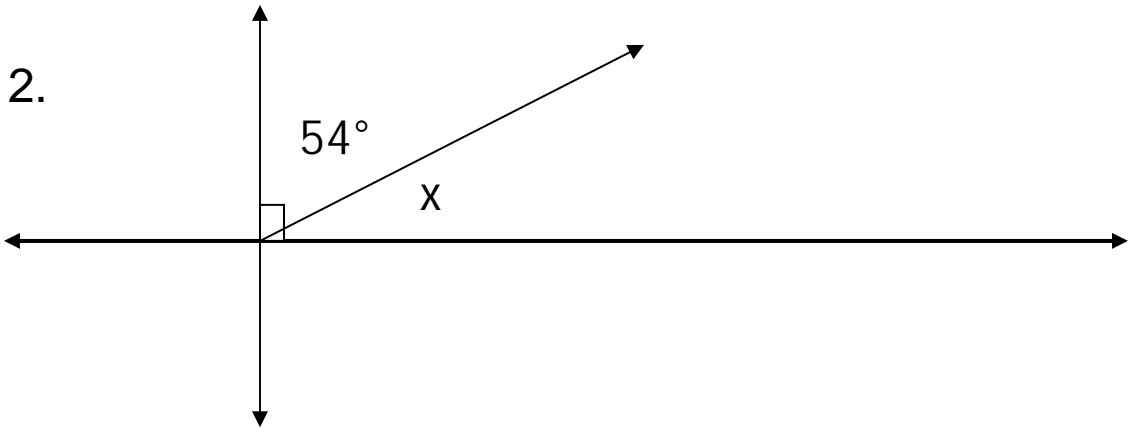

3.

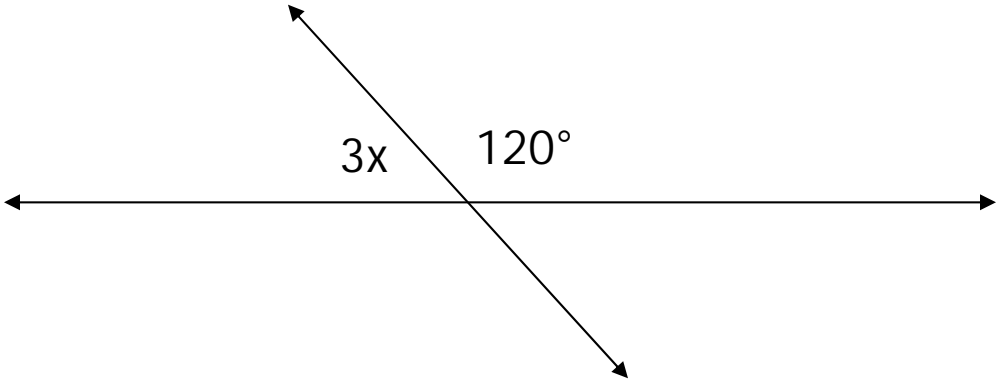

Tons of Free Math Worksheets at: © www.mathworksheetsland.com