Name _____ Date _____

Connecting Fractions to Integers Lesson and Practice

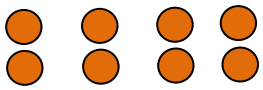

Divide into four equal groups. Write a division sentence and a part sentence, finding 1/4 of the total.

8

____ ÷ 4 = ____

1/4 of 8 is ____

Dividing into four parts:

If you divide something into four of the equal parts, then either part is one-FOURTH of the whole.

Divide them into four equal parts.

Balls present = 8

There are 4 groups of 2 balls

Then 8 ÷ 4 = 2 and 1/4 of 8 is 2.

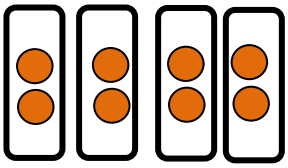

Fill in the blanks with the answers.

8

_8_ ÷ 4 = _4_

1/4 of 8 is _2_

Practice Problems

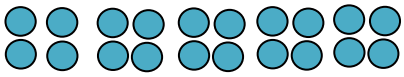

1

20

____ ÷ 4 = ____

1/4 of 20 is ____

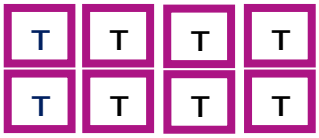

2

80

____ ÷ 4 = ____

1/4 of 80 is ____

Tons of Free Math Worksheets at: © www.mathworksheetsland.com