Name _____ Date _____

Visual Division - Guided Lesson Explanation

Explanation#1

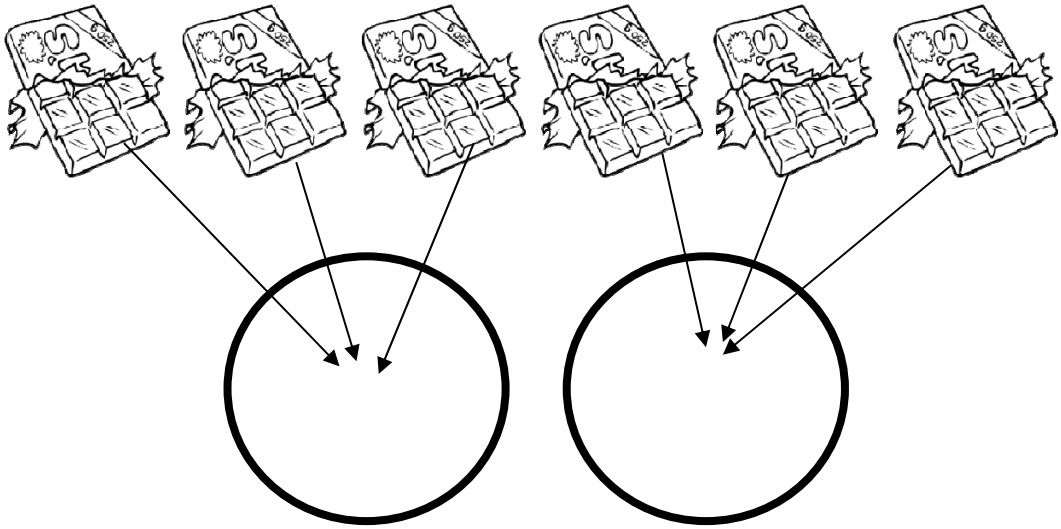

We have 6 chocolates. We have to distribute into two even groups.

Now we will divide: 6 ÷ 2 = 3.

There are three chocolates in each group. So, the answer is:

Explanation#2

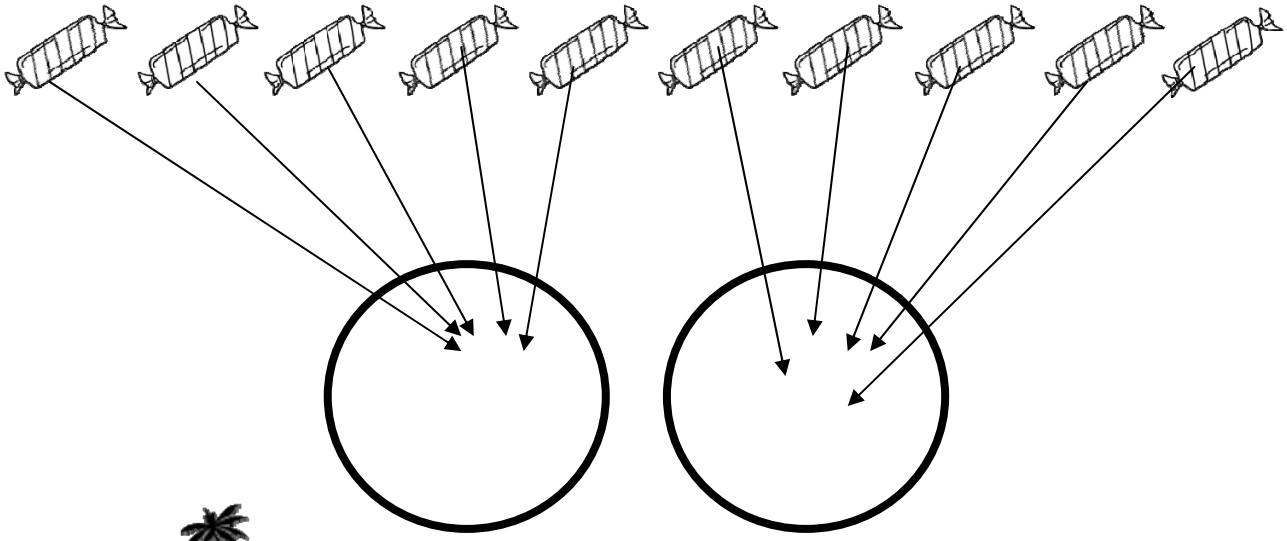

We have 10 candies. We have to distribute into two even groups.

Now we will divide: 10 ÷ 2 = 5.

There are five candies in each group. So, the answer is:

Tons of Free Math Worksheets at: © www.mathworksheetsland.com

Name _____ Date _____

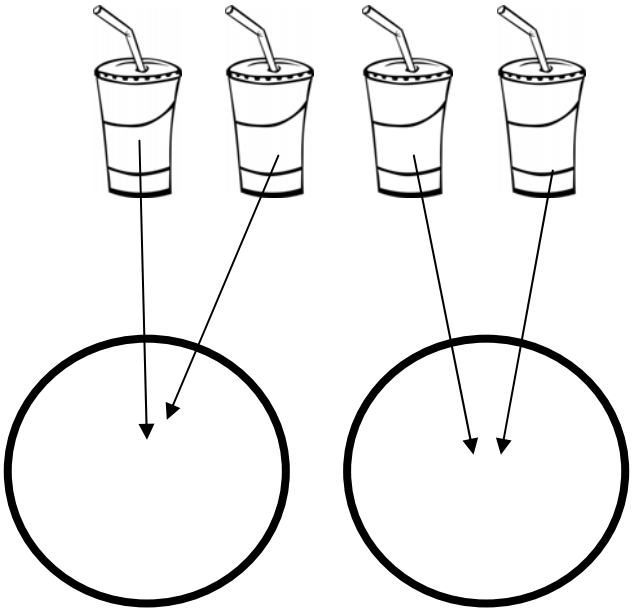

Explanation#3

We have 4 cold drinks. We have to distribute into two even groups.

Now we will divide: 4 ÷ 2 = 2.

There are two cold drinks in each group.

So, the answer is:

Tons of Free Math Worksheets at: © www.mathworksheetsland.com