Name _____ Date _____

Visualize Decimals - Matching Worksheet

Write the letter of the answer that matches the problem. Match the decimal represented by the grids.

_____ 1.

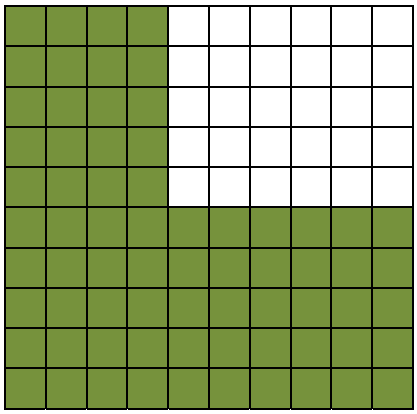

a. .56

_____ 2.

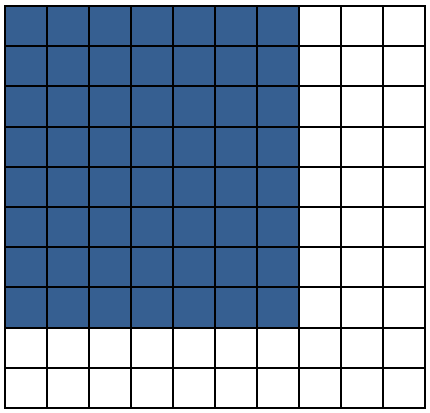

b. .41

_____ 3.

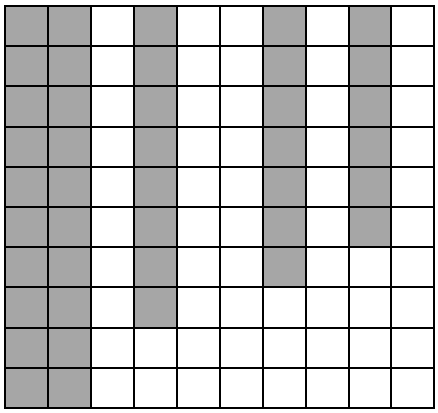

c. .70

Tons of Free Math Worksheets at: © www.mathworksheetsland.com