Name _____ Date _____

Visualize Decimals - Independent Practice Worksheet

Complete all the problems. Make sure to draw pictures to help you solve the problems.

1.

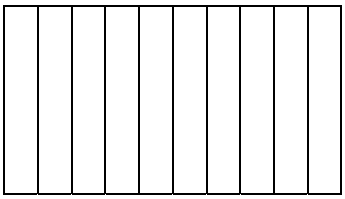

Fill in the grids to show the decimal.

0.3

2.

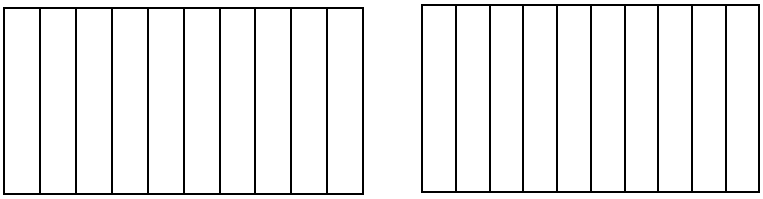

Fill the grids to show the decimal.

1 and 6 tenths

3.

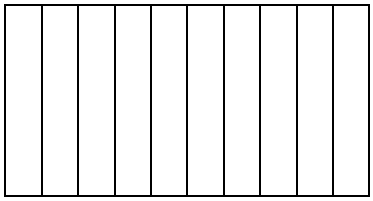

Fill the grids to show the decimal.

1

4.

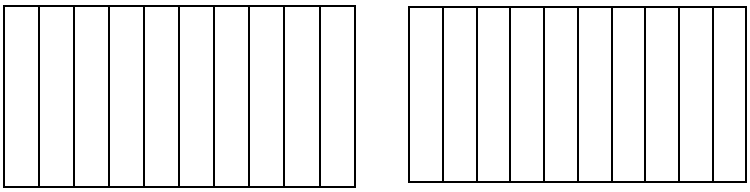

Fill in the grids to show the decimal.

1 and 5 tenths

Tons of Free Math Worksheets at: © www.mathworksheetsland.com

Name _____ Date _____

5.

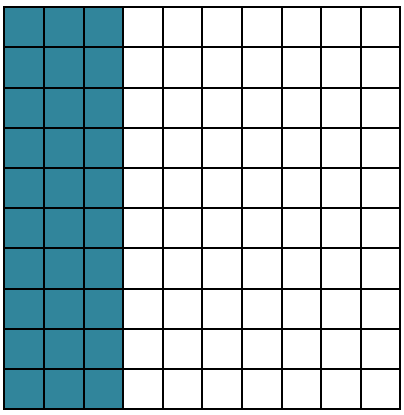

Write the decimal represented by the grids.

6.

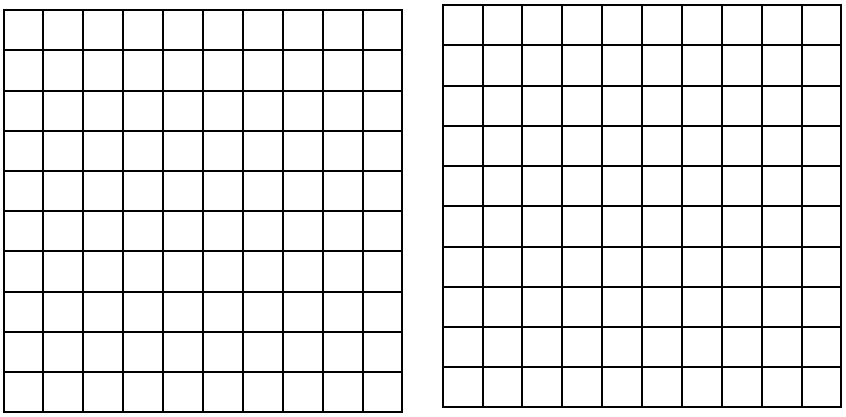

Fill the grids to show the decimal.

1 and 47 hundredths

7.

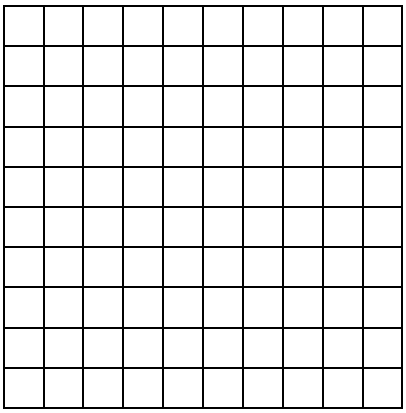

Fill the grid to show the decimals.

66 hundredths

Tons of Free Math Worksheets at: © www.mathworksheetsland.com

Name _____ Date _____

8.

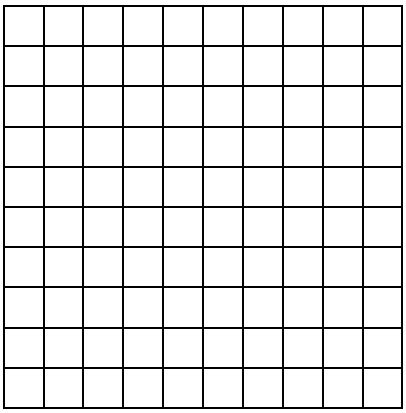

Fill the grids to show the decimal.

0.79

9.

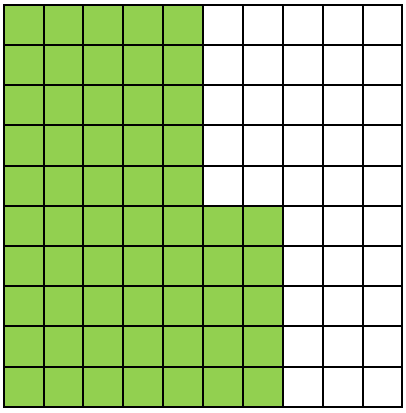

Write the decimal represented by the grids.

10.

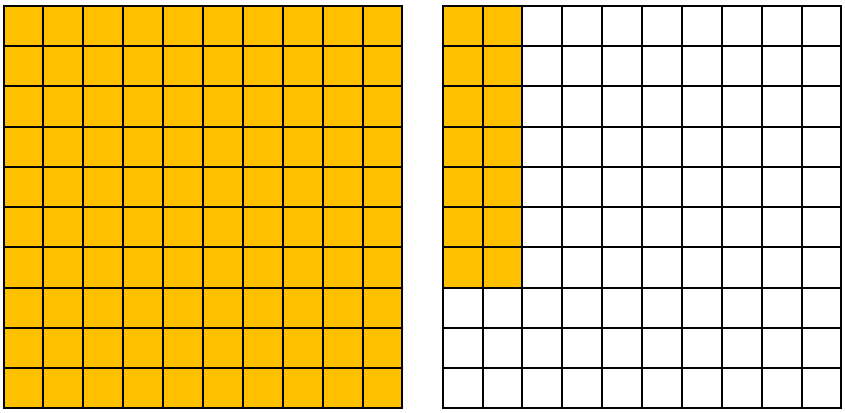

Write the decimal represented by the grids.

Tons of Free Math Worksheets at: © www.mathworksheetsland.com