Name _____ Date _____

Topic : Visualizing Decimals- Worksheet 1

Fill in the missing parts on each number line.

1. 3.7 3.8

2. 5.1 5.2

3. 35.5 35.60

4. 17.9 18

5. 10.4 10.50

Write the number the picture shows as a) a fraction and b) a decimal.

6.

a)

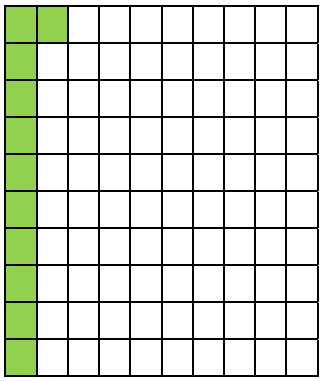

b)

7.

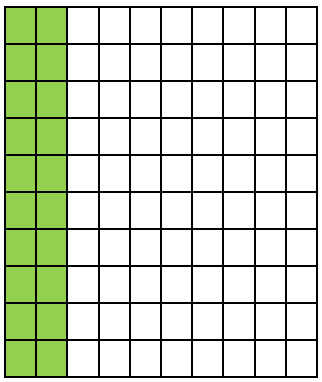

a)

b)

Tons of Free Math Worksheets at: © www.mathworksheetsland.com

Name _____ Date _____

8.

a)

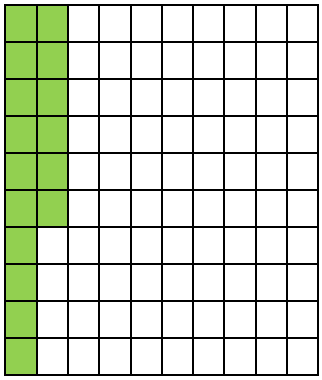

b)

9.

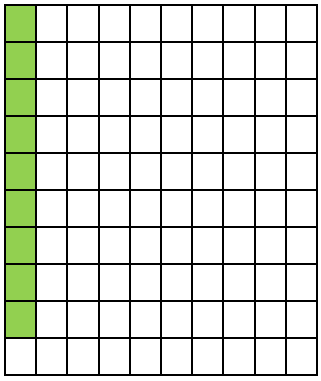

a

b)

10.

a)

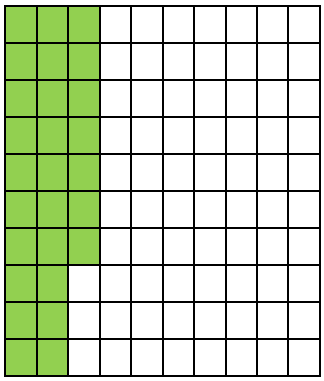

b)

Tons of Free Math Worksheets at: © www.mathworksheetsland.com

Name _____ Date _____

Topic : Visualizing Decimals- Worksheet 2

Fill in the missing parts on each number line.

1. 7.3 ... 7.40

2. 10.1 ... 10.20

3. 22.4 ... 22.50

4. 15.6 ... 15.70

5. 17.5 ... 17.60

Write the number the picture shows as a) a fraction and b) a decimal.

6.

a)

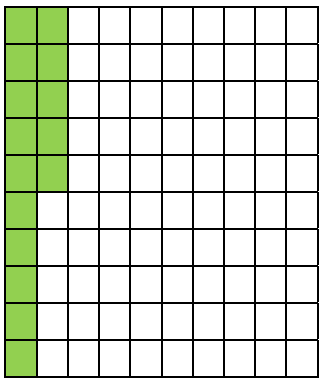

b)

7.

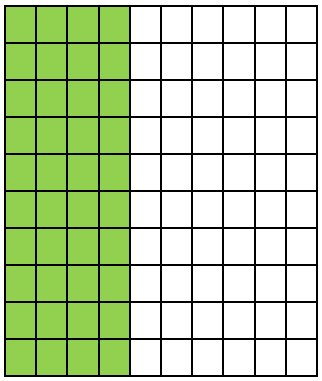

a)

b)

Tons of Free Math Worksheets at: © www.mathworksheetsland.com

Name _____ Date _____

8.

a)

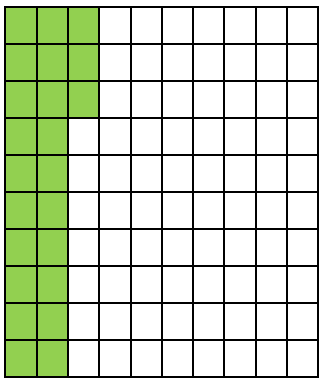

b)

9.

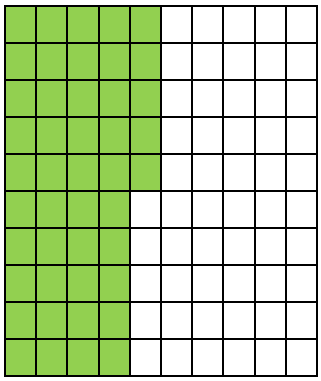

a)

b)

10.

a)

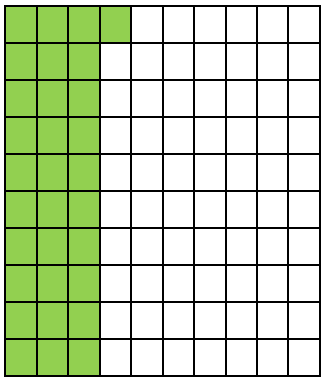

b)

Tons of Free Math Worksheets at: © www.mathworksheetsland.com

Name _____ Date _____

Topic : Visualizing Decimals- Worksheet 3

Fill in the missing parts on each number line.

1. 34.2 34.30

2. 11.8 11.90

3. 51.3 51.40

4. 66.8 66.90

5. 4.9 5.0

Write the number the picture shows as a) a fraction and b) a decimal.

6.

a)

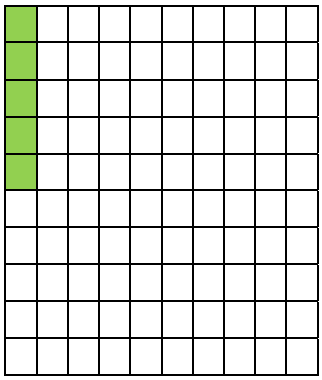

b)

7.

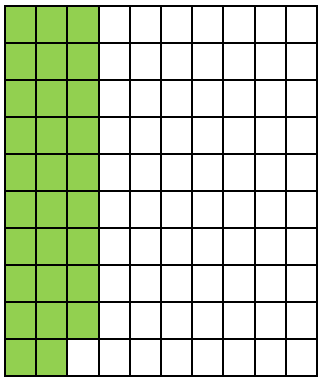

a)

b)

Tons of Free Math Worksheets at: © www.mathworksheetsland.com

Name _____ Date _____

8.

a)

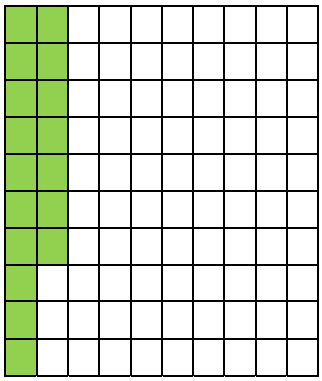

b)

9.

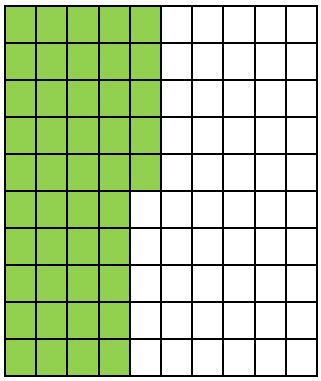

a)

b)

10.

a)

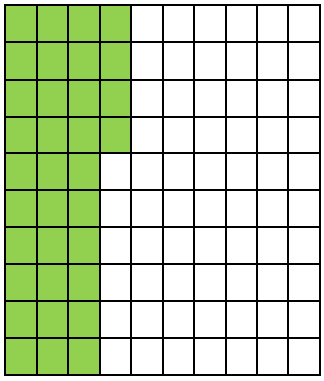

b)

Tons of Free Math Worksheets at: © www.mathworksheetsland.com

Name _____ Date _____

Topic : Visualizing Decimals- Worksheet 4

Fill in the missing parts on each number line.

1. 71.4 71.50

2. 13.3 13.40

3. 44.1 44.20

4. 9.9 10.0

5. 2.4 2.50

Write the number the picture shows as a) a fraction and b) a decimal.

6.

a)

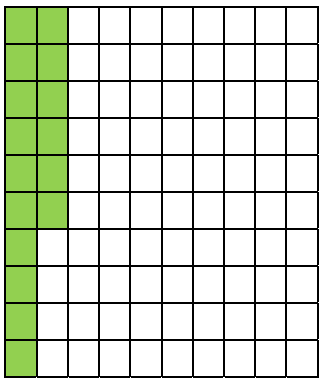

b)

7.

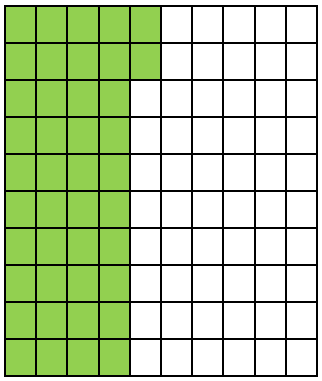

a)

b)

Tons of Free Math Worksheets at: © www.mathworksheetsland.com

Name _____ Date _____

8.

a)

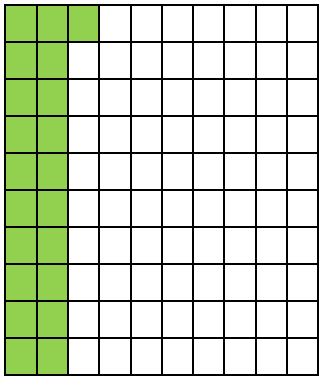

b)

9.

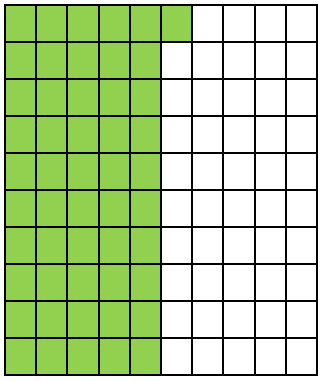

a)

b)

10.

a)

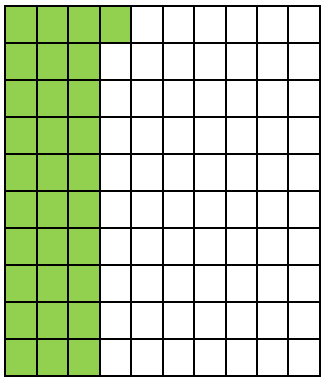

b)

Tons of Free Math Worksheets at: © www.mathworksheetsland.com

Name _____ Date _____

Topic : Visualizing Decimals- Worksheet 5

Fill in the missing parts on each number line.

1.

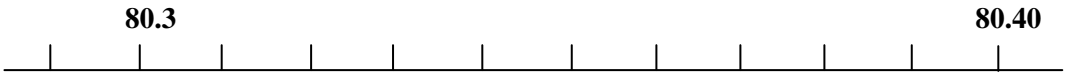

2.

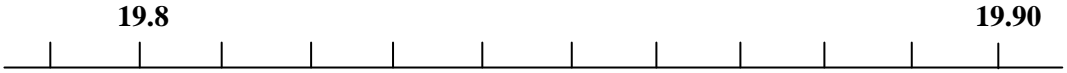

3.

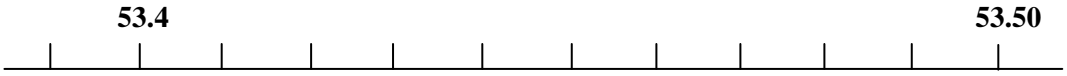

4.

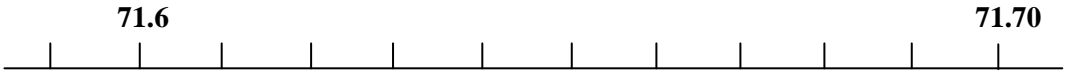

5.

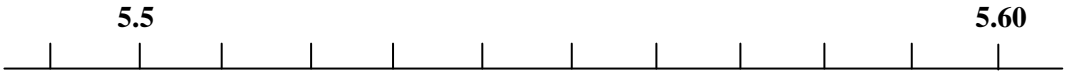

Write the number the picture shows as a) a fraction and b) a decimal.

6.

a)

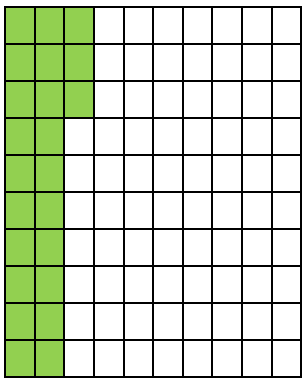

b)

7.

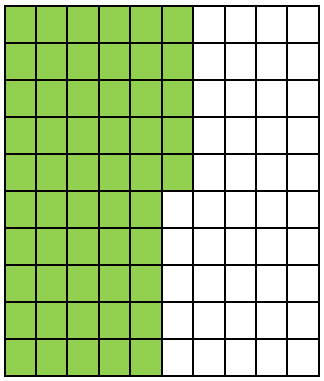

a)

b)

Tons of Free Math Worksheets at: © www.mathworksheetsland.com

Name _____ Date _____

8.

a)

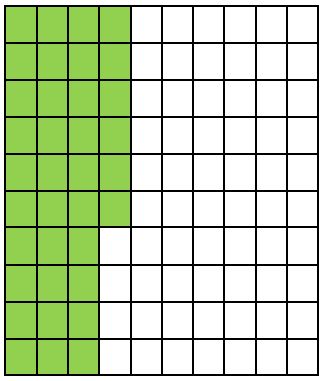

b)

9.

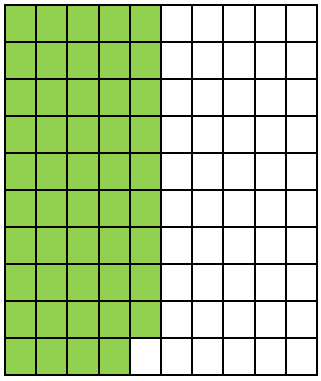

a)

b)

10.

a)

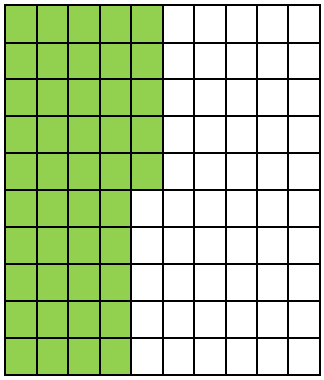

b)

Tons of Free Math Worksheets at: © www.mathworksheetsland.com