Name _____ Date _____

Dividing Decimals Visually Worksheet

First shade the parts. Then divide and write a division sentence.

1 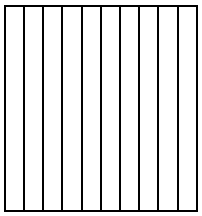

Shade 0.8
Divide it into 2 parts.

2 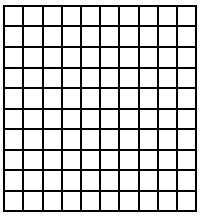

Shade 0.81
Divide it into 9 parts.

3 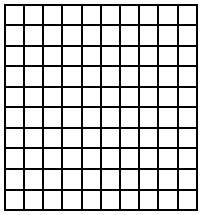

Shade 0.55
Divide it into 5 parts.

4 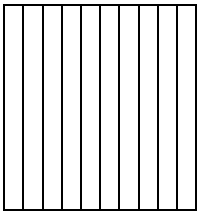

Shade 0.6
Divide it into 3 parts.

5 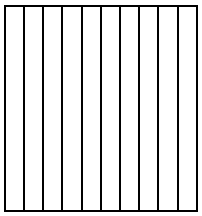

Shade 0.4
Divide it into 2 parts.

6 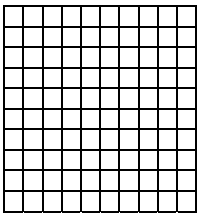

Shade 0.88
Divide it into 10 parts.

7 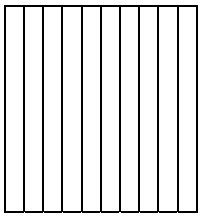

Shade 0.9
Divide it into 3 parts.

8 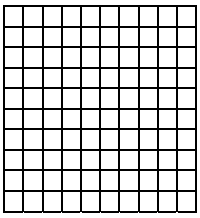

Shade 0.78
Divide it into 6 parts.

9 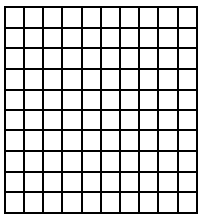

Shade 0.34
Divide it into 10 parts.

10 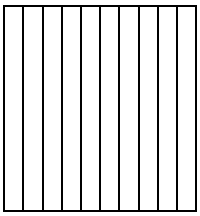

Shade 0.1
Divide it into 10 parts.

Tons of Free Math Worksheets at: © www.mathworksheetsland.com