Name _____ Date _____

Visualizing Shapes as Decimals and Fractions Worksheet

Write the decimals and the fractions or mixed numbers that the pictures illustrate.

1	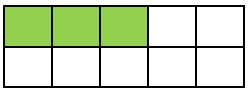	2	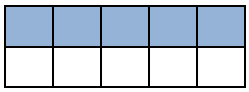
	Fraction Decimal		Fraction Decimal
3	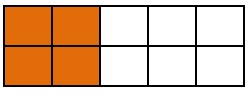	4	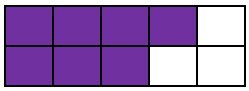
	Fraction Decimal		Fraction Decimal
5	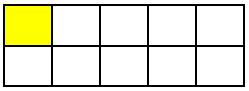	6	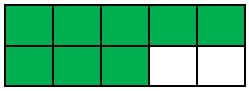
	Fraction Decimal		Fraction Decimal
7	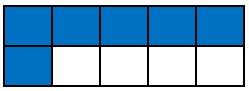	8	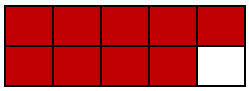
	Fraction Decimal		Fraction Decimal
9	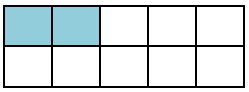	10	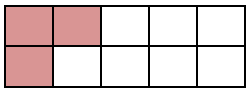
	Fraction Decimal		Fraction Decimal

Tons of Free Math Worksheets at: © www.mathworksheetsland.com