Name _____ Date _____

Which is Smaller - Guided Lesson Explanation

Explanation#1

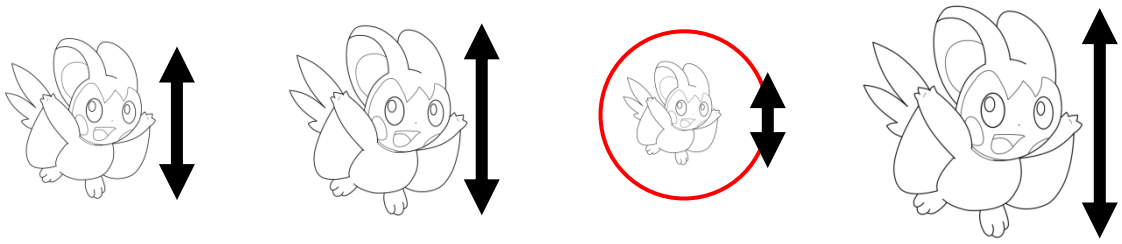

Compare the flying bunnies. The third flying bunny is the smallest. Circle it since it is the smallest.

Explanation#2

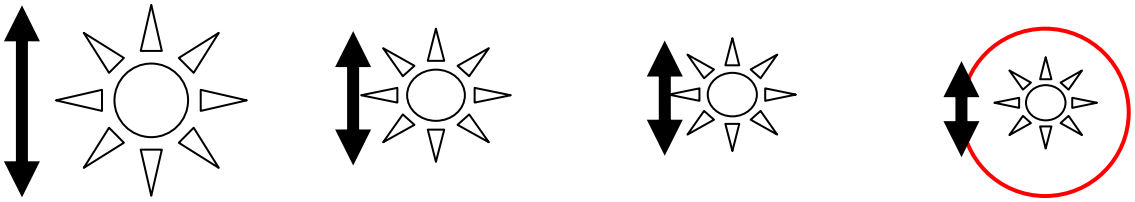

Compare the suns. The fourth sun is the smallest. Circle it, since it is the smallest.

Explanation#3

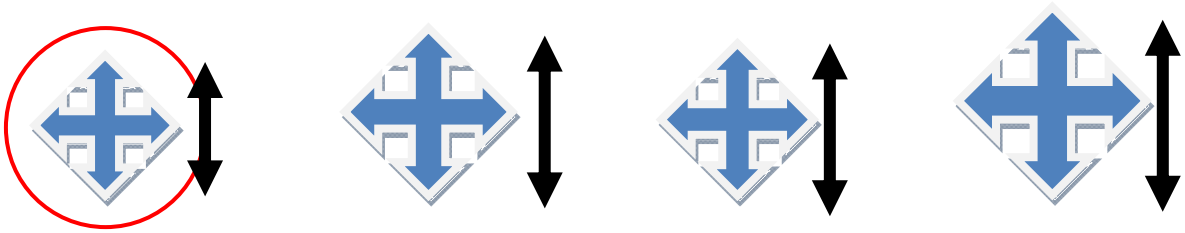

Compare the directional arrows. The first directional arrow is the smallest. Circle it, since it is the smallest.

Tons of Free Math Worksheets at: © www.mathworksheetsland.com