Name _____ Date _____

Working with Tallies - Guided Lesson

Use tally marks to show how many objects there are in the boxes below.
Then, circle the number that shows the correct number of objects.

1)

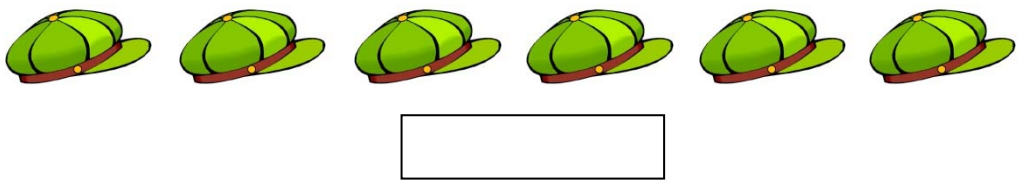

4 5 6 7 8 9

2)

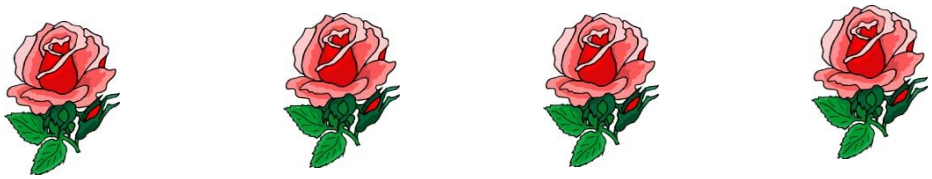

1 2 3 4

3)

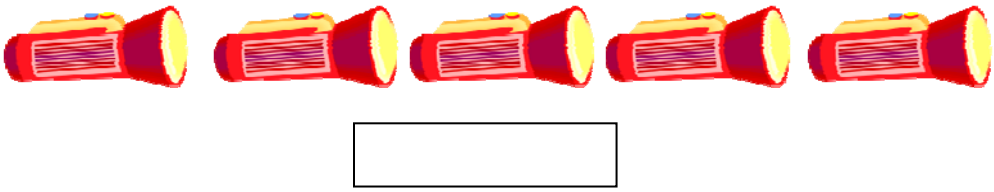

1 2 3 4 5

Tons of Free Math Worksheets at: © www.mathworksheetsland.com