Name _____ Date _____

Same Match - Guided Lesson

Count the number of objects in each set on the left, and match them with the correct number of objects in a set on the right.

1)

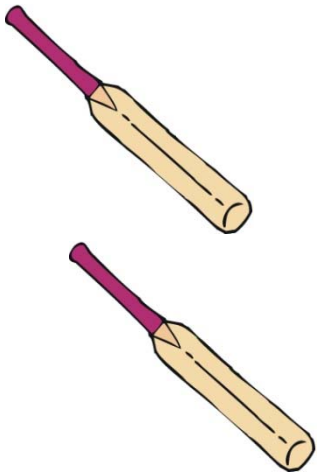

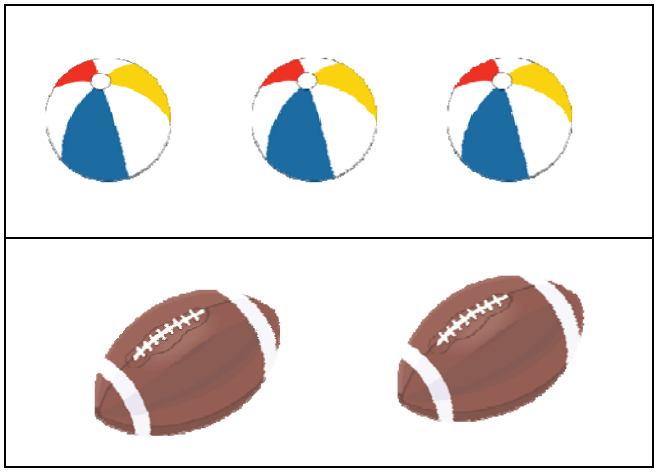

2)

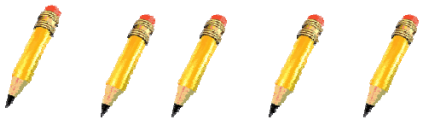

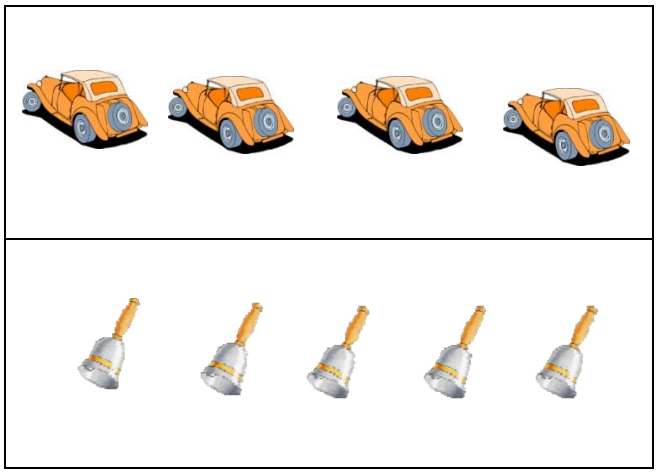

3)

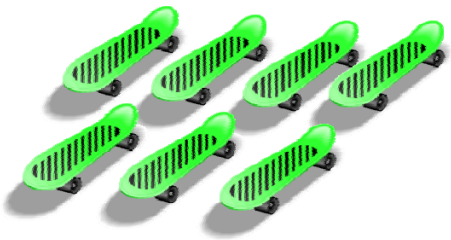

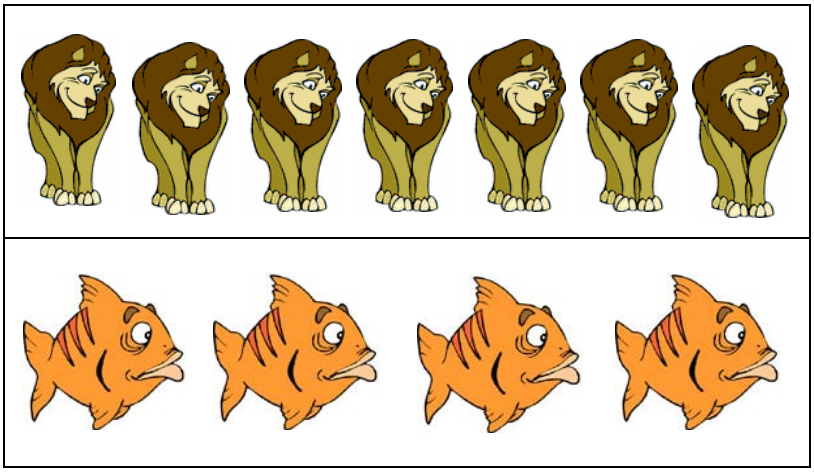

Tons of Free Math Worksheets at: © www.mathworksheetsland.com