Name _____ Date _____

Plus 1 - Independent Practice Worksheet

Complete all the problems. Make sure to draw pictures to help you solve the problems. For each question, draw 1 more object in big box. Count the total number of objects and write the number inside the small box.

1) 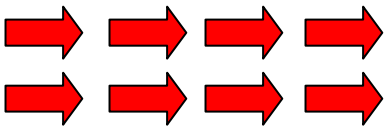 + ☐ = ☐

2) 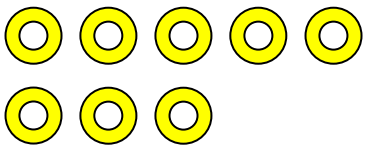 + ☐ = ☐

3) 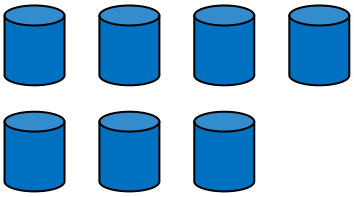 + ☐ = ☐

4) 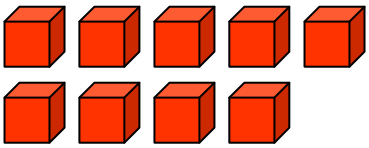 + ☐ = ☐

5) 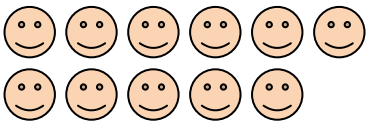 + ☐ = ☐

6) 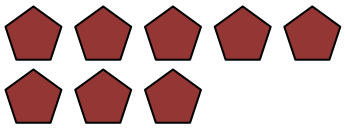 + ☐ = ☐

Tons of Free Math Worksheets at: © www.mathworksheetsland.com

Name _____ Date _____

7) 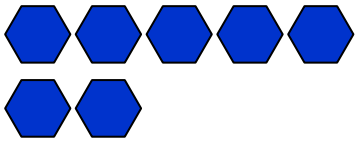 + ☐ = ☐

8) 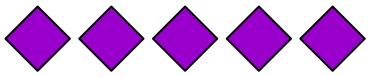 + ☐ = ☐

9) 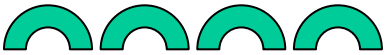 + ☐ = ☐

10) 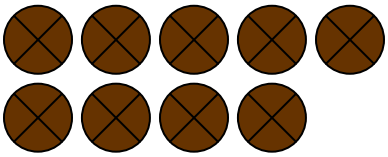 + ☐ = ☐

Tons of Free Math Worksheets at: © www.mathworksheetsland.com