Name _____ Date _____

More or Less - Guided Lesson

In each row, circle the group that has the least number of objects.

1)

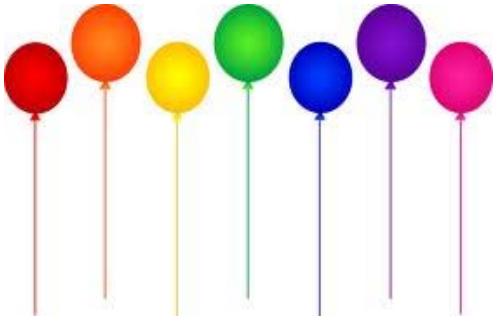

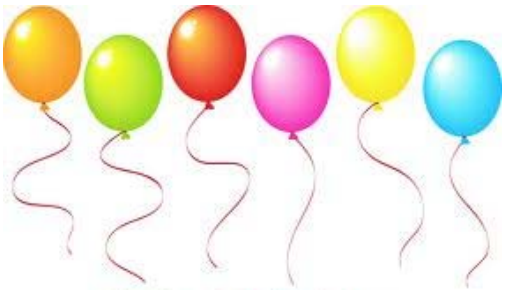

2)

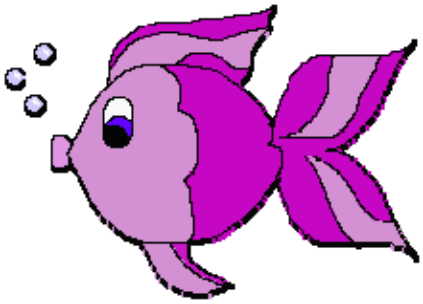

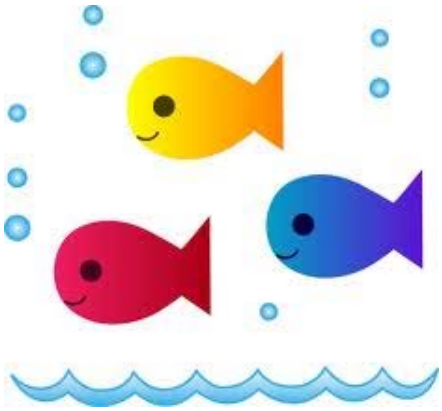

3)

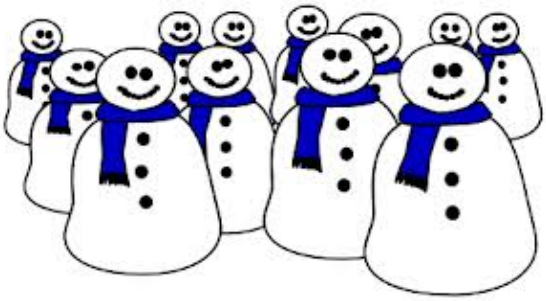

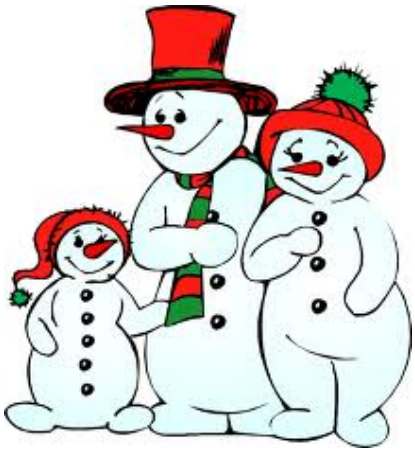

Tons of Free Math Worksheets at: © www.mathworksheetsland.com