Name _____ Date _____

How Tall Is It - Matching Worksheet

How tall is each object in stars or coins?

_____ 1. 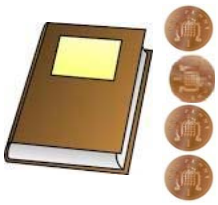 ☐ coins tall

_____ 2. 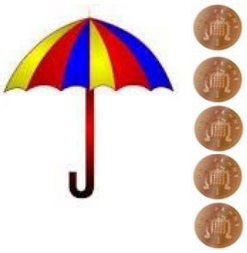 ☐ coins tall

_____ 3. 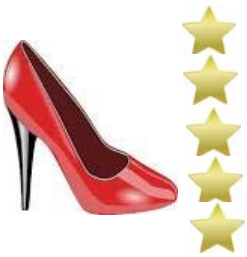 ☐ Stars tall

_____ 4. 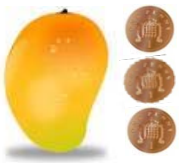 ☐ coins tall

_____ 5. 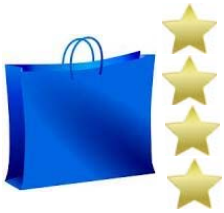 ☐ stars tall

_____ 6. 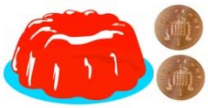 ☐ coins tall

a. 5 stars

b. 4 stars

c. 4 coins

d. 5 coins

e. 3 coins

f. 2 coins

Tons of Free Math Worksheets at: © www.mathworksheetsland.com