Name: _____ Date _____

How Many Are There Are the Farm? Worksheet

A) Label how many of each type of animal is present on the farm.

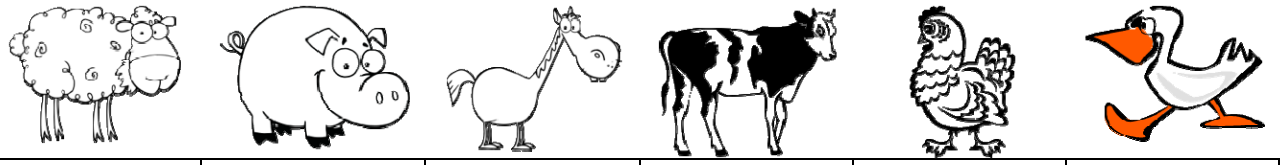

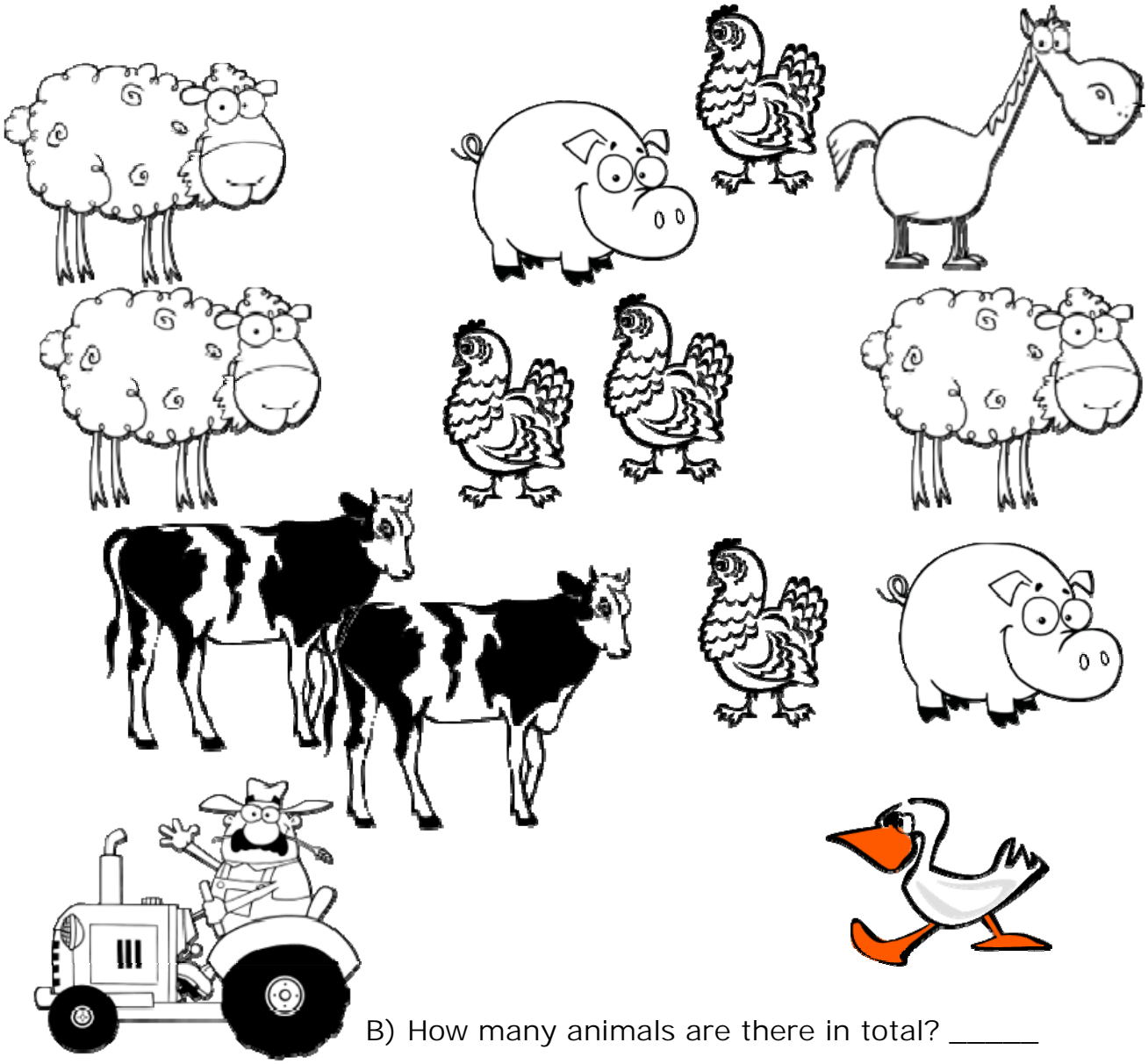

B) How many animals are there in total? _____

(Don't count the farmer).