Name: _____ Date _____

Less, More, Equal Worksheet

Circle "less" or "more" in each row. Read carefully.

Group A	Group B	
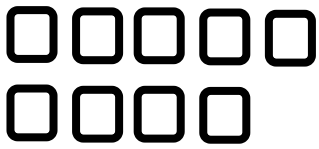	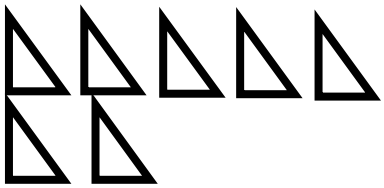	Group A has less / more than Group B
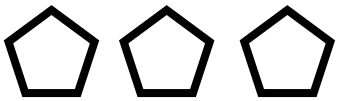	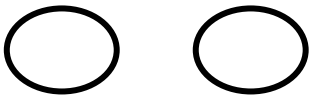	Group B has less / more than Group A
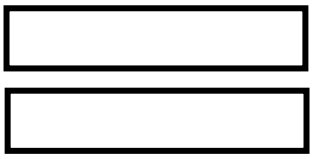	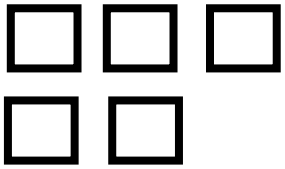	Group B has less / more than Group A
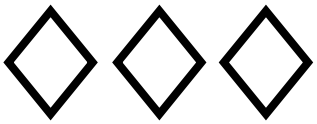	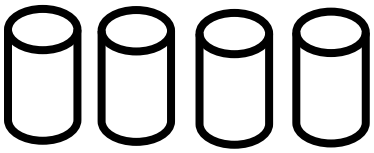	Group A has less / more than Group B
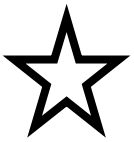		Group A has less / more than Group B

Tons of Free Math Worksheets at: © www.mathworksheetsland.com