Name: _____ Date _____

More, Less, Or Equal Guided Lesson

Circle more, less, or equal to make each statement correct.

1.

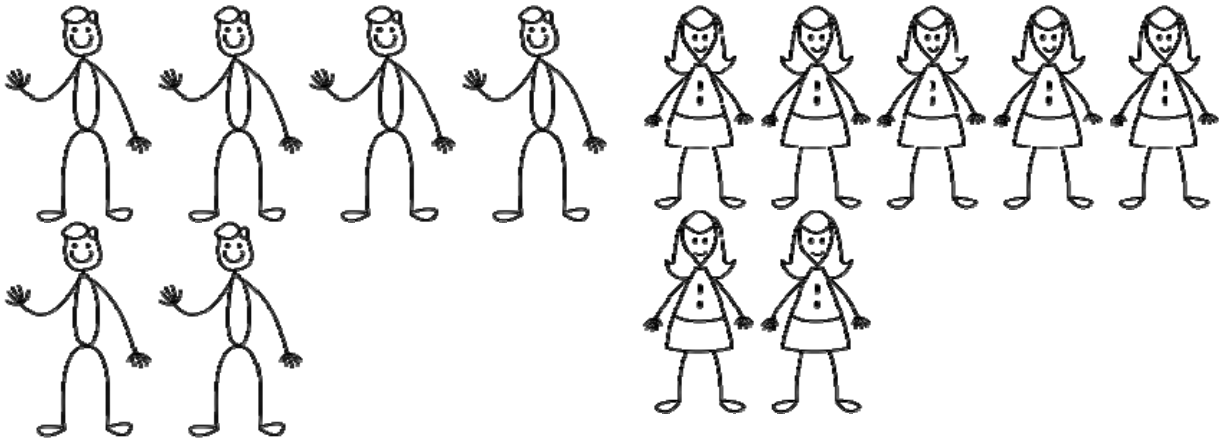

There are (more, less, or equal) boys.

2. There are (more, less, or equal) girls.

Boys **Girls**

3. Which groups below have equal numbers of skateboarders? _____

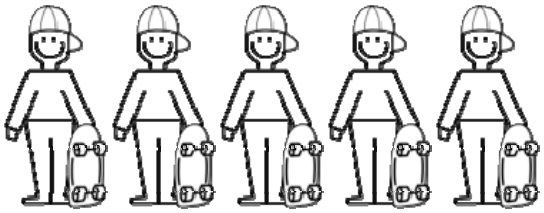

Group A

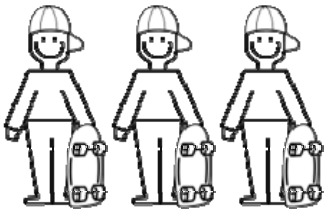

Group B

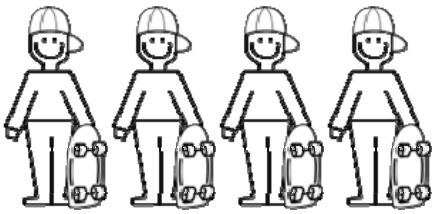

Group C

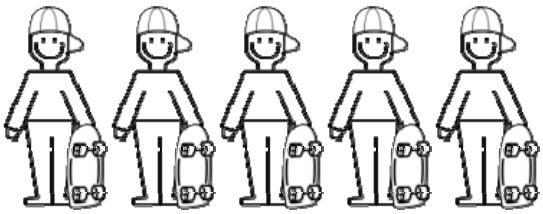

Group D

Tons of Free Math Worksheets at: © www.mathworksheetsland.com