Name: _____ Date _____

Topic : Lines and Planes - Worksheet 1

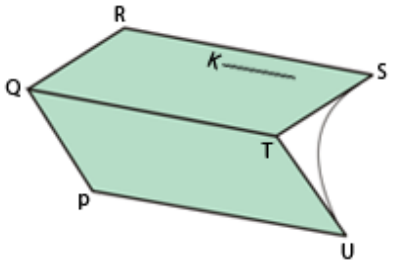

1. **(T/F): Line QT is parallel to line ST.**

2. **(T/F): Line PU is parallel to line RS.**

3. **(T/F): Line PQ is parallel to line TU.**

4. **Identify parallel lines.**

5.

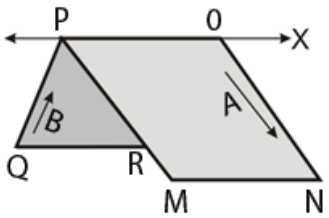

(T/F): Line ST is perpendicular to line QR.

6. **Which line is shared by planes A and B?**

7. **Line MN and line OP are on which plane?**

8. **What two planes intersect line X?**

9. **(T/F): Line QR and line OP are parallel.**

10. **(T/F): Line MN and line QR are perpendicular.**

Tons of Free Math Worksheets at: © www.mathworksheetsland.com

Name: _____ Date _____

Topic : Lines and Planes - Worksheet 2

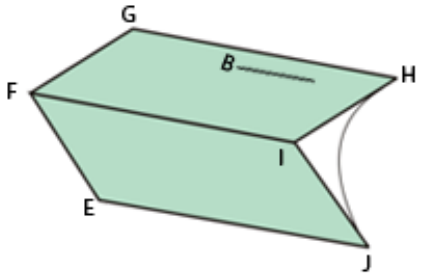

1. **(T/F): Line FI is parallel to line GH.**

2. **(T/F): Line EJ is parallel to line FE.**

3. **(T/F): Line GF is parallel to line IH.**

4. **Identify parallel lines.**

5.

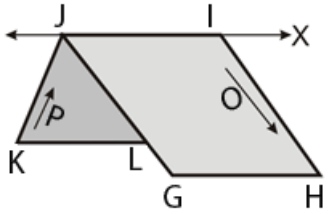

(T/F): Line FE is perpendicular to line HI.

6. **Which line is shared by planes P and O?**

7. **Line GH and line IJ are on which plane?**

8. **What two planes intersect line X?**

9. **(T/F): Line GH and line JI are parallel.**

10. **(T/F): Line JK and line IH are perpendicular.**

Tons of Free Math Worksheets at: © www.mathworksheetsland.com

Name: _____ Date _____

Topic : Lines and Planes - Worksheet 3

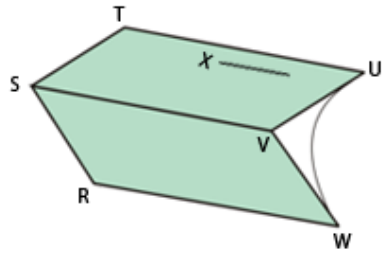

1. **(T/F): Line SR is parallel to line RW.**

2. **(T/F): Line VW is parallel to line RW.**

3. **(T/F): Line TU is parallel to line RW.**

4. **Identify parallel lines.**

5.

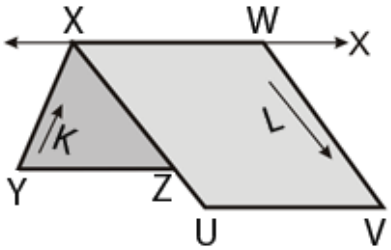

(T/F): Line UV is perpendicular to line SR.

6. **Which line is shared by planes K and L?**

7. **Line UV and line XW are on which plane?**

8. **What two planes intersect line X?**

9. **(T/F): Line XY and line WZ are parallel.**

10. **(T/F): Line XW and line UV are perpendicular.**

Tons of Free Math Worksheets at: © www.mathworksheetsland.com

Name: _____ Date _____

Topic : Lines and Planes - Worksheet 4

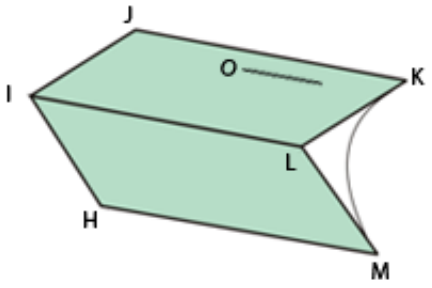

1. **(T/F): Line HM is parallel to line IL.**

2. **(T/F): Line IH is parallel to line LM.**

3. **(T/F): Line HM is parallel to line KL.**

4. **Identify parallel lines.**

5.

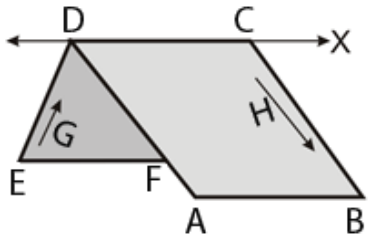

(T/F): Line IL is perpendicular to line HM.

6. **Which line is shared by planes G and H?**

7. **Line EF and line DC are on which plane?**

8. **What two planes intersect line X?**

9. **(T/F): Line DA and line CB are parallel.**

10. **(T/F): Line DE and line CF are perpendicular.**

Tons of Free Math Worksheets at: © www.mathworksheetsland.com

Name: _____ Date _____

Topic : Lines and Planes - Worksheet 5

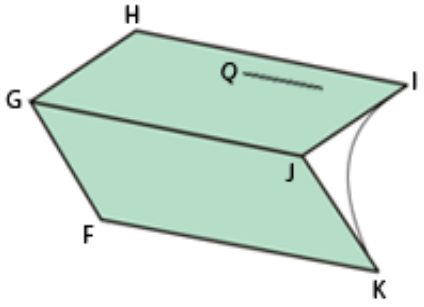

1. **(T/F): Line GJ is parallel to line HI.**

2. **(T/F): Line GF is parallel to line JI.**

3. **(T/F): Line JK is parallel to line GF.**

4. **Identify parallel lines.**

5.

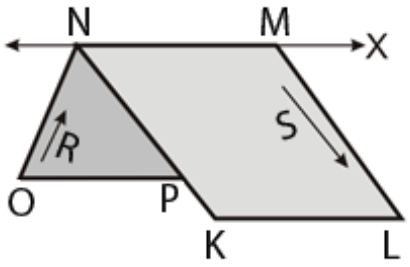

(T/F): Line FK is perpendicular to the HI.

6. **Which line is shared by planes R and S?**

7. **Line MN and line OP are on which plane?**

8. **What two planes intersect line X?**

9. **(T/F): Line NK and line KL are parallel.**

10. **(T/F): Line NO and line KL are perpendicular.**

Tons of Free Math Worksheets at: © www.mathworksheetsland.com