Name: _____ Date _____

Topic : Parallel, Intersecting, and Perpendicular Lines - Worksheet 1

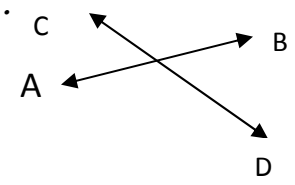

1.

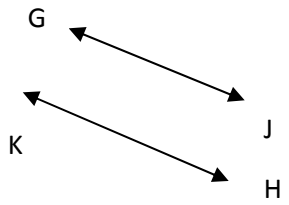

2.

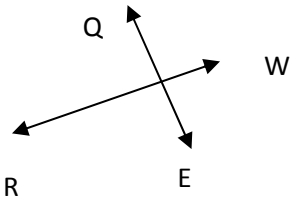

3.

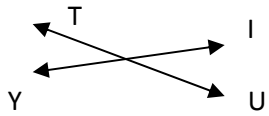

4.

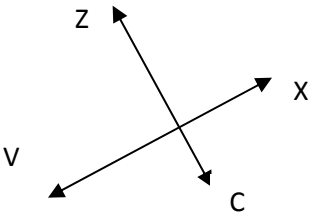

5.

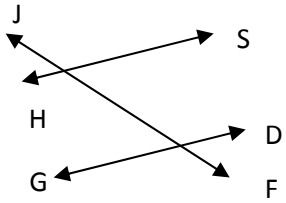

6.

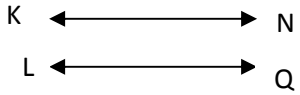

7.

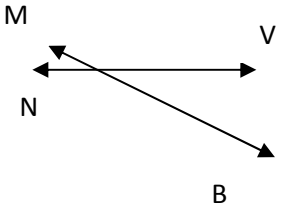

8.

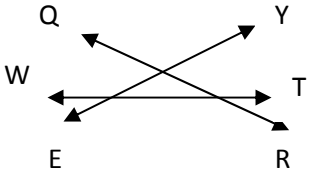

9.

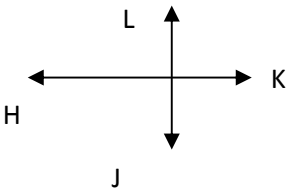

10.

Tons of Free Math Worksheets at: © www.mathworksheetsland.com

Name: _____ Date _____

Topic : Parallel, Intersecting, and Perpendicular Lines - Worksheet 2

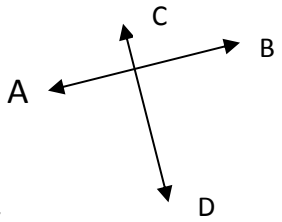 1.	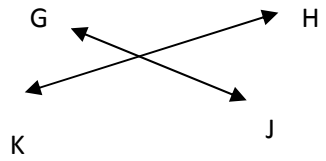 2.
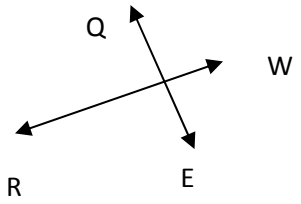 3.	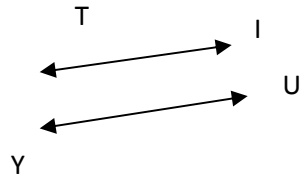 4.
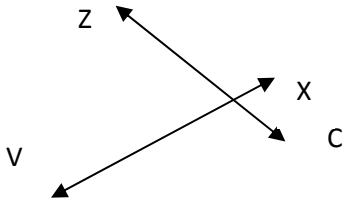 5.	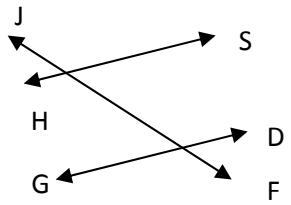 6.
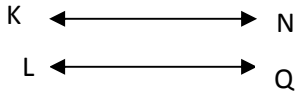 7.	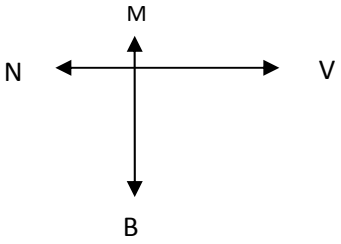 8.
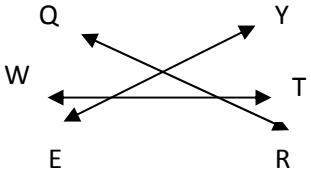 9.	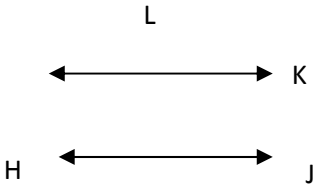 10.

Tons of Free Math Worksheets at: © www.mathworksheetsland.com

Name: _____ Date _____

Topic : Parallel, Intersecting, and Perpendicular Lines - Worksheet 3

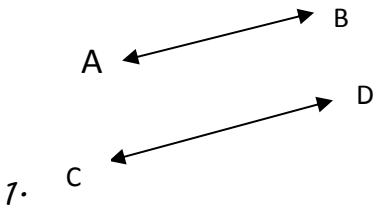 1.	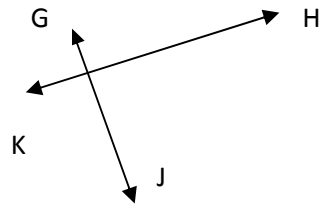 2.
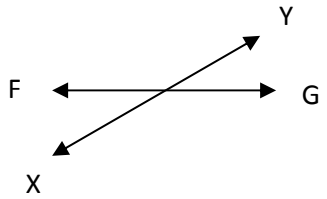 3.	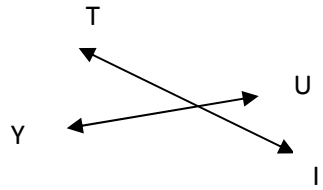 4.
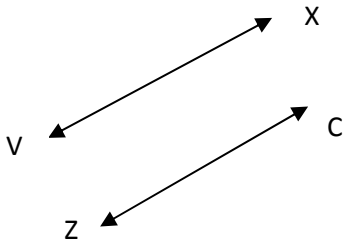 5.	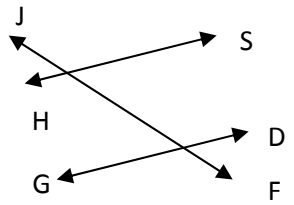 6.
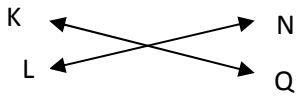 7.	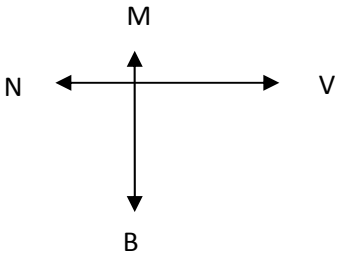 8.
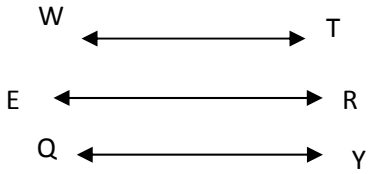 9.	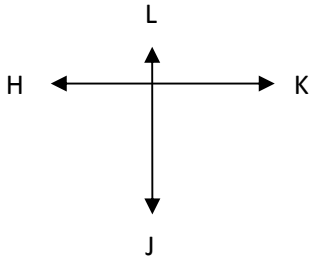 10.

Tons of Free Math Worksheets at: © www.mathworksheetsland.com

Name: _____ Date _____

Topic : Parallel, Intersecting, and Perpendicular Lines - Worksheet 4

1.
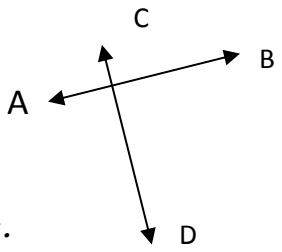

2.
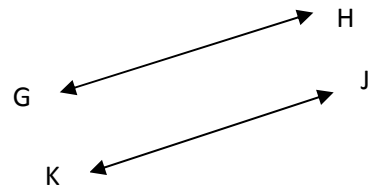

3.
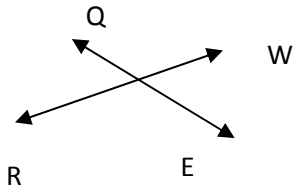

4.
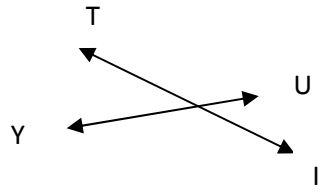

5.
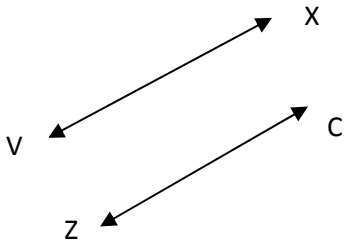

6.
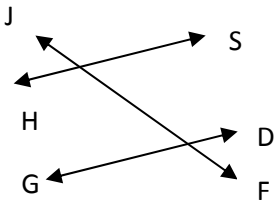

7.
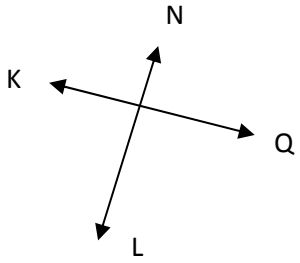

8.
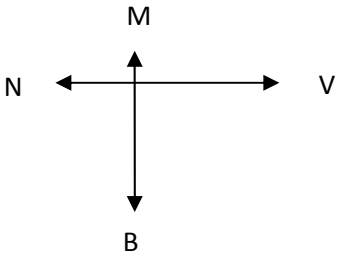

9.
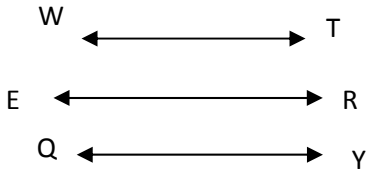

10.
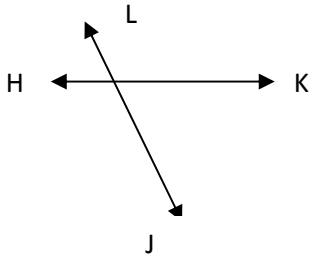

Tons of Free Math Worksheets at: © www.mathworksheetsland.com

Name: _____ Date _____

Topic : Parallel, Intersecting, and Perpendicular Lines - Worksheet 5

1.

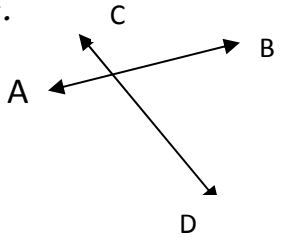

2.

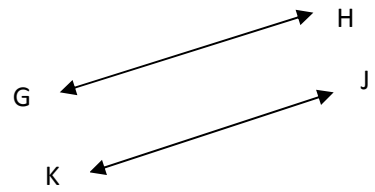

3.

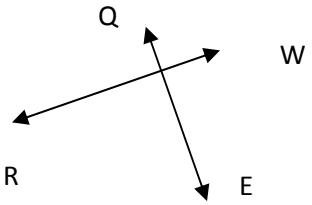

4.

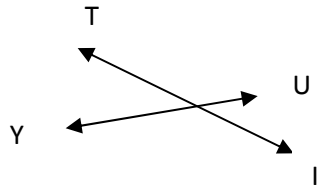

5.

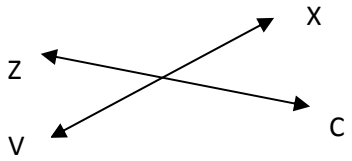

6.

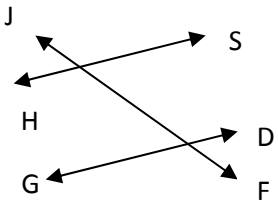

7.

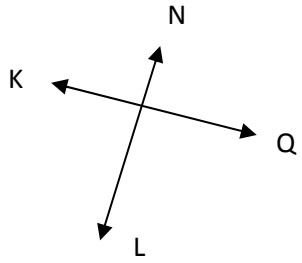

8.

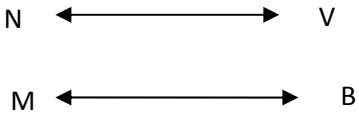

9.

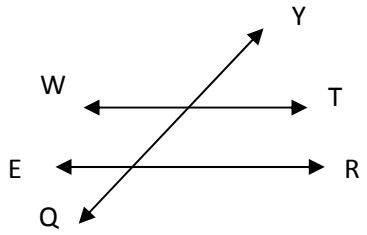

10.

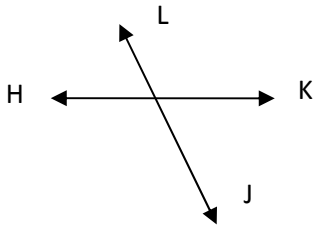

Tons of Free Math Worksheets at: © www.mathworksheetsland.com