Name: _____ Date _____

Topic : Find The Length Of The Missing Side Worksheet 1

Determine the length of the third side of the right triangle.

1	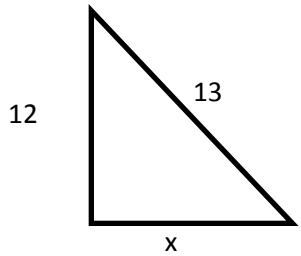	____	2	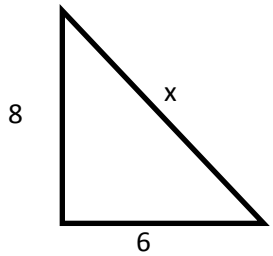	____
3	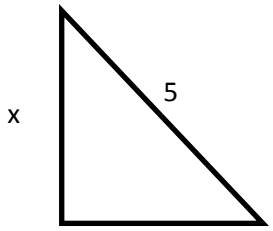	____	4	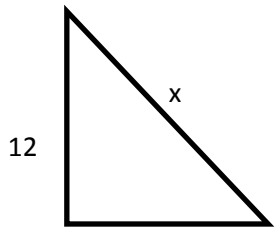	____
5	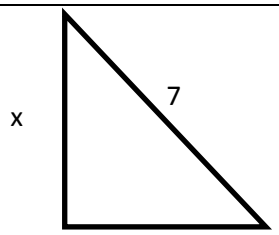	____	6	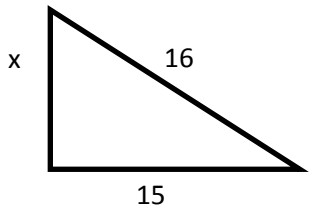	____
7	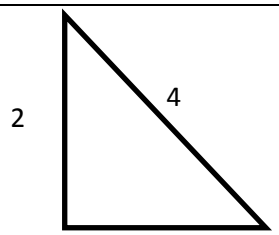	____	8	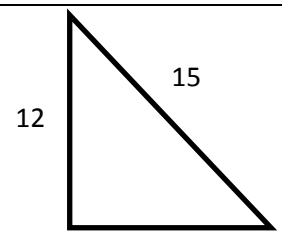	____
9	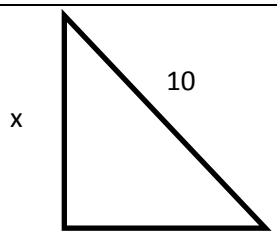	____	10	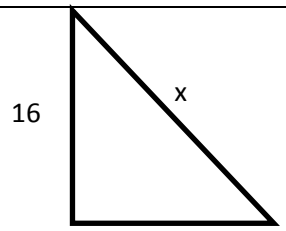	____

Tons of Free Math Worksheets at: © www.mathworksheetsland.com

Name: _____ Date _____

Topic : Find The Length Of The Missing Side Worksheet 2

Determine the length of the third side of the right triangle.

1	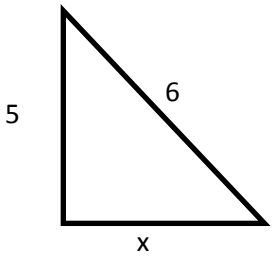	____	2	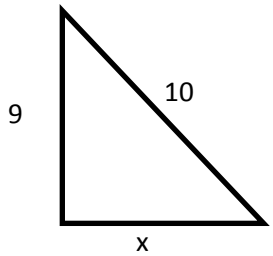	____
3	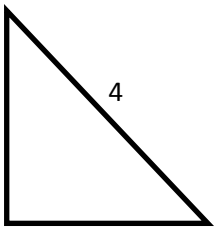	____	4	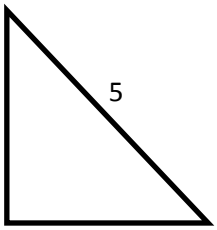	____
5	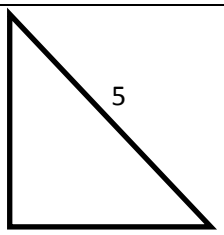	____	6	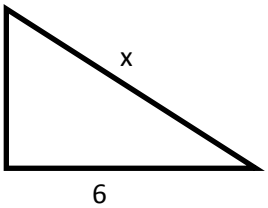	____
7	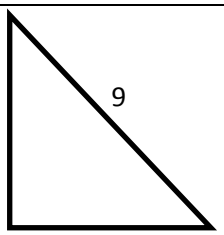	____	8	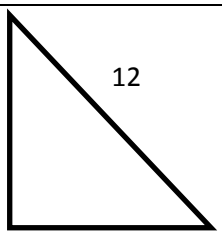	____
9	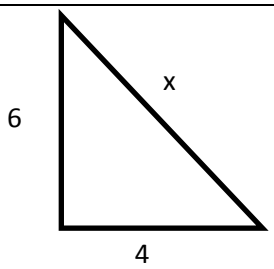	____	10	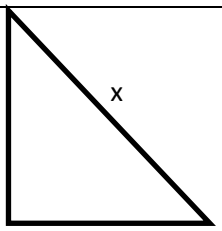	____

Tons of Free Math Worksheets at: © www.mathworksheetsland.com

Name: _____ Date _____

Topic : Find The Length Of The Missing Side Worksheet 3

Determine the length of the third side of the right triangle.

1.	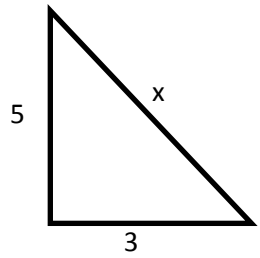	____	2.	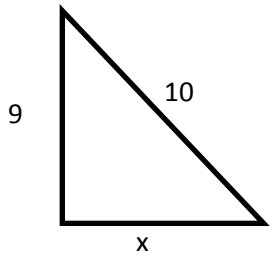	____
3.	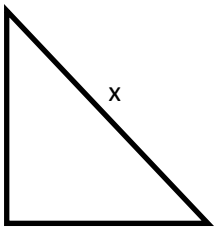	____	4.	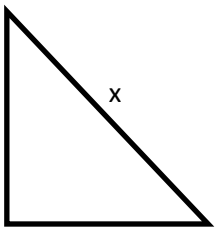	____
5.	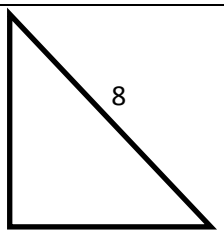	____	6.	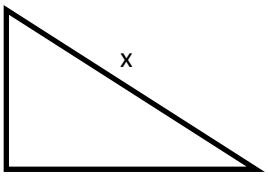	____
7.	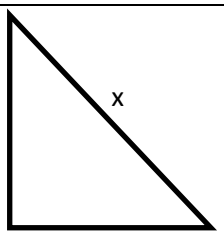	____	8.	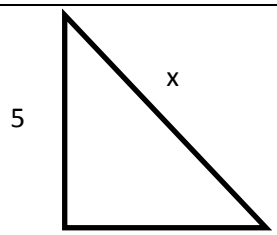	____
9.	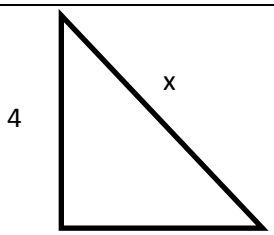	____	10.	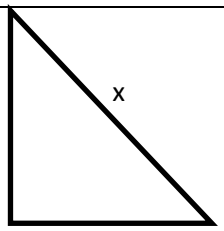	____

Tons of Free Math Worksheets at: © www.mathworksheetsland.com

Name: _____ Date _____

Topic : Find The Length Of The Missing Side Worksheet 4

Determine the length of the third side of the right triangle.

1.	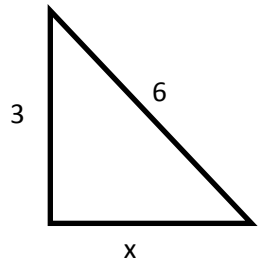	____	2.	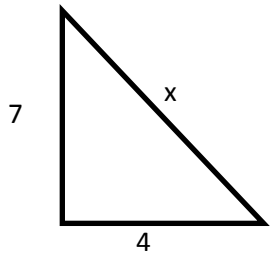	____
3.	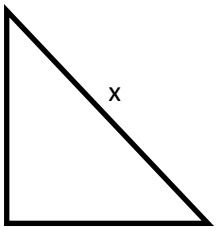	____	4.	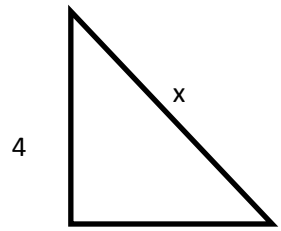	____
5.	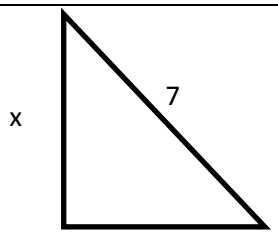	____	6.	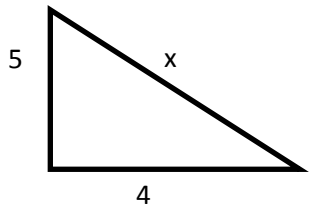	____
7.	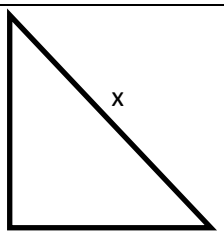	____	8.	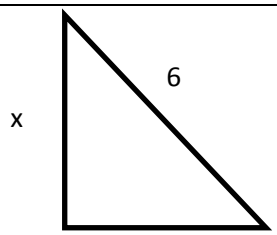	____
9.	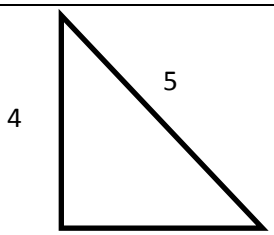	____	10.	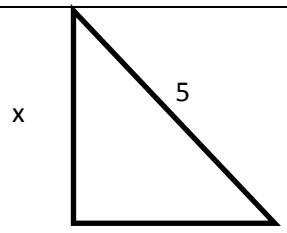	____

Tons of Free Math Worksheets at: © www.mathworksheetsland.com

Name: _____ Date _____

Topic : Find The Length Of The Missing Side Worksheet 5

Determine the length of the third side of the right triangle.

1.	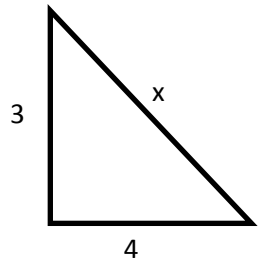	____	2.	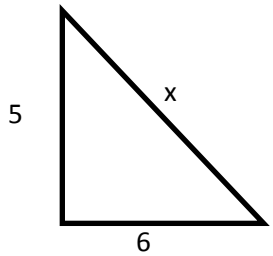	____
3.	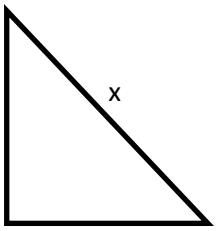	____	4.	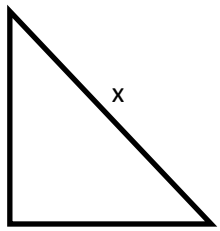	____
5.	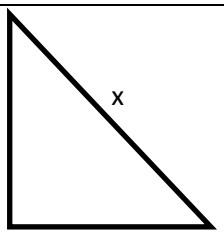	____	6.	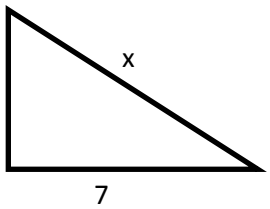	____
7.	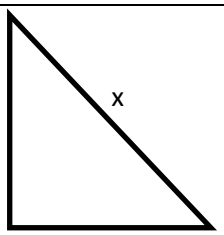	____	8.	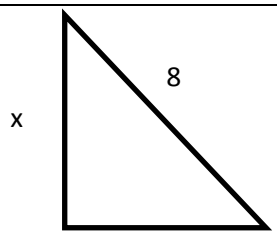	____
9.	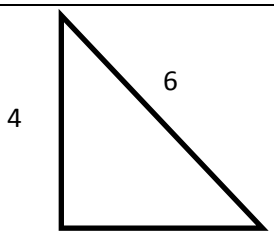	____	10.	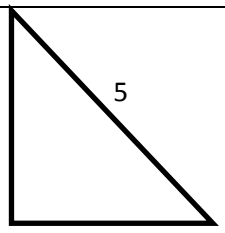	____

Tons of Free Math Worksheets at: © www.mathworksheetsland.com