Name: _____ Date _____

Topic : *Transformation - Identify Line Reflection - Worksheet 1*

Is this reflection?

1.

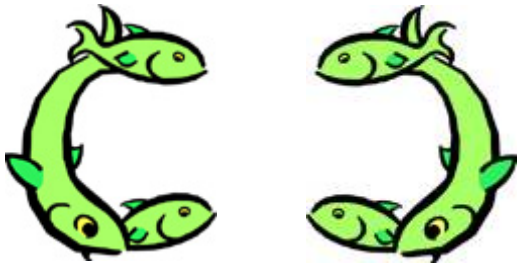

2.

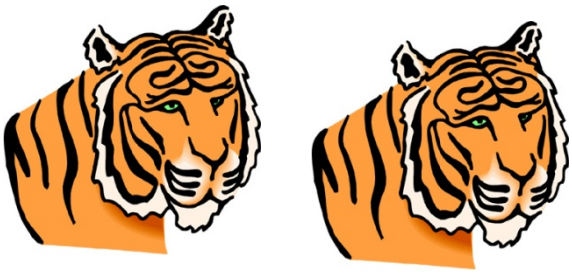

3.

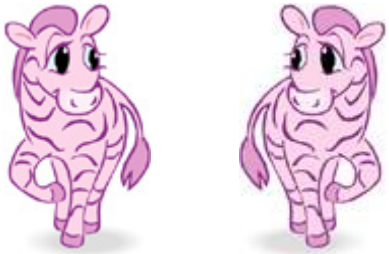

4.

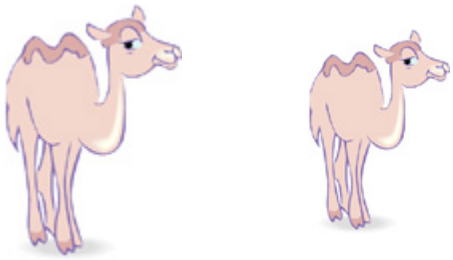

5.

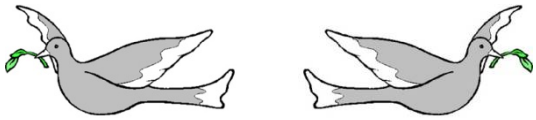

6.

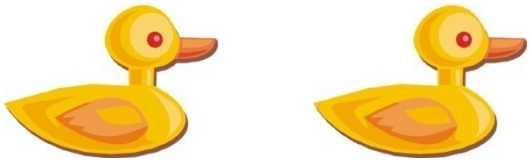

7.

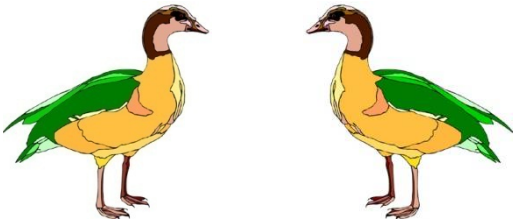

8.

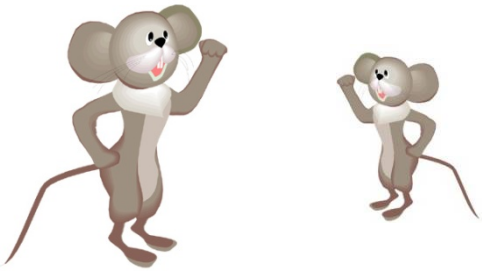

9.

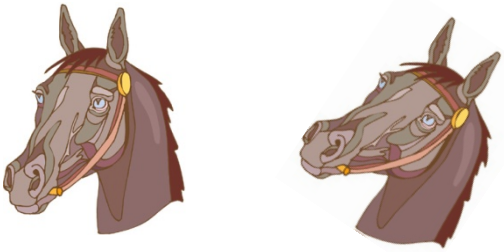

10.

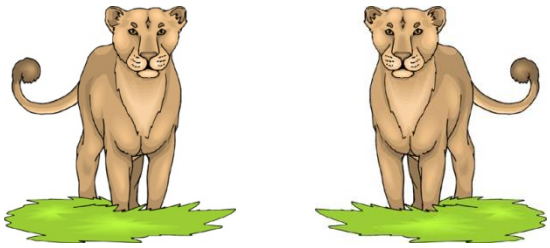

Tons of Free Math Worksheets at: © www.mathworksheetsland.com

Name: _____ Date _____

Topic : *Transformation - Identify Line Reflection - Worksheet 2*

Is this reflection?

1.

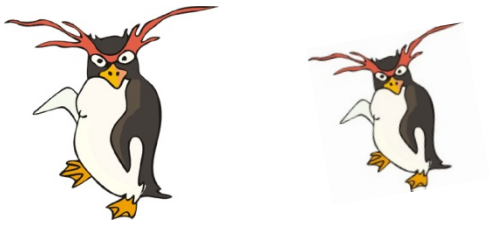

2.

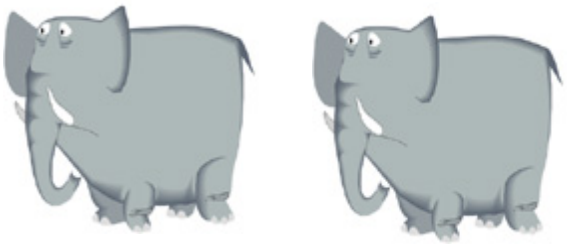

3.

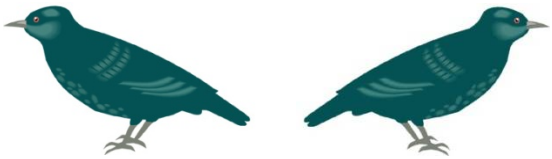

4.

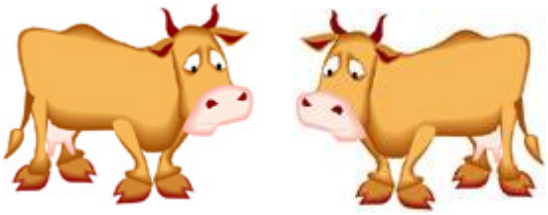

5.

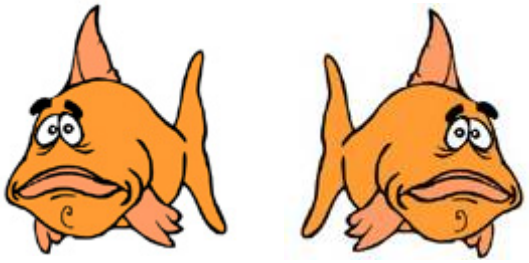

6.

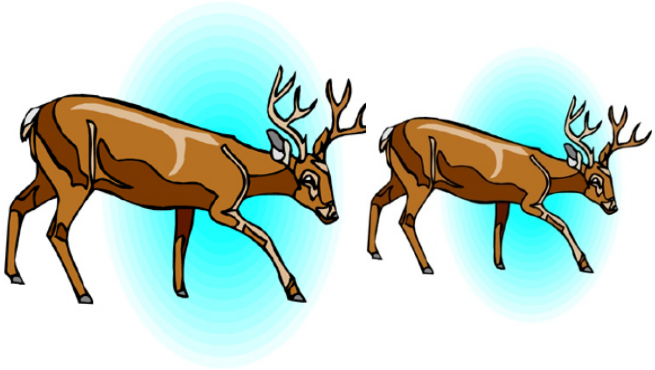

7.

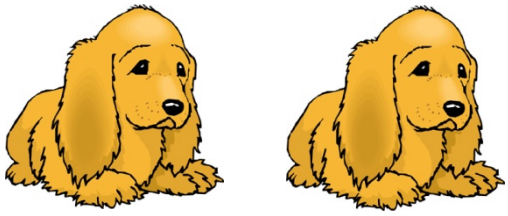

8.

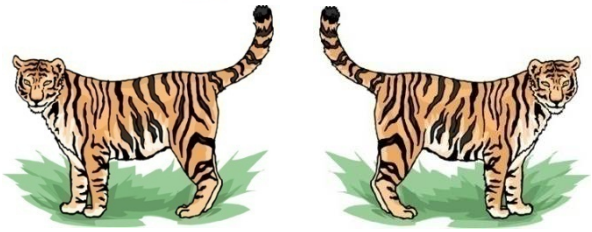

9.

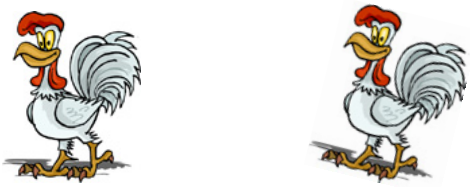

10.

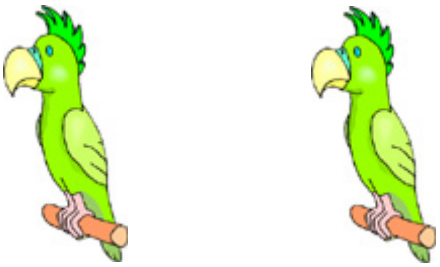

Tons of Free Math Worksheets at: © www.mathworksheetsland.com

Name: _____ Date _____

Topic: *Transformation - Identify Line Reflection - Worksheet 3*

Is this reflection?

1.

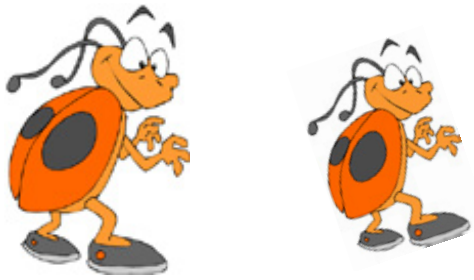

2.

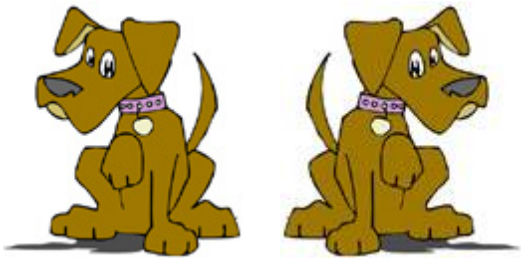

3.

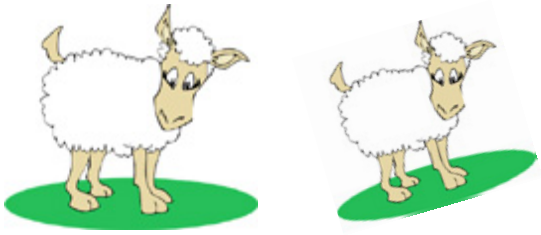

4.

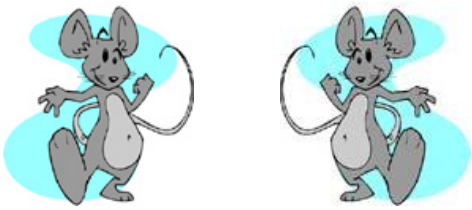

5.

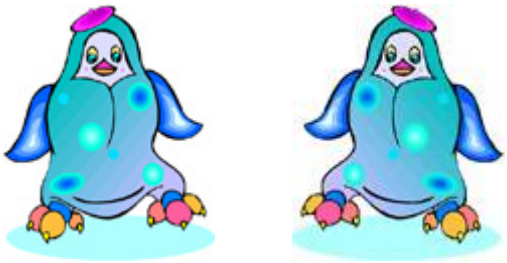

6.

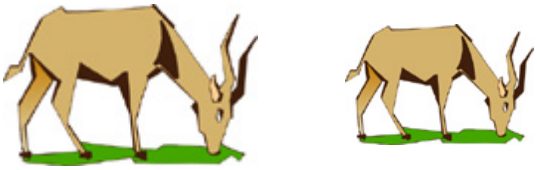

7.

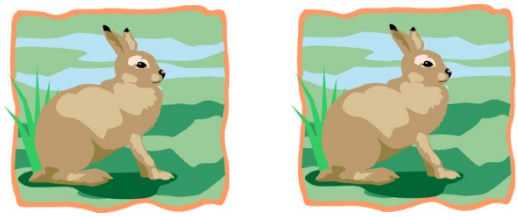

8.

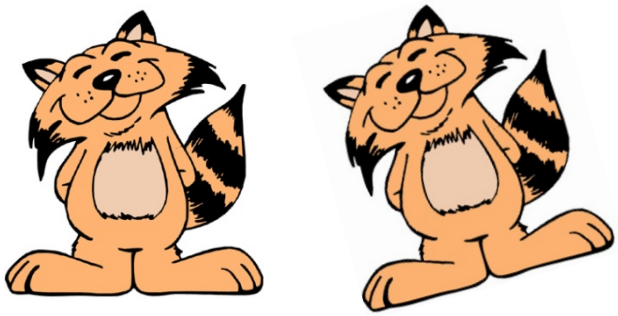

9.

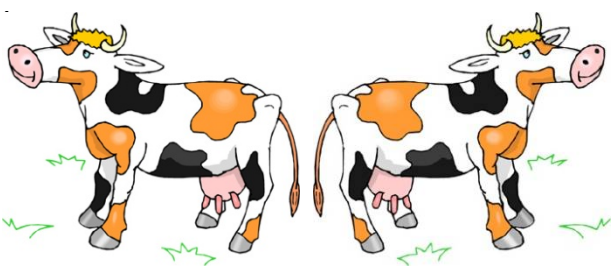

10.

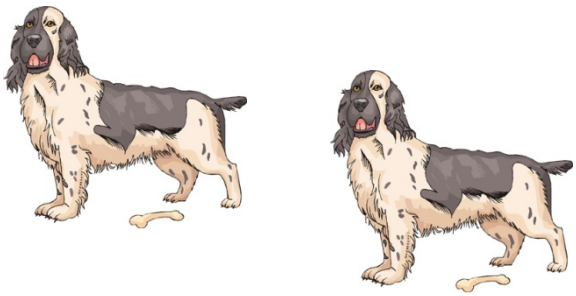

Name: _____ Date _____

Topic : *Transformation - Identify Line Reflection - Worksheet 4*

Is this reflection?

1.

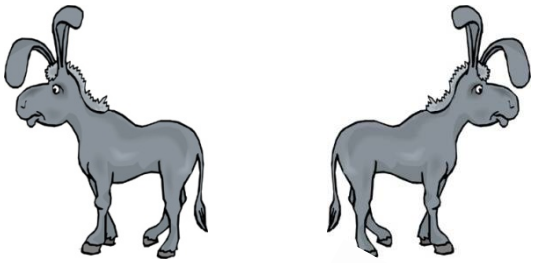

2.

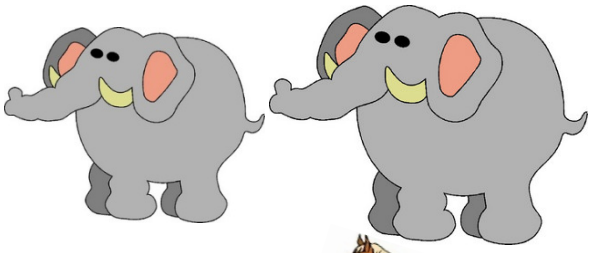

3.

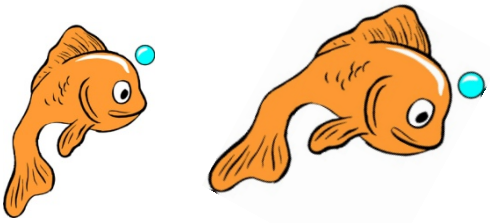

4.

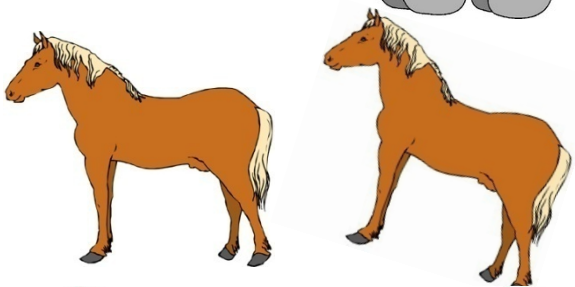

5.

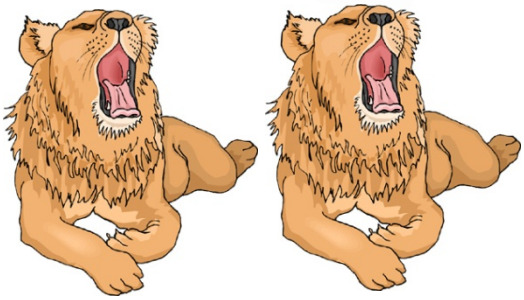

6.

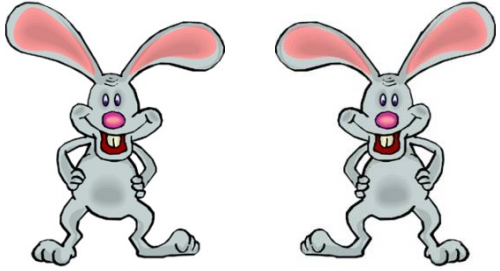

7.

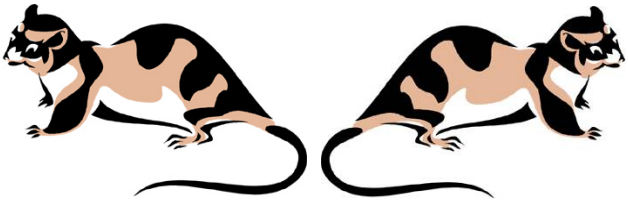

8.

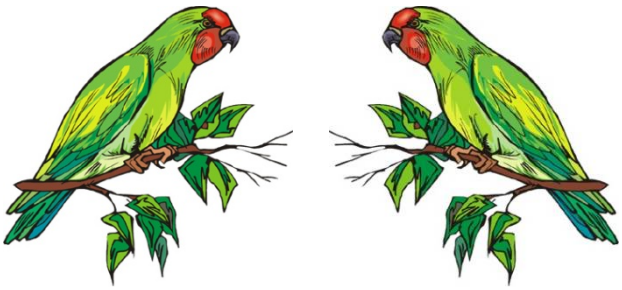

9.

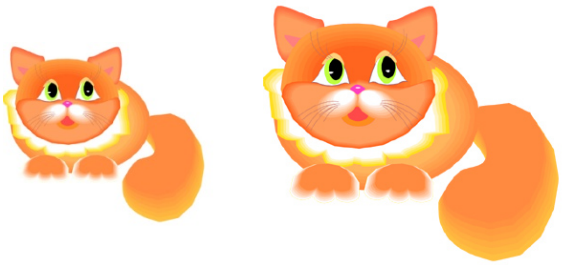

10.

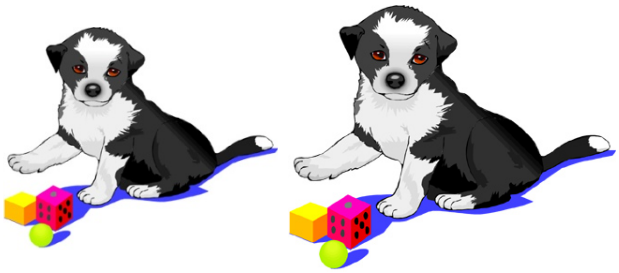

Tons of Free Math Worksheets at: © www.mathworksheetsland.com

Name: _____ Date _____

Topic: *Transformation - Identify Line Reflection - Worksheet 5*

Is this reflection?

1.

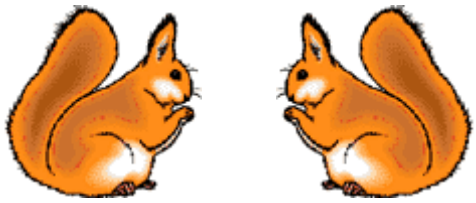

2.

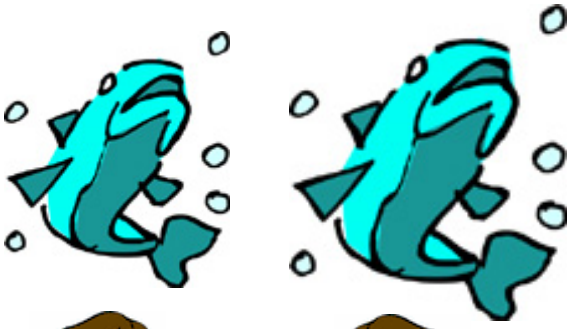

3.

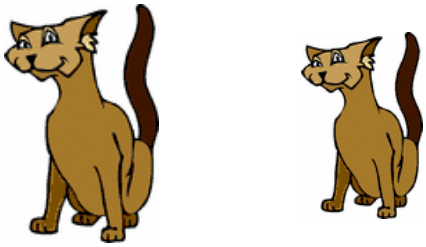

4.

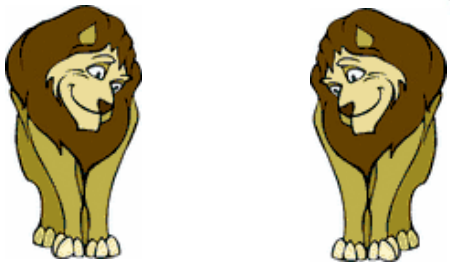

5.

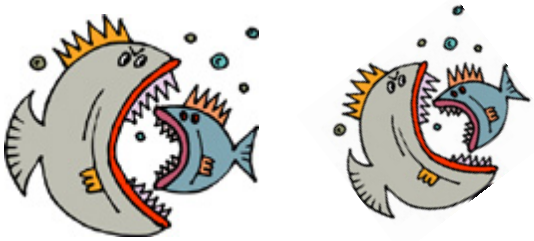

6.

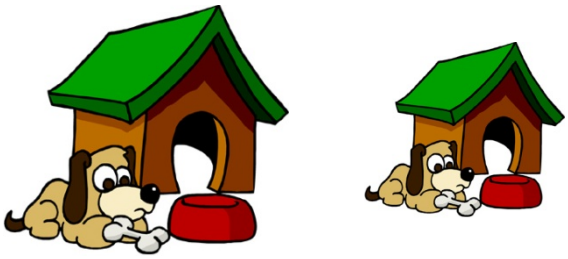

7.

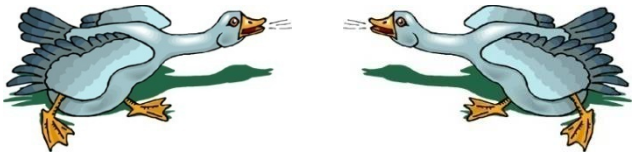

8.

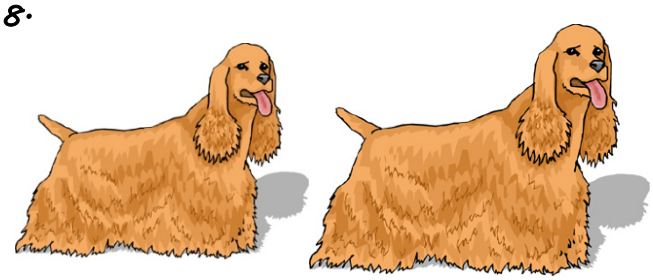

9.

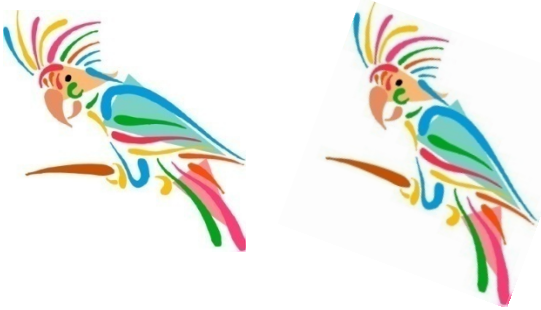

10.

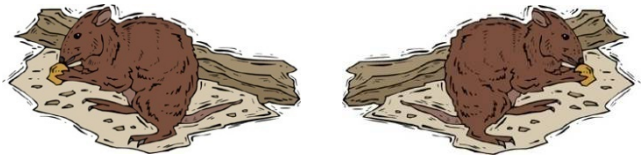

Tons of Free Math Worksheets at: © www.mathworksheetsland.com