Name _____ Date _____

Unit Rates and Ratios of Fractions - Independent Practice Worksheet

Complete all the problems. Make sure to draw pictures to help you solve the problems.

1.

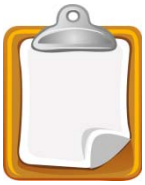

Ethan writes 1/6 of a page in 1/12 of a minute. How much time does it take him to write a full page?

2.

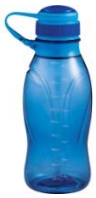

William fills 1/3 of a water bottle in 1/6 of a minute. How much time will it take him to fill the bottle?

3.

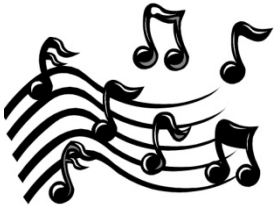

Michael plays 1/5 of a song in 1/15 of a minute. How much time will it take him to play an entire song?

4.

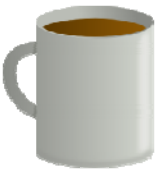

Gabriel used 1/3 of a liter of milk to make 1/9 of a jug of tea. How much milk is required to fill the jug?

5.

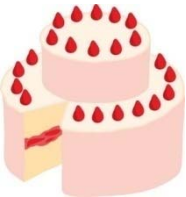

Isaac used 1/4 of an ounce of nuts to make 1/12 pound of cake. How many ounces of nuts are needed to make a cake?

Tons of Free Math Worksheets at: © www.mathworksheetsland.com

Name _____ Date _____

6.

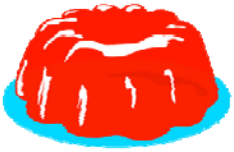

Samuel used 1/5 of an ounce of butter to make 1/15 of a pound of jelly. How many ounces of butter are needed to make a pound of jelly?

7.

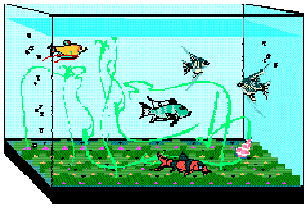

Jacob used 1/7 of a liter of water to fill 1/9 of the fish aquarium. How many liters of water are needed to fill the aquarium?

8.

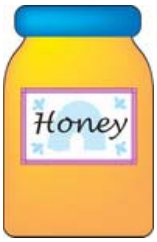

Mason used 1/6 of a gram of honey to make 1/12 of a pan of pudding. How many grams of honey are needed to make a full pan of pudding?

9.

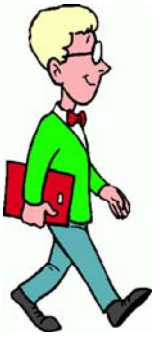

Aiden walked 1/8 of a mile in 1/16 of an hour. Compute the unit rate as the complex fraction.

10.

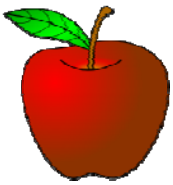

Noah eats 1/3 of an apple in 1/6 of a minute. How much time will it take him to eat a full apple?

Tons of Free Math Worksheets at: © www.mathworksheetsland.com