Name _____ Date _____

Topic: *Determine Grid Location: Worksheet 1*

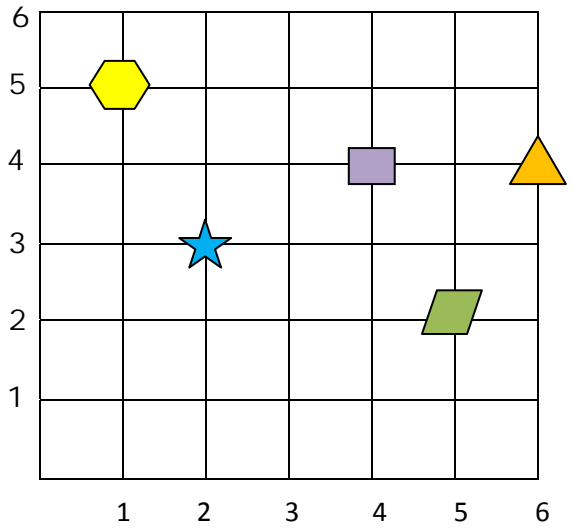

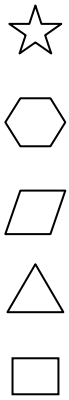

(A) Find the x, y coordinate position of

_____

_____

_____

_____

_____

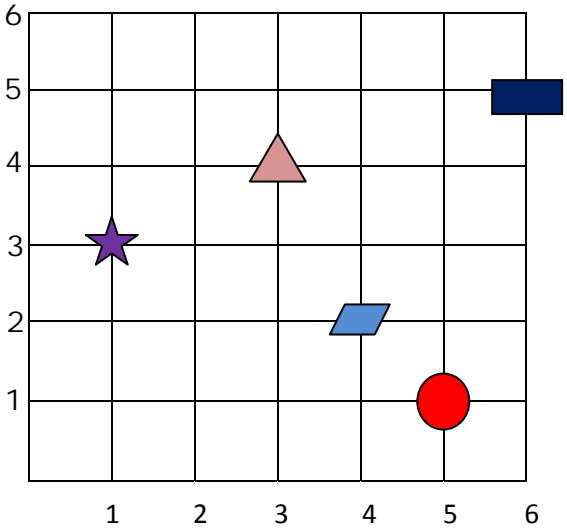

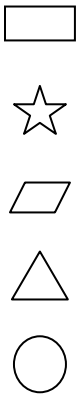

(B) Find the x, y coordinate position of

_____

_____

_____

_____

_____

Tons of Free Math Worksheets at: © www.mathworksheetsland.com

Name _____ Date _____

Topic: *Determine Grid Location: Worksheet 2*

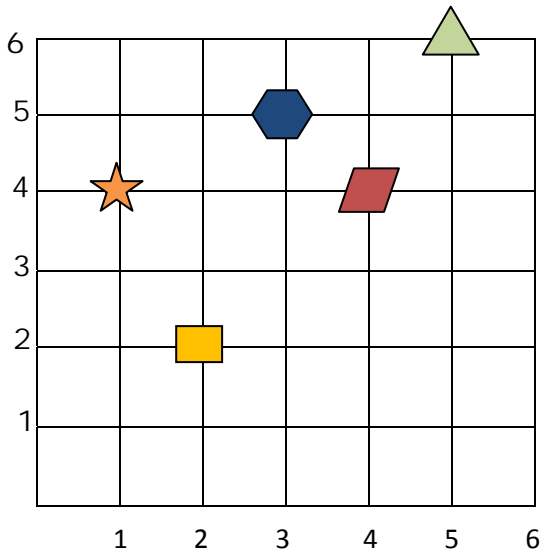

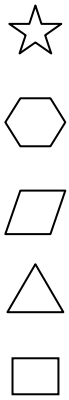

(A) Find the x, y coordinate position of

_____

_____

_____

_____

_____

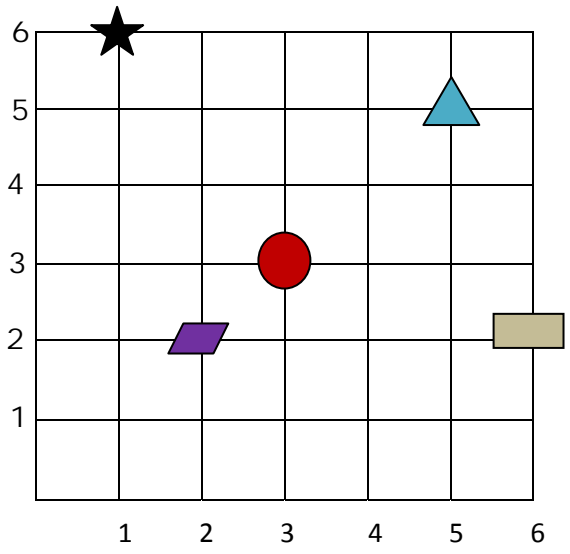

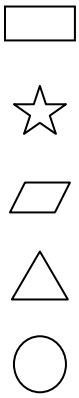

(B) Find the x, y coordinate position of

_____

_____

_____

_____

_____

Tons of Free Math Worksheets at: © www.mathworksheetsland.com

Name _____ Date _____

Topic: *Determine Grid Location: Worksheet 3*

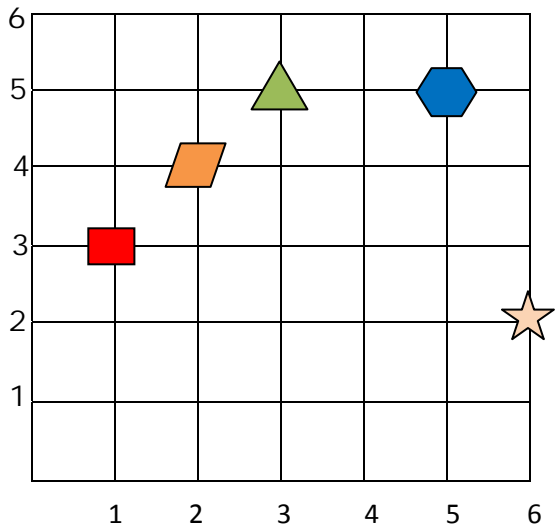

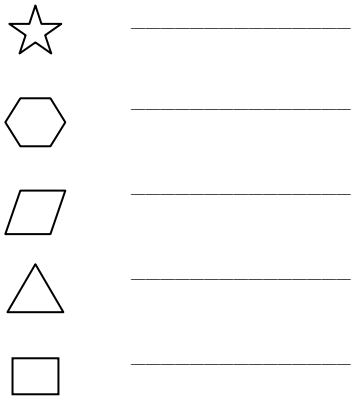

(A) Find the x, y coordinate position of

_____

_____

_____

_____

_____

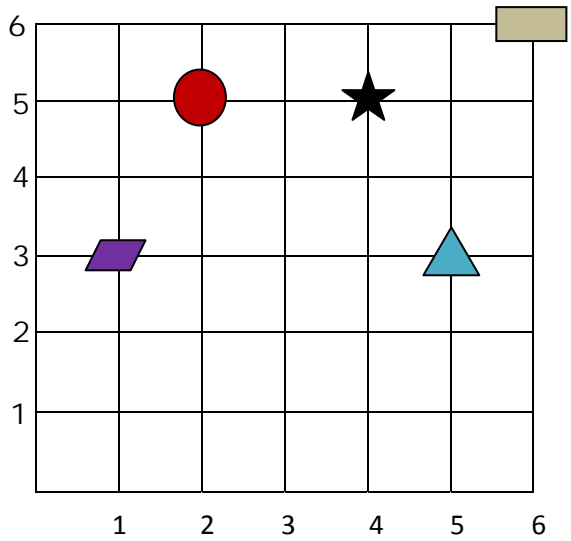

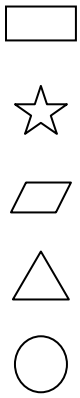

(B) Find the x, y coordinate position of

_____

_____

_____

_____

_____

Tons of Free Math Worksheets at: © www.mathworksheetsland.com

Name _____ Date _____

Topic: *Determine Grid Location: Worksheet 4*

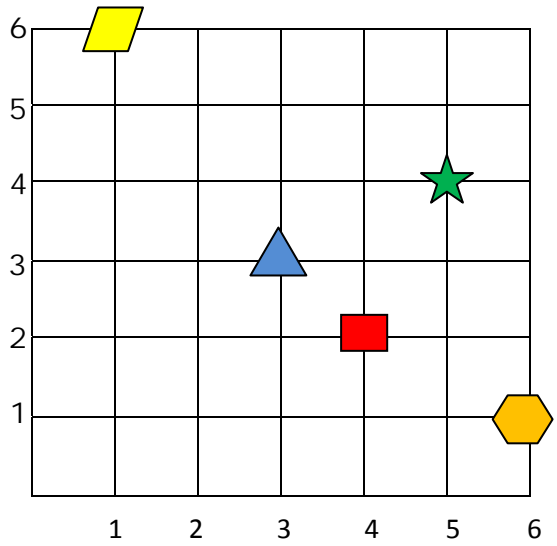

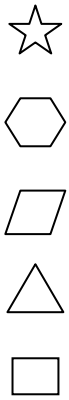

(A) Find the x, y coordinate position of

_____

_____

_____

_____

_____

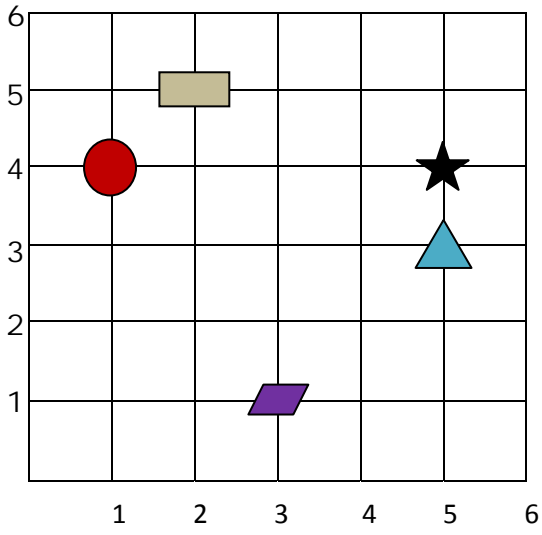

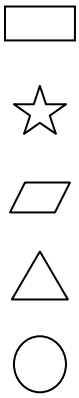

(B) Find the x, y coordinate position of

_____

_____

_____

_____

_____

Tons of Free Math Worksheets at: © www.mathworksheetsland.com

Name _____ Date _____

Topic: *Determine Grid Location (No Reference Points): Worksheet 5*

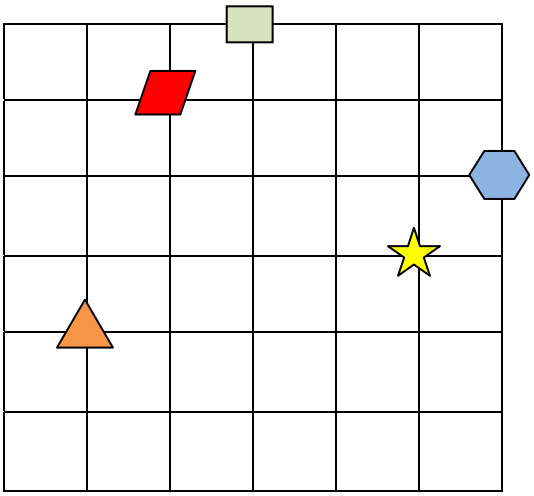

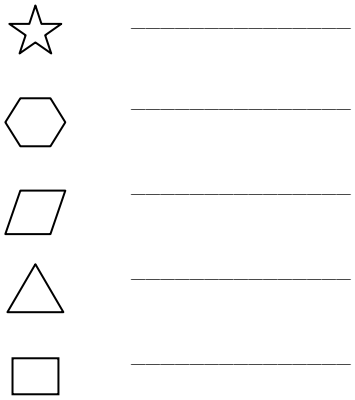

(A) Find the x, y coordinate position of

_____

_____

_____

_____

_____

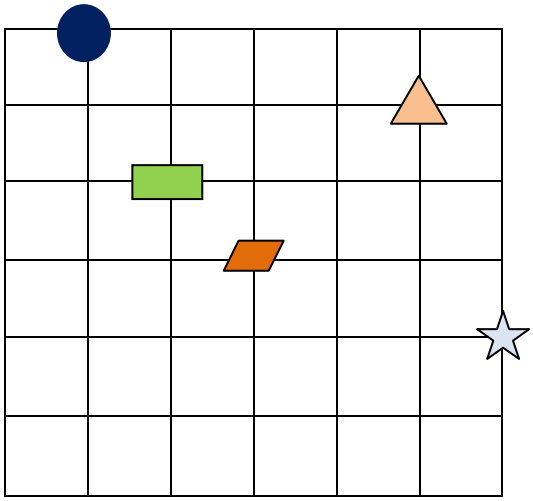

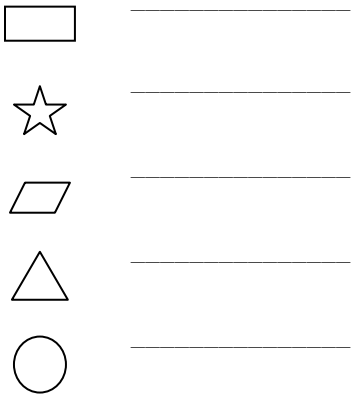

(B) Find the x, y coordinate position of

_____

_____

_____

_____

_____