Name _____ Date _____

Understand Signs of Numbers in Ordered Pairs - Matching Worksheet

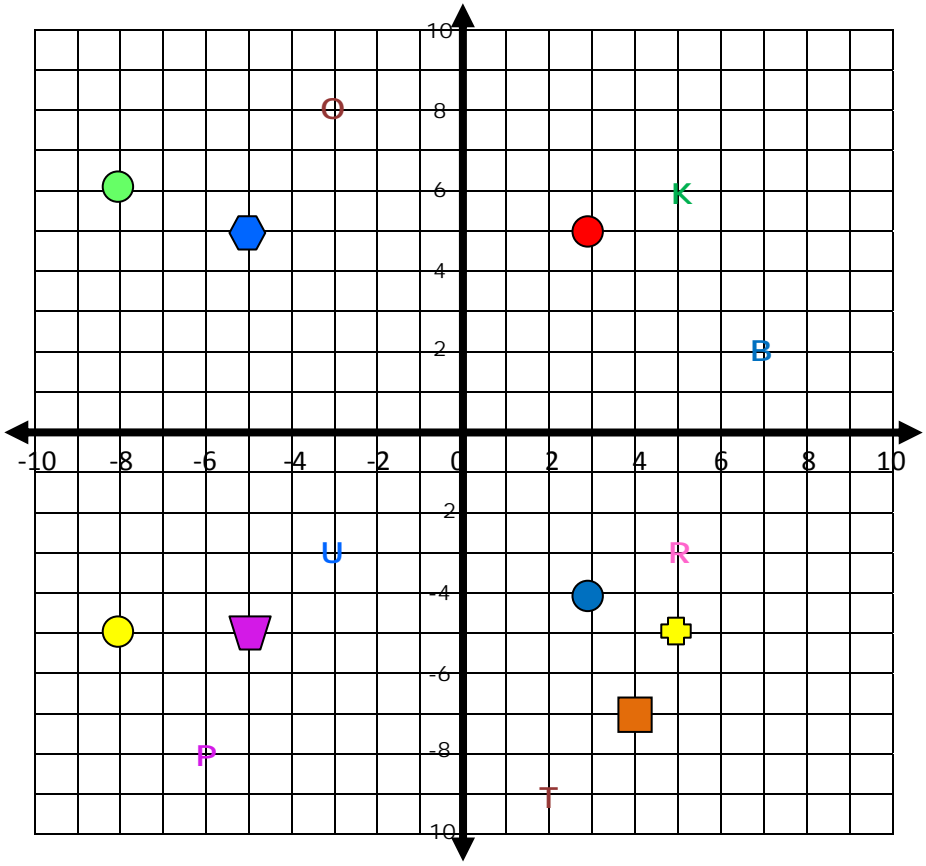

Match the following questions to their correct answers. Write the letter of the answer that matches the question.

_____ 1. Which shape is at (4,-7)? a. ▼

_____ 2. Which quadrant is the green circle in? b. iv

_____ 3. Which point is in Quadrant II? c. ■

i) (-3, -8) ii) (2, -9) iii) (5, 4) iv) (-2, 7)

_____ 4. Which shape is at (-5,-5)? d. ii

Tons of Free Math Worksheets at: © www.mathworksheetsland.com