Name _____ Date _____

Cubic Volume: Multiplication Relationships - Independent Practice Worksheet

Complete all the problems.

1.

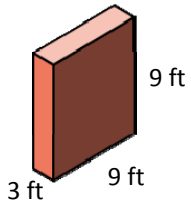

What is the volume?

2.

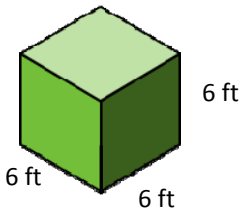

What is the volume?

3.

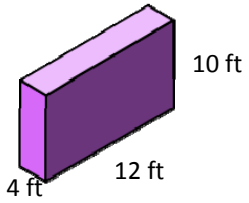

What is the volume?

4.

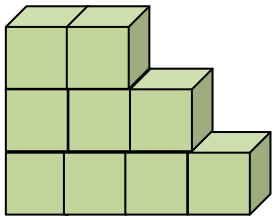

How many cube units are in this object?

5.

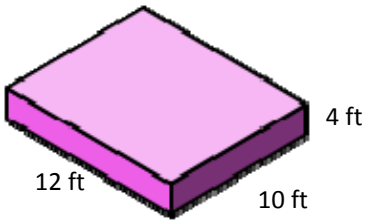

What is the volume?

Tons of Free Math Worksheets at: © www.mathworksheetsland.com

Name _____ Date _____

6.

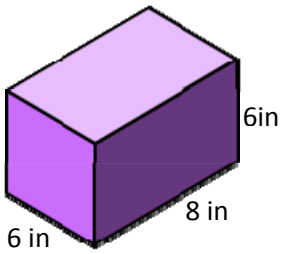

What is the volume?

7.

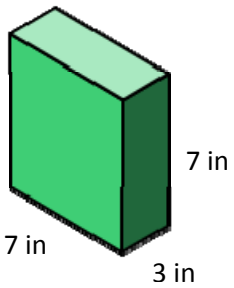

What is the volume?

8.

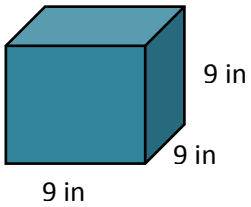

What is the volume?

9.

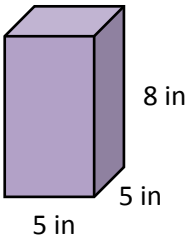

What is the volume?

10.

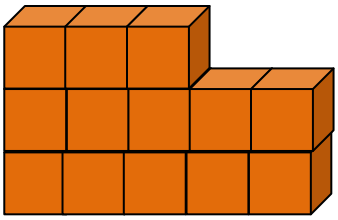

How many cube units are in this object?

Tons of Free Math Worksheets at: © www.mathworksheetsland.com