Name: _____ Date _____

Topic : Color Modeling Fractions - Worksheet 1

Color the following fractions:

1. 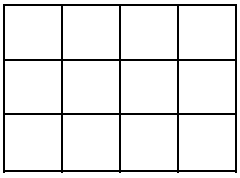 3/12

2. 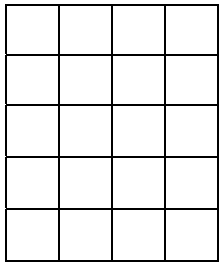 8/20

3. 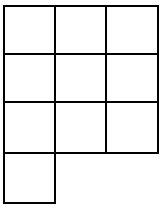 4/10

4. 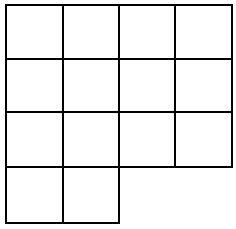 2/14

5. 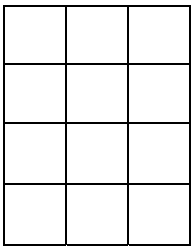 6/12

6. 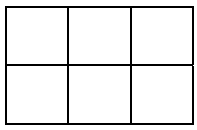 2/6

7. 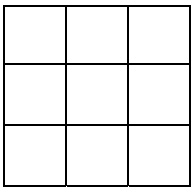 4/9

8. 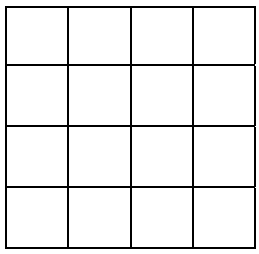 6/16

9. 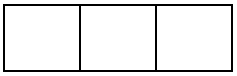 2/3

10. 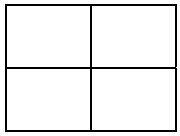 1/4

Tons of Free Math Worksheets at: © www.mathworksheetsland.com

Name: _____ Date _____

Topic : Color Modeling Fractions - Worksheet 2

Color the following fractions:

1. 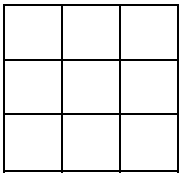 2/9

2. 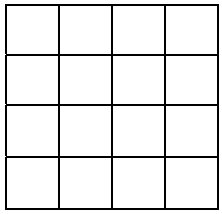 9/16

3. 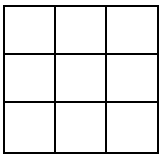 3/9

4. 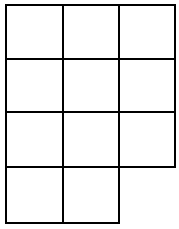 4/11

5. 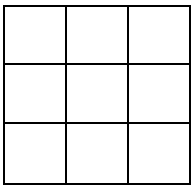 2/9

6. 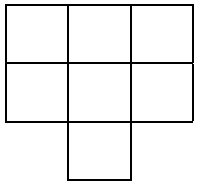 3/7

7. 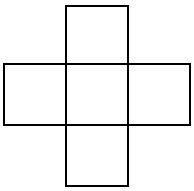 1/5

8. 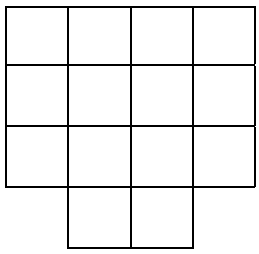 8/14

9. 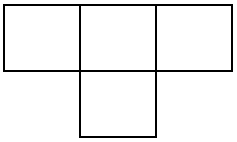 1/4

10. 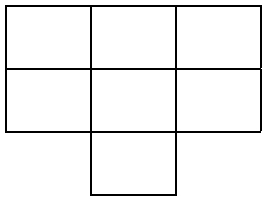 2/7

Tons of Free Math Worksheets at: © www.mathworksheetsland.com

Name: _____ Date _____

Topic : Color Modeling Fractions - Worksheet 3

Color the following fractions:

1. 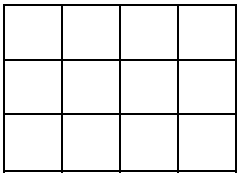 6/12

2. 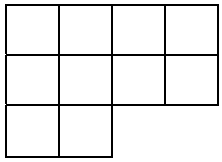 5/10

3. 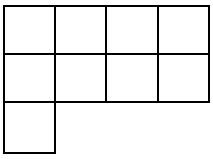 4/9

4. 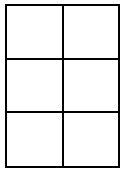 2/6

5. 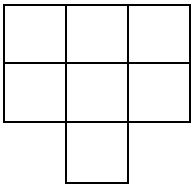 4/7

6. 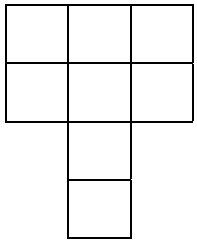 4/8

7. 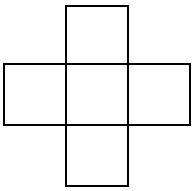 2/5

8. 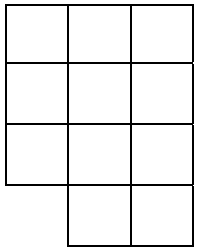 6/11

9. 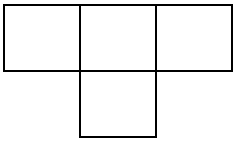 2/4

10. 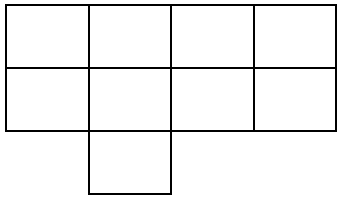 3/9

Tons of Free Math Worksheets at: © www.mathworksheetsland.com

Name: _____ Date _____

Topic : Color Modeling Fractions - Worksheet 4

Color the following fractions:

1. 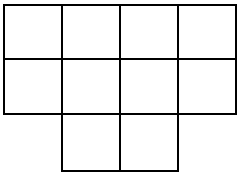 4/10

2. 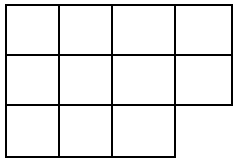 3/11

3. 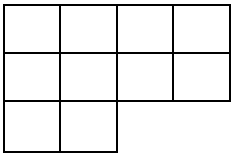 5/10

4. 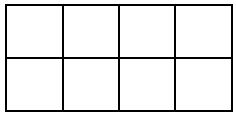 3/8

5. 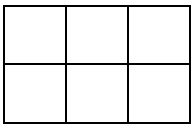 2/6

6. 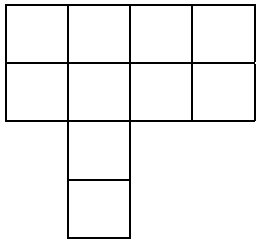 4/10

7. 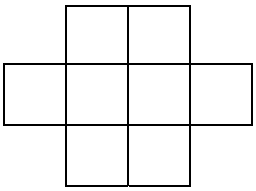 3/8

8. 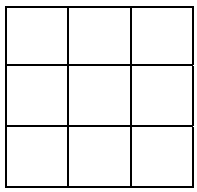 3/9

9. 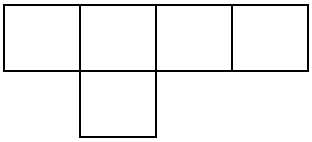 2/5

10. 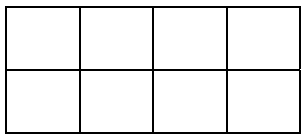 4/8

Tons of Free Math Worksheets at: © www.mathworksheetsland.com

Name: _____ Date _____

Topic : Color Modeling Fractions - Worksheet 5

Color the following fractions:

1. 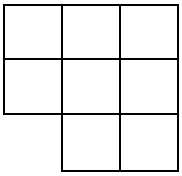

3/8

2. 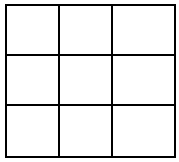

4/9

3. 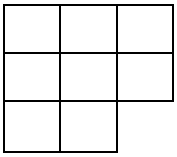

2/8

4. 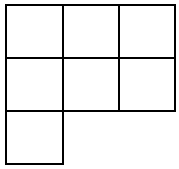

3/7

5. 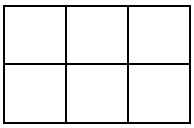

1/6

6. 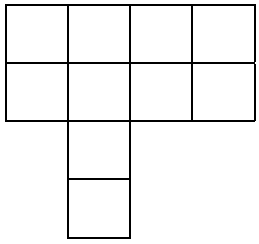

6/10

7. 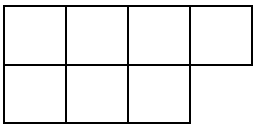

2/7

8. 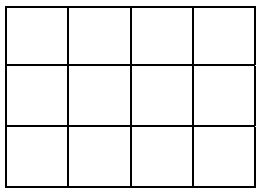

4/12

9. 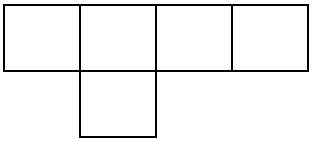

3/5

10. 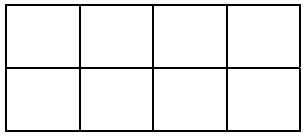

2/8

Tons of Free Math Worksheets at: © www.mathworksheetsland.com