Name _____ Date _____

Using Tiling to Find Area - Independent Practice Worksheet

Solve following problems:

1)

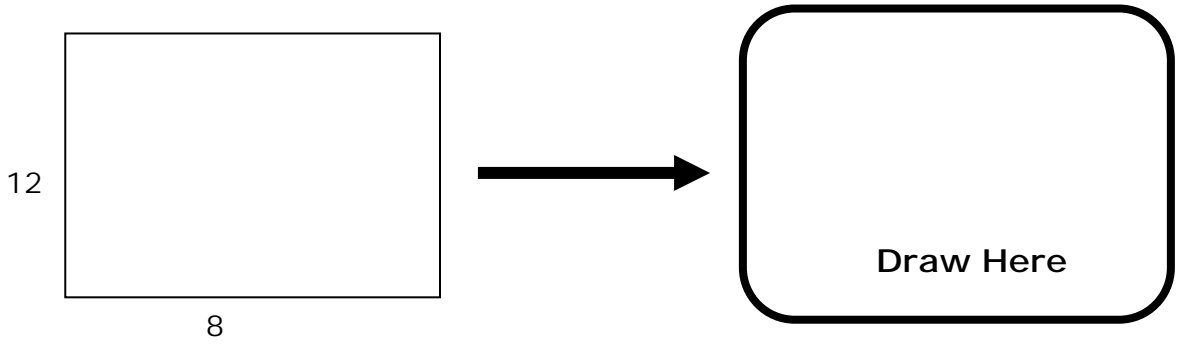

Break the rectangle into 4 equal parts by drawing and labeling the length of all four parts. Calculate the area before and after dividing it apart.

2)

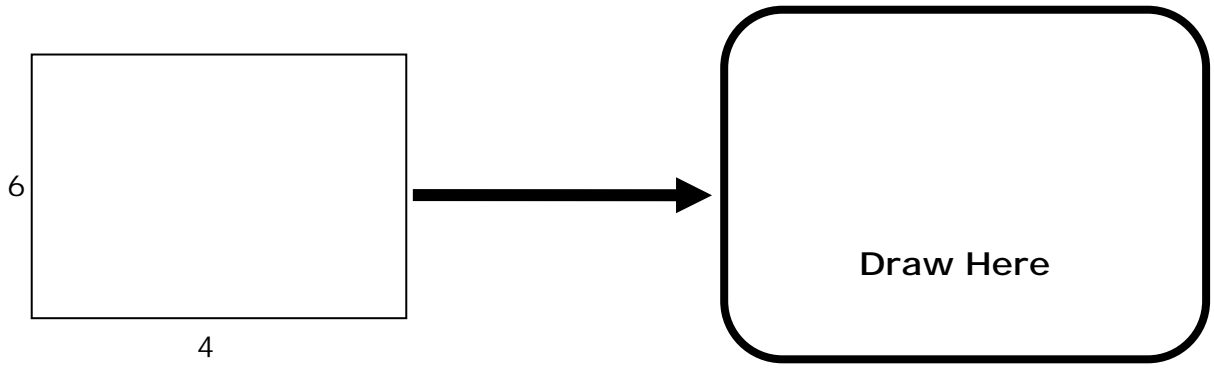

Divide the rectangle into 4 equal pieces. Draw and label the length of all four pieces. Calculate the area before and after breaking it apart.

3)

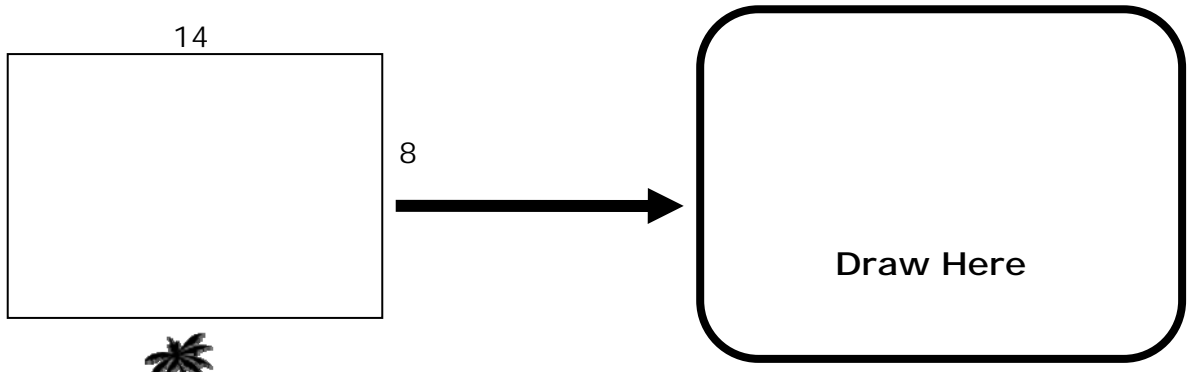

Break the rectangle into 4 equal segments. Label the length of all four segments. Calculate the area before and after breaking it apart.

Tons of Free Math Worksheets at: © www.mathworksheetsland.com

Name _____ Date _____

4)

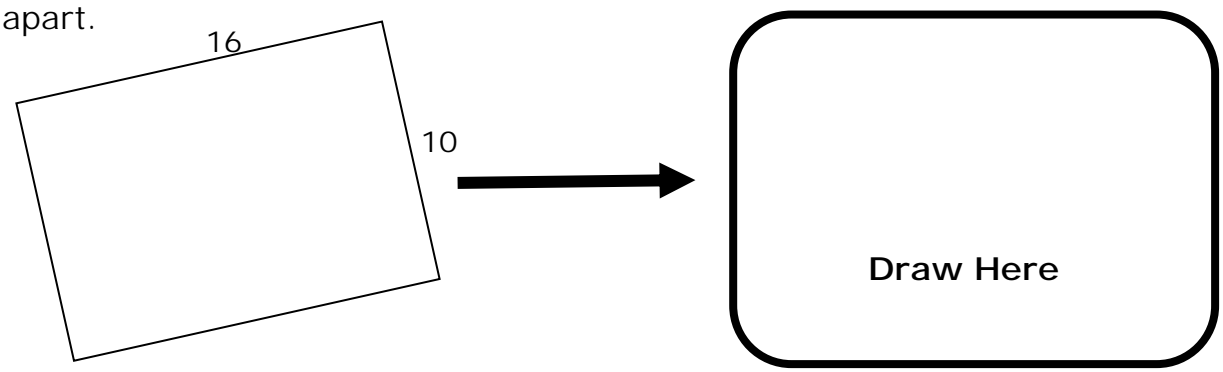

Divide the rectangle into 4 equal segments by drawing and labeling the length of all four segments. Calculate the area before and after breaking it apart.

5)

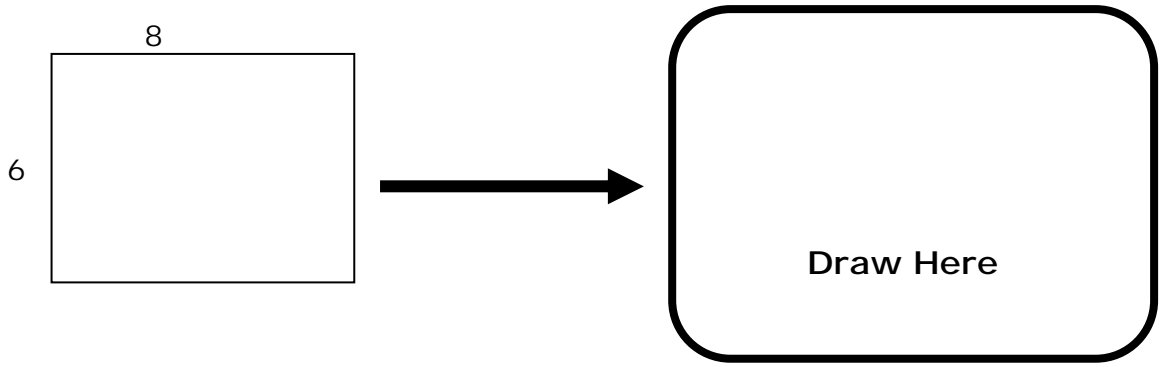

Break the rectangle into 4 equal parts. Draw and label the length of all four parts. Calculate the area before and after dividing it apart.

6)

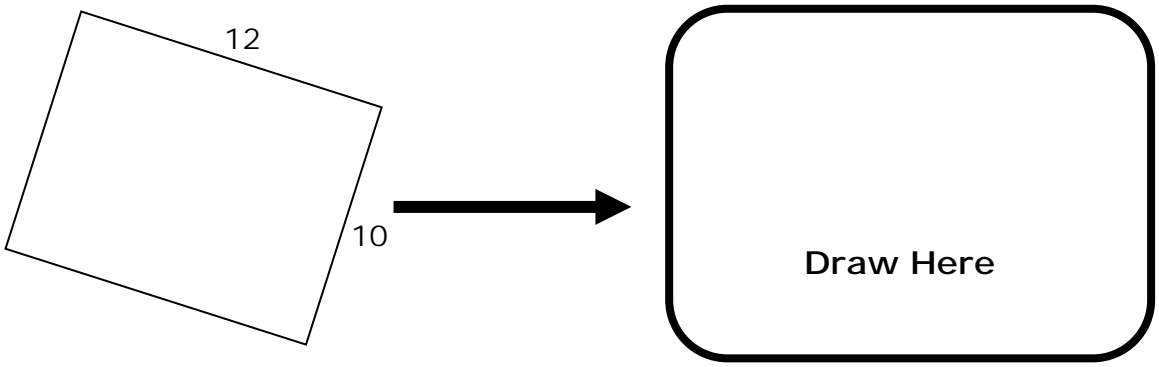

Break the rectangle into 4 equal parts. Label the length of all four parts. Calculate the area before and after breaking it apart.

Tons of Free Math Worksheets at: © www.mathworksheetsland.com

Name _____ Date _____

7)

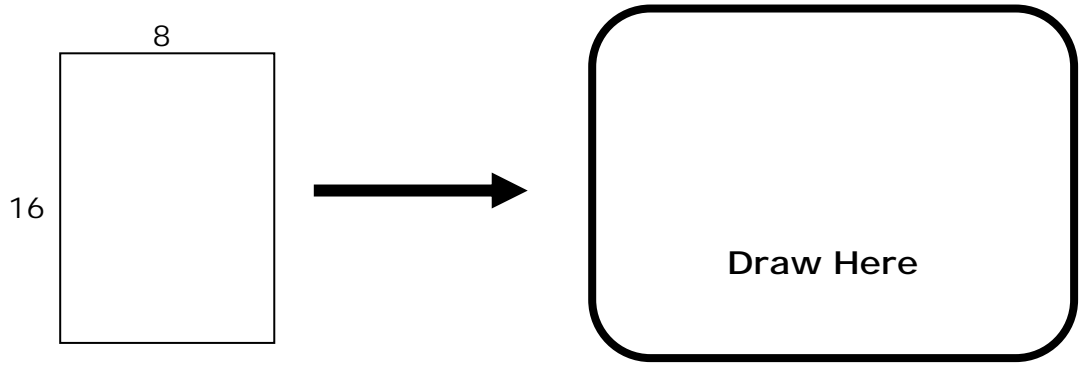

Divide the rectangle into 4 equal pieces. Draw and label the length of all four pieces. Calculate the area before and after dividing it apart.

8)

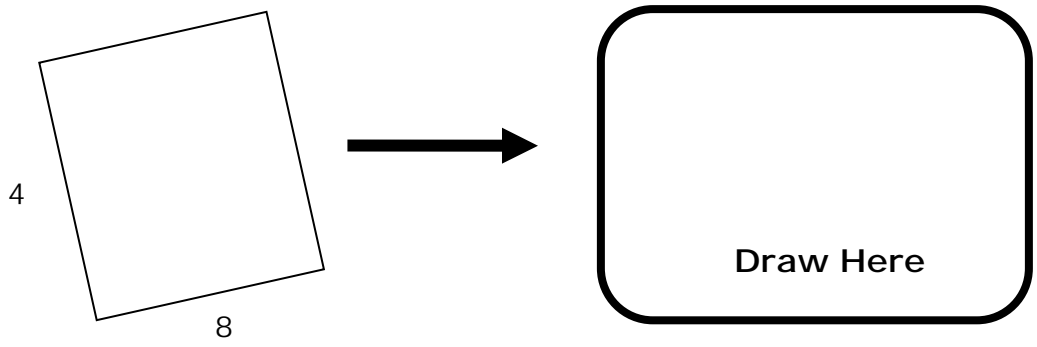

Break the rectangle into 4 equal parts by drawing and labeling the length of all four parts. Calculate the area before and after dividing it apart.

9)

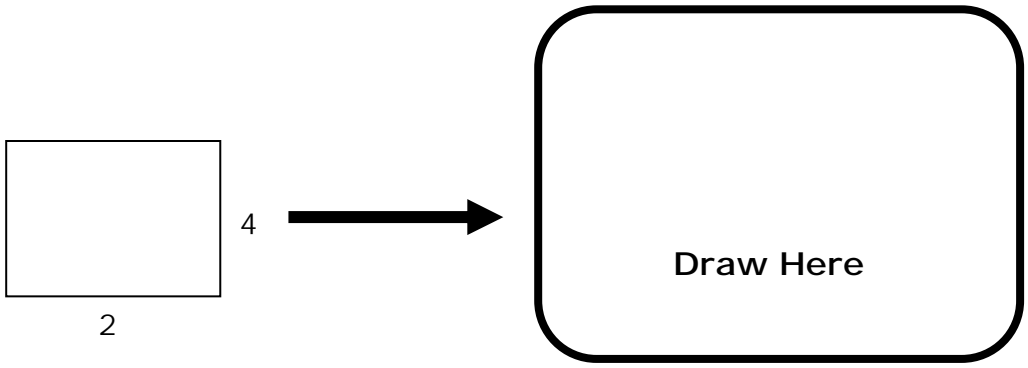

Divide the rectangle into 4 equal pieces. Draw and label the length of all four pieces. Calculate the area before and after breaking it apart.

Tons of Free Math Worksheets at: © www.mathworksheetsland.com

Name _____ Date _____

10)

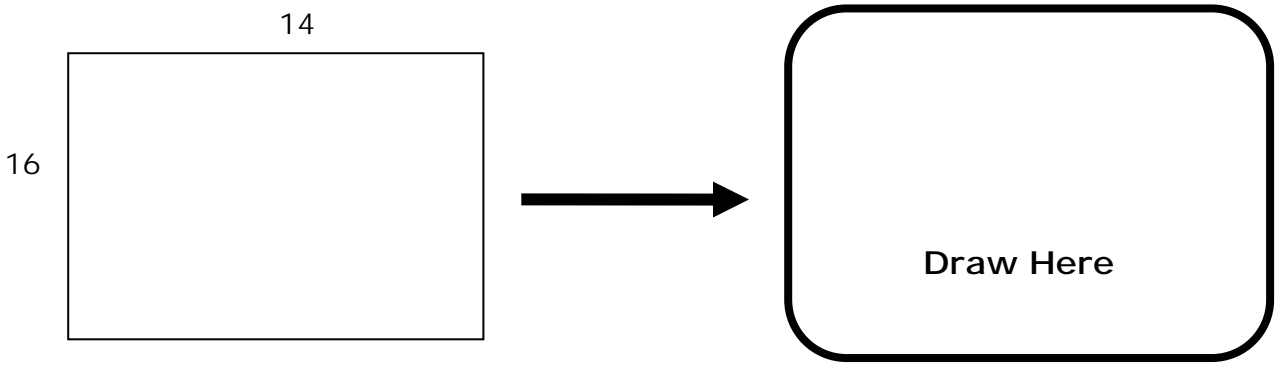

Break the rectangle into 4 equal parts. Label the length of all four segments. Calculate the area before and after breaking it apart.

Tons of Free Math Worksheets at: © www.mathworksheetsland.com