Name _____ Date _____

Count by 5s, 10s, and 100s Independent Practice Worksheet

1.)

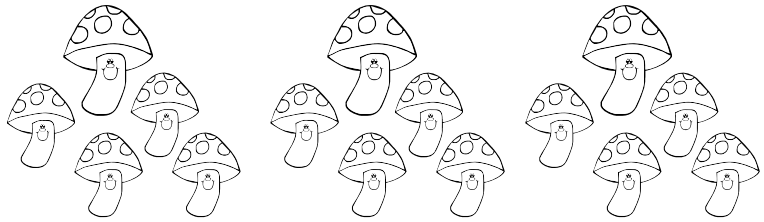

How many mushrooms are there? Count by fives.

2.)

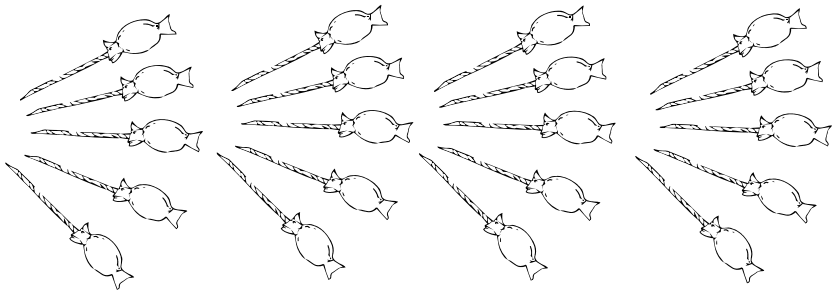

How many candies are there? Count by fives.

3.)

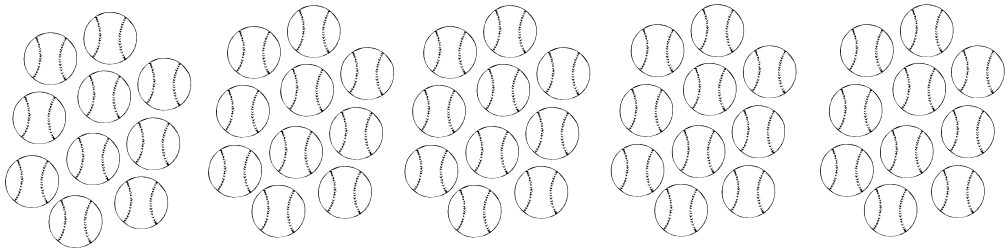

How many balls are there? Count by tens.

4.)

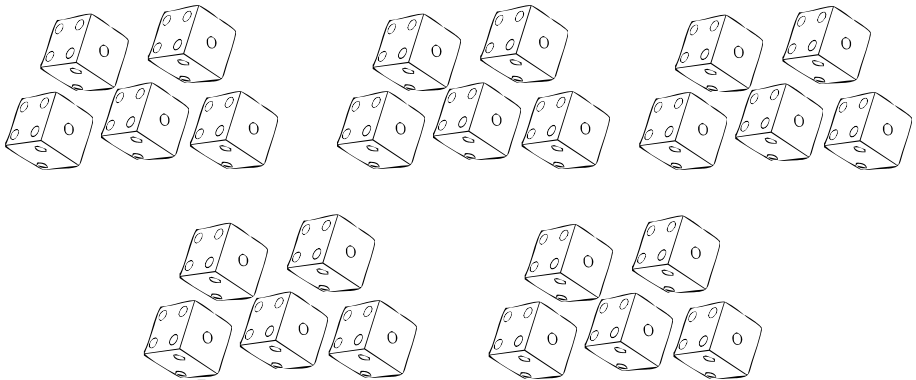

How many dice are there? Count by fives.

Tons of Free Math Worksheets at: © www.mathworksheetsland.com

Name _____ Date _____

5.)

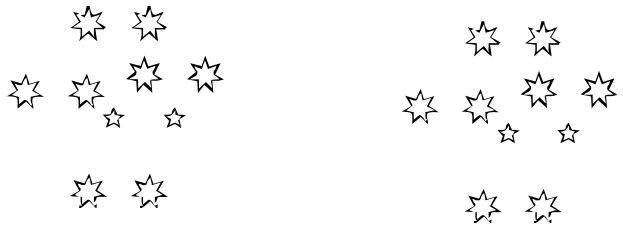

How many stars are there? Count by tens.

6.)

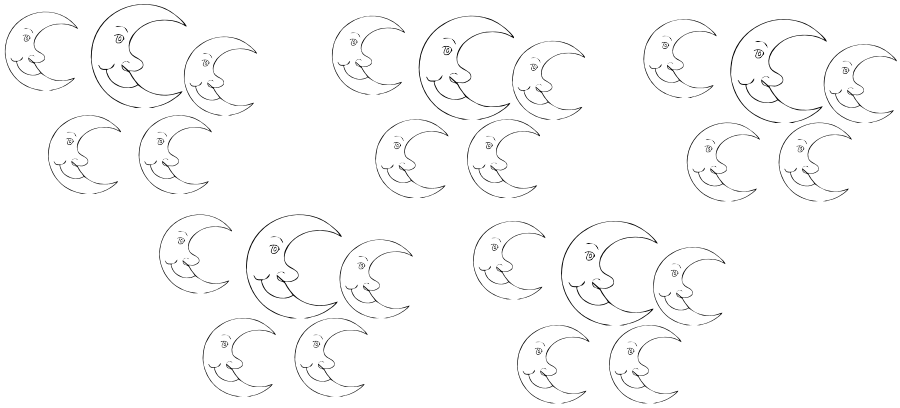

How many moons are there? Count by 5s.

7.)

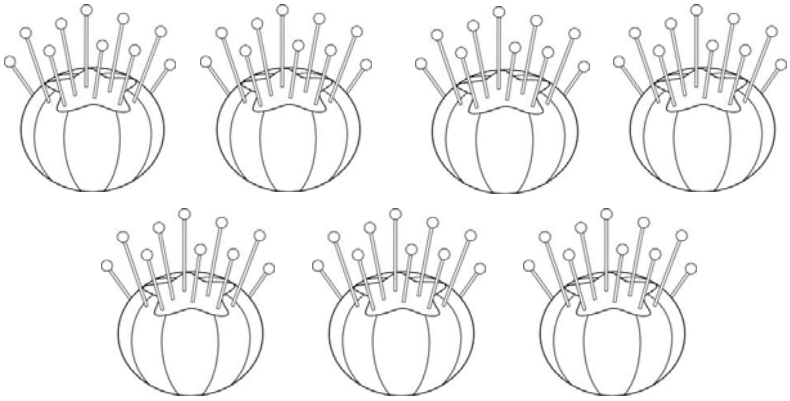

How many pins are there? Count by 10s.

8.)

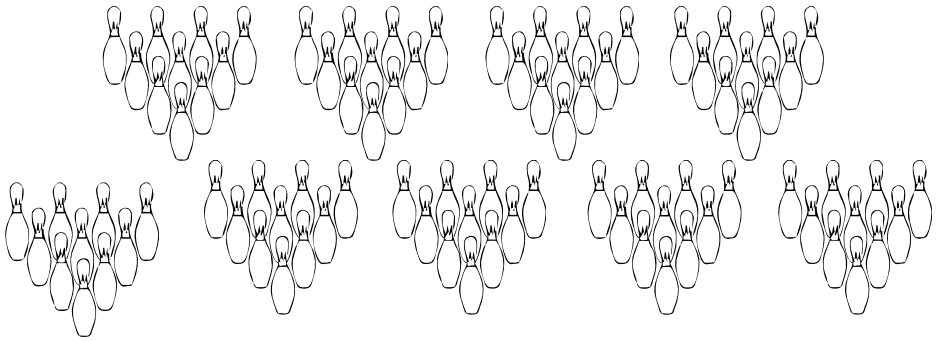

How many bottles are there? Count by 10s.

Tons of Free Math Worksheets at: © www.mathworksheetsland.com

Name _____ Date _____

9.)

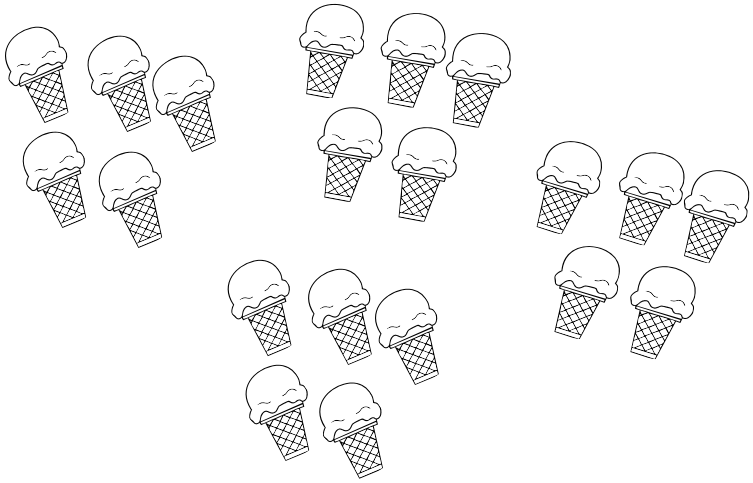

How many ice-creams are there? Count by 5s.

10.)

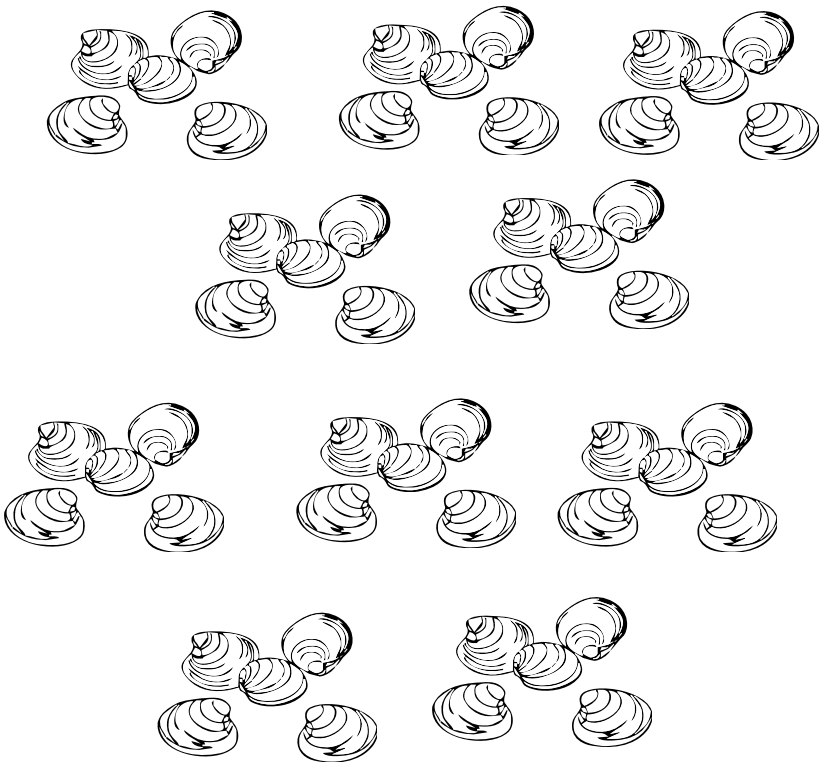

How many shells are there? Count by 5s.

Tons of Free Math Worksheets at: © www.mathworksheetsland.com