Name _____ Date _____

An odd or even number of members - Independent Practice

Count the pictures in each set. Write the total numbers and label them as even or odd.

1.)

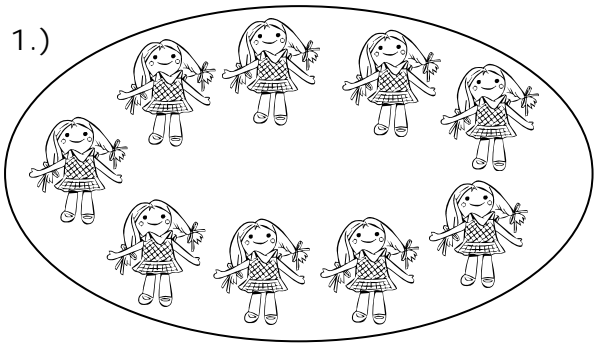

_____

2.)

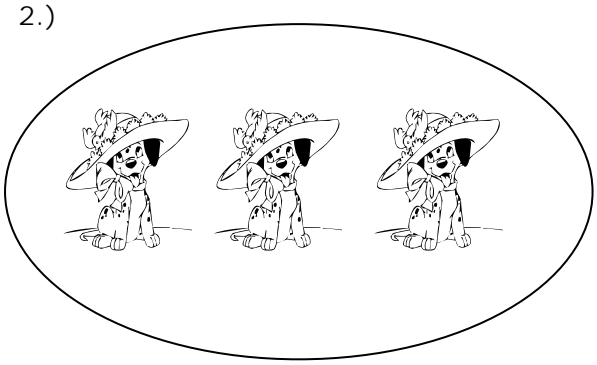

_____

3.)

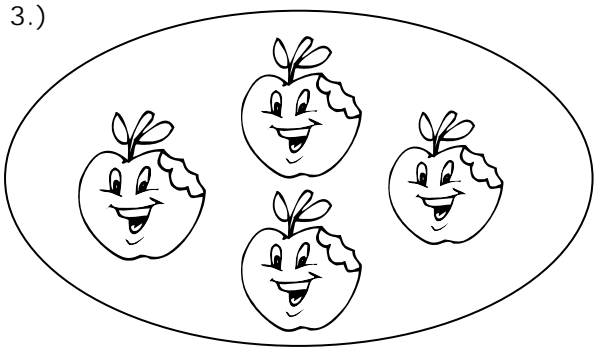

_____

4.)

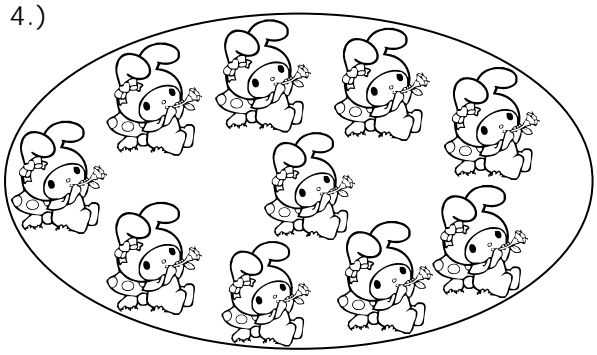

_____

Tons of Free Math Worksheets at: © www.mathworksheetsland.com

Name _____ Date _____

5.)

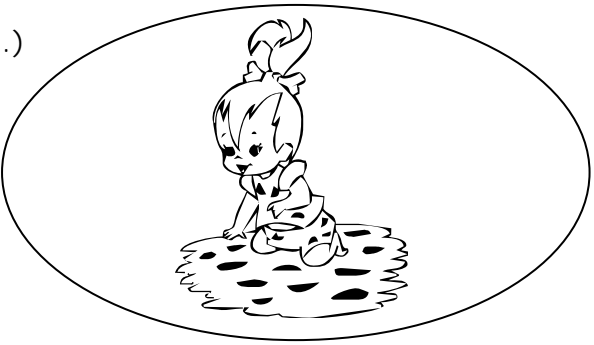

_____

6.)

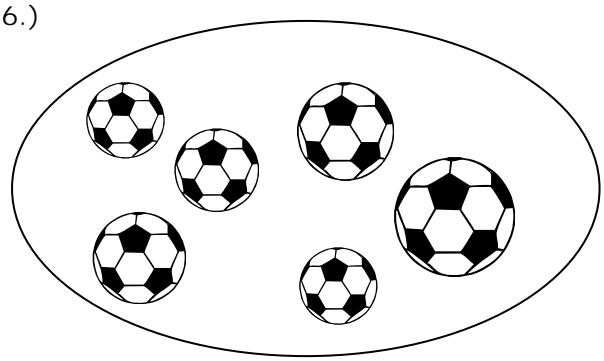

_____

7.)

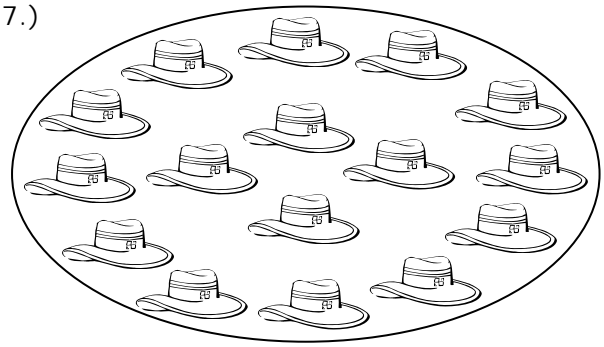

_____

8.)

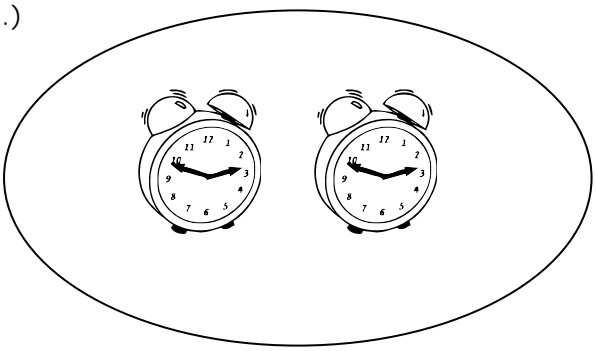

_____

Tons of Free Math Worksheets at: © www.mathworksheetsland.com

Name _____ Date _____

9.)

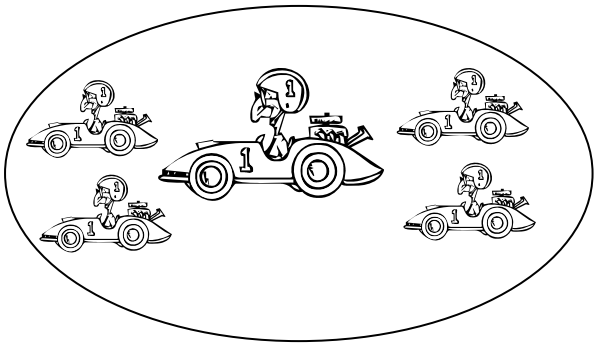

_____

10.)

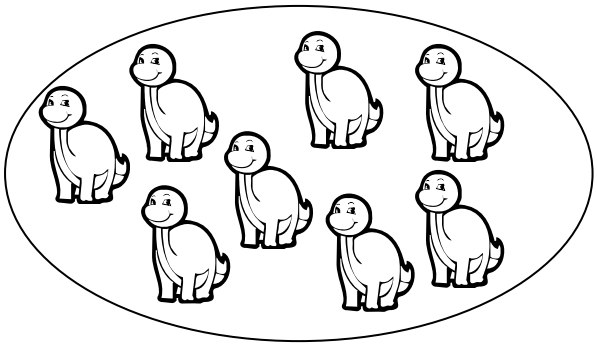

_____

11.)

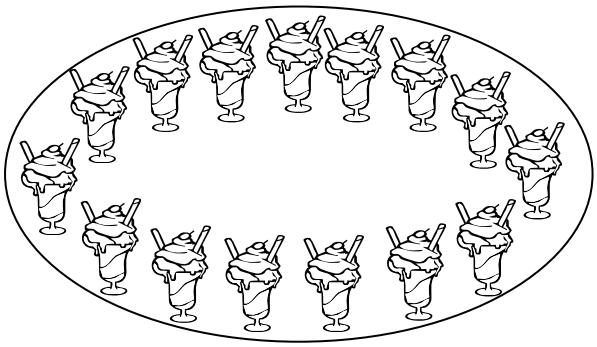

_____

12.)

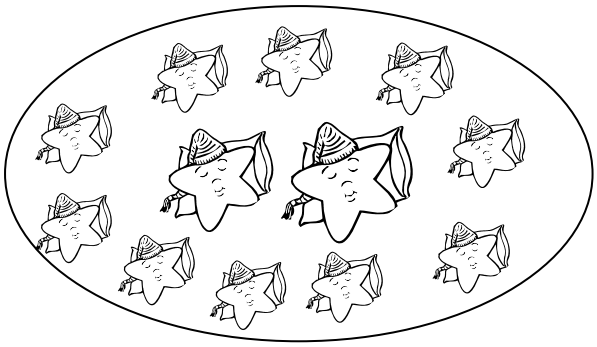

_____

Tons of Free Math Worksheets at: © www.mathworksheetsland.com