Name _____ Date _____

Topic: Visual place number: *Worksheet 1*

A. Count the groups of ten and the singles.

Add them together.

1)

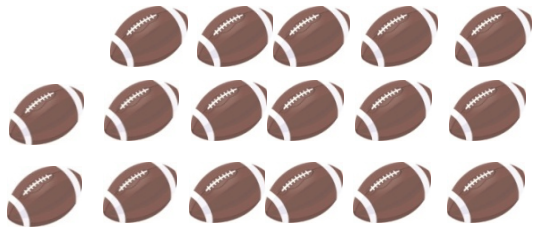

2)

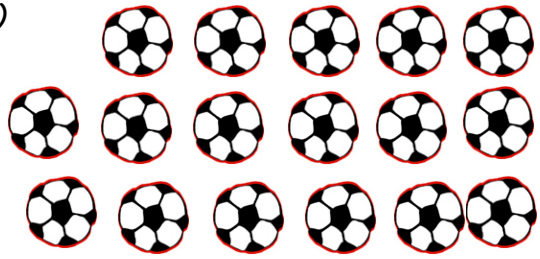

3)

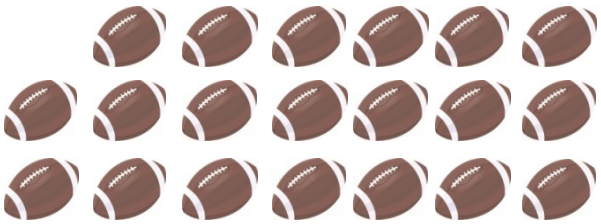

4)

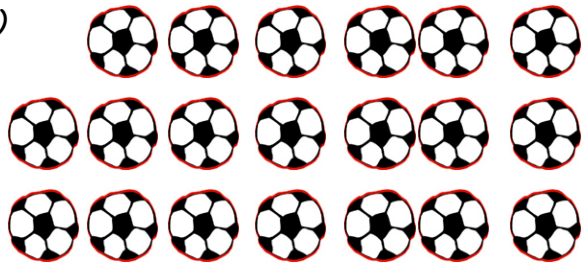

5)

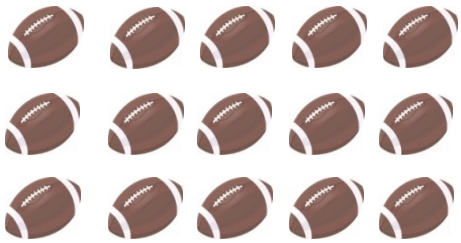

6)

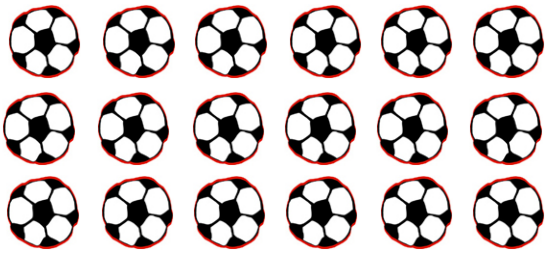

7)

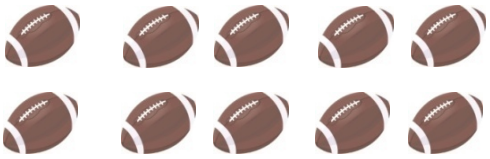

8)

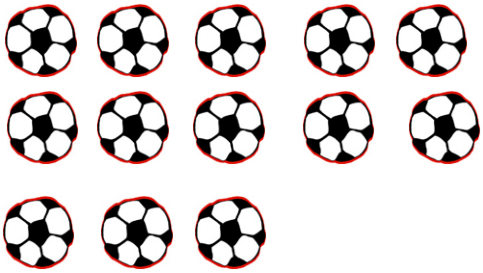

9)

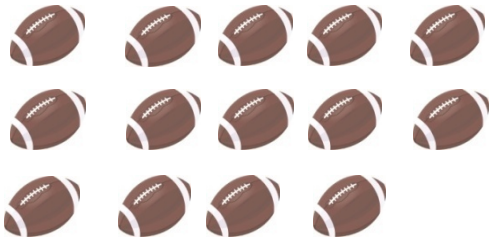

10)

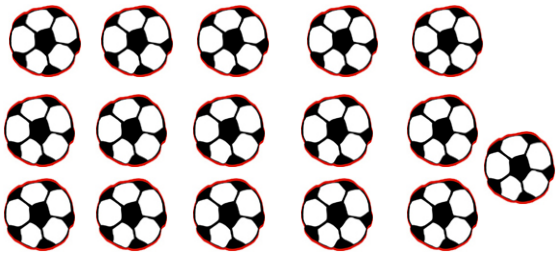

Tons of Free Math Worksheets at: © www.mathworksheetsland.com

Name _____ Date _____

Topic: Visual place number: *Worksheet 2*

A. Count the groups of ten and the singles.

Add them together.

1)

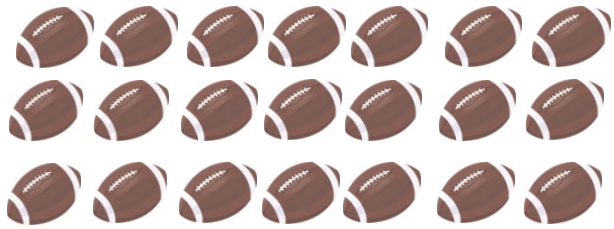

2)

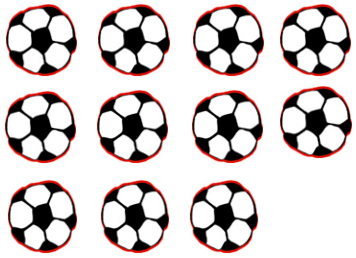

3)

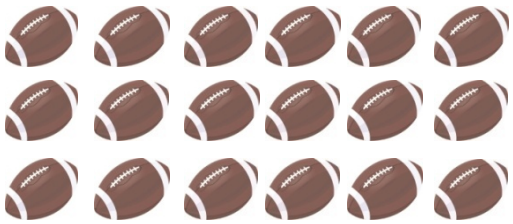

4)

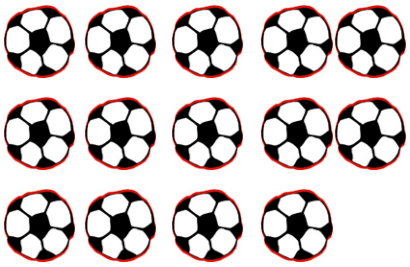

5)

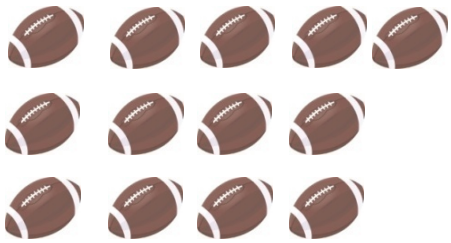

6)

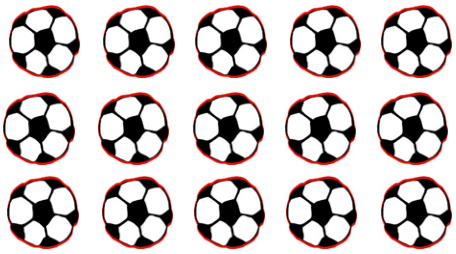

7)

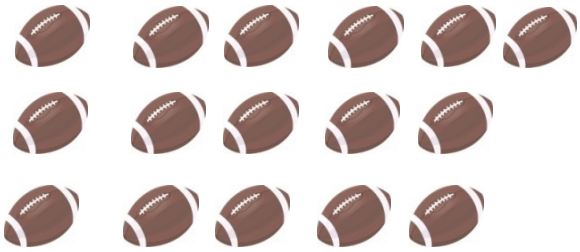

8)

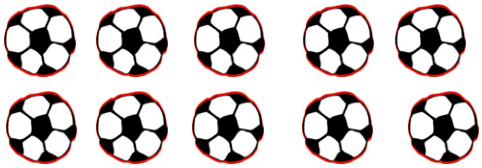

9)

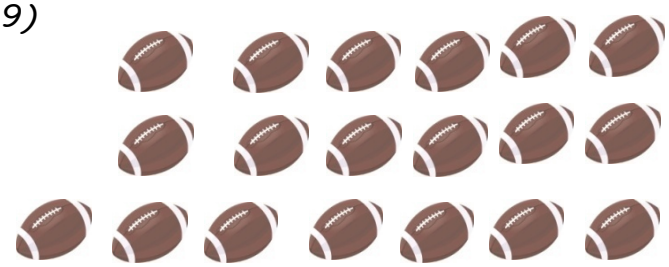

10)

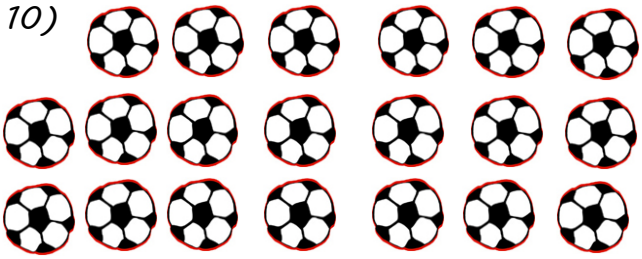

Tons of Free Math Worksheets at: © www.mathworksheetsland.com

Name _____ Date _____

Topic: Visual place number: *Worksheet 3*

A. Count the groups of ten and the singles.

Add them together.

1)

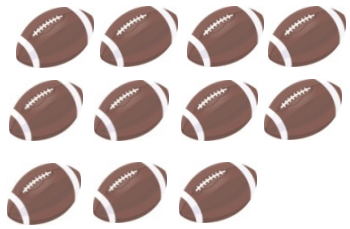

2)

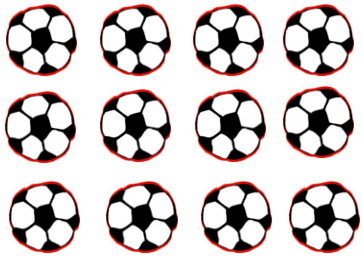

3)

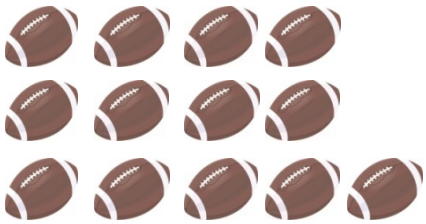

4)

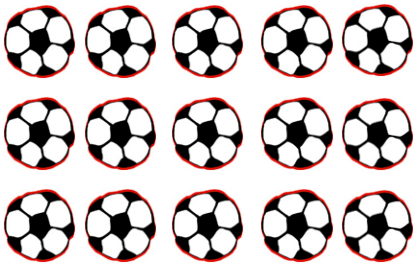

5)

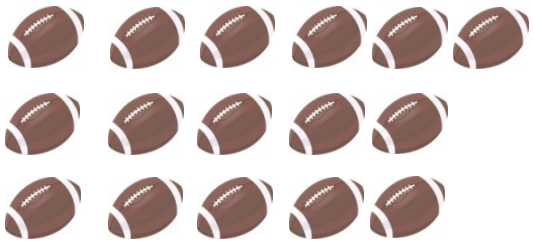

6)

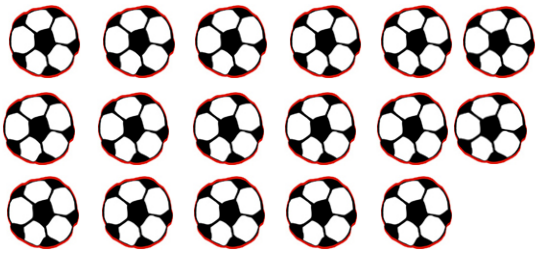

7)

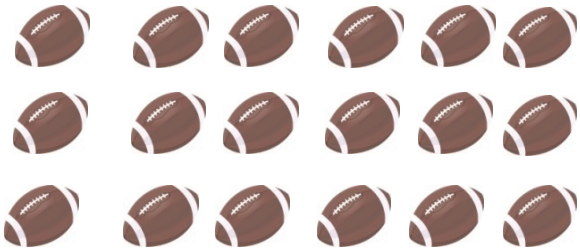

8)

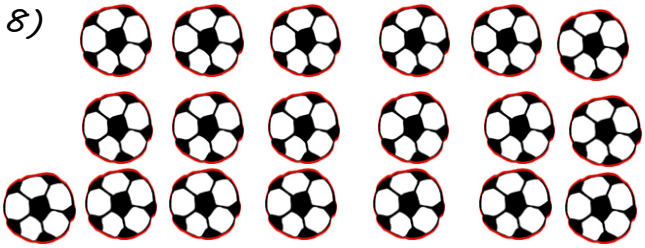

9)

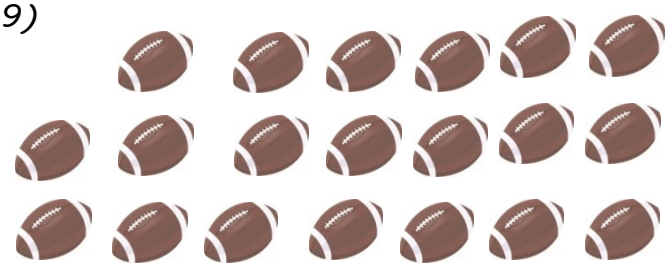

10)

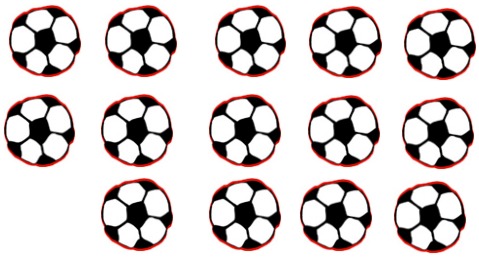

Tons of Free Math Worksheets at: © www.mathworksheetsland.com

Name _____ Date _____

Topic: Visual place number: *Worksheet 4*

A. Count the groups of ten and the singles.

Add them together.

1)

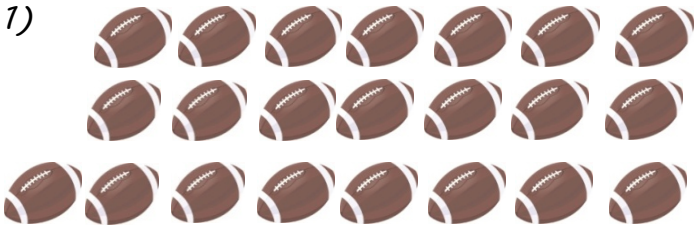

2)

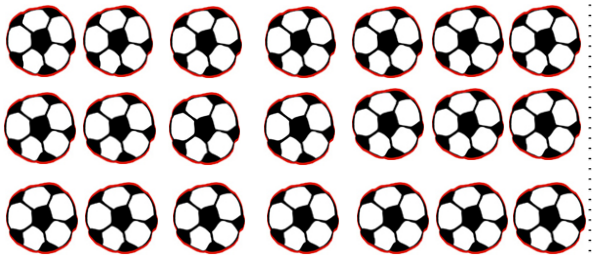

3)

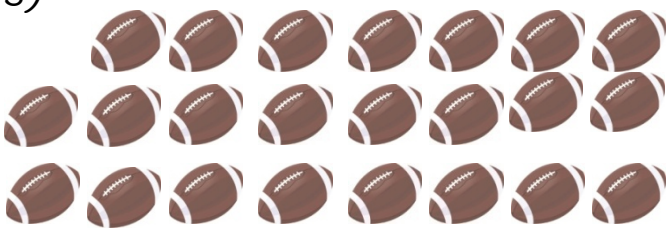

4)

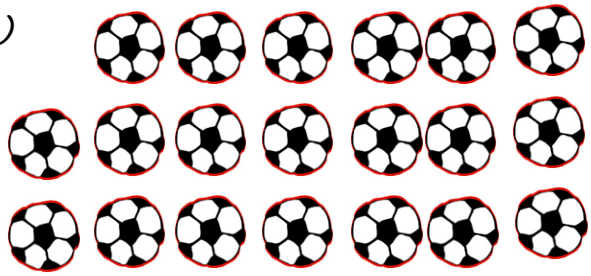

5)

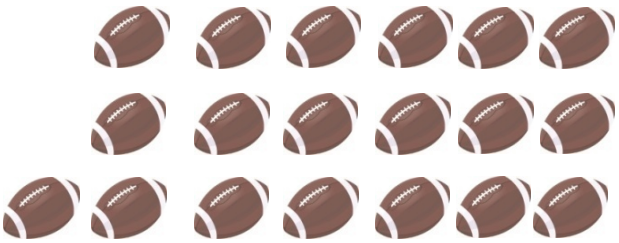

6)

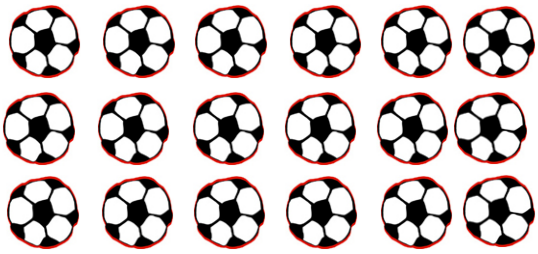

7)

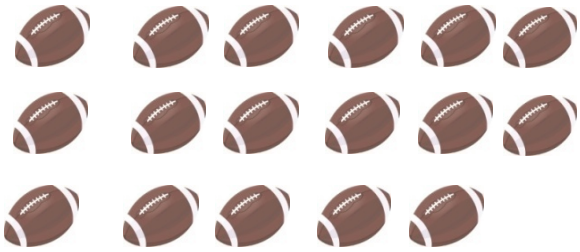

8)

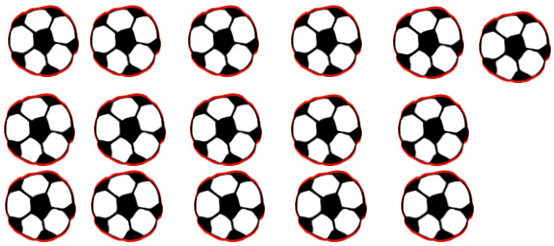

9)

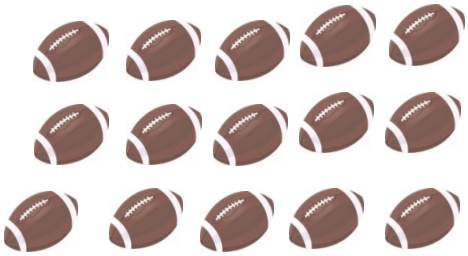

10)

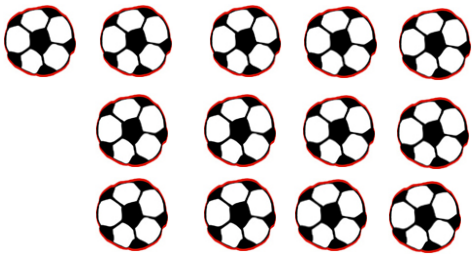

Tons of Free Math Worksheets at: © www.mathworksheetsland.com

Name _____ Date _____

Topic: Visual place number: *Worksheet 5*

A. Count the groups of ten and the singles.

Add them together.

1)

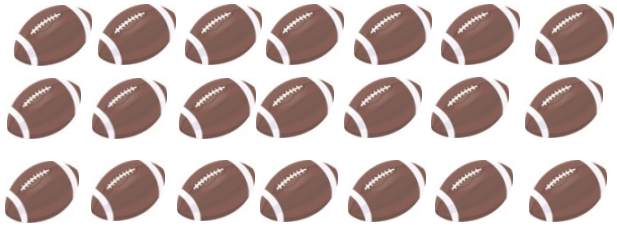

2)

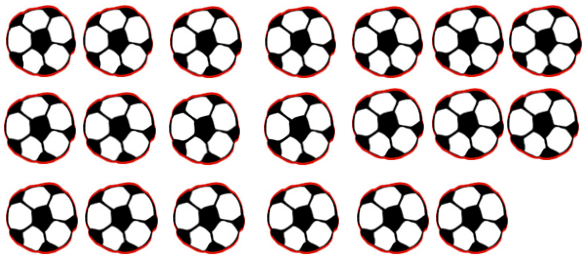

3)

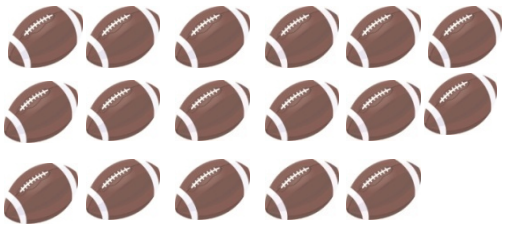

4)

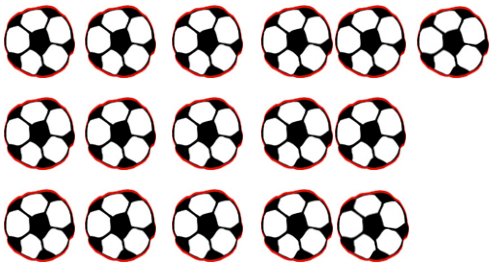

5)

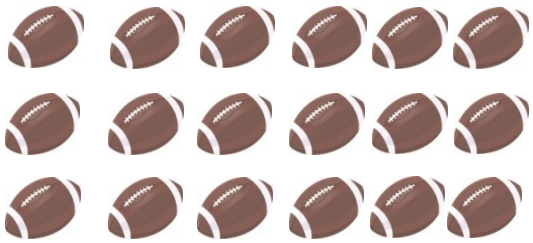

6)

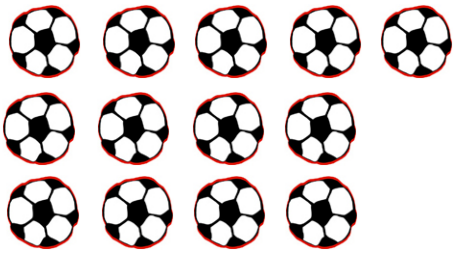

7)

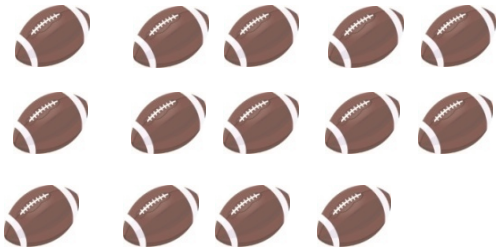

8)

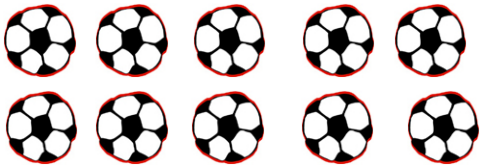

9)

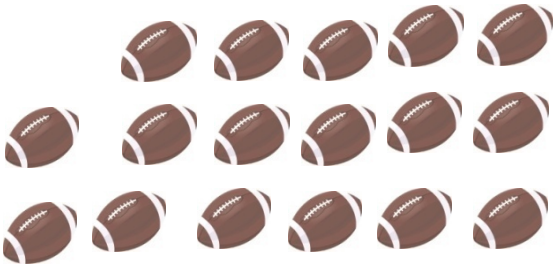

10)

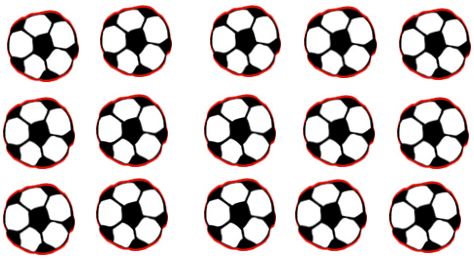

Tons of Free Math Worksheets at: © www.mathworksheetsland.com