Name _____ Date _____

Grouping: Worksheet 1

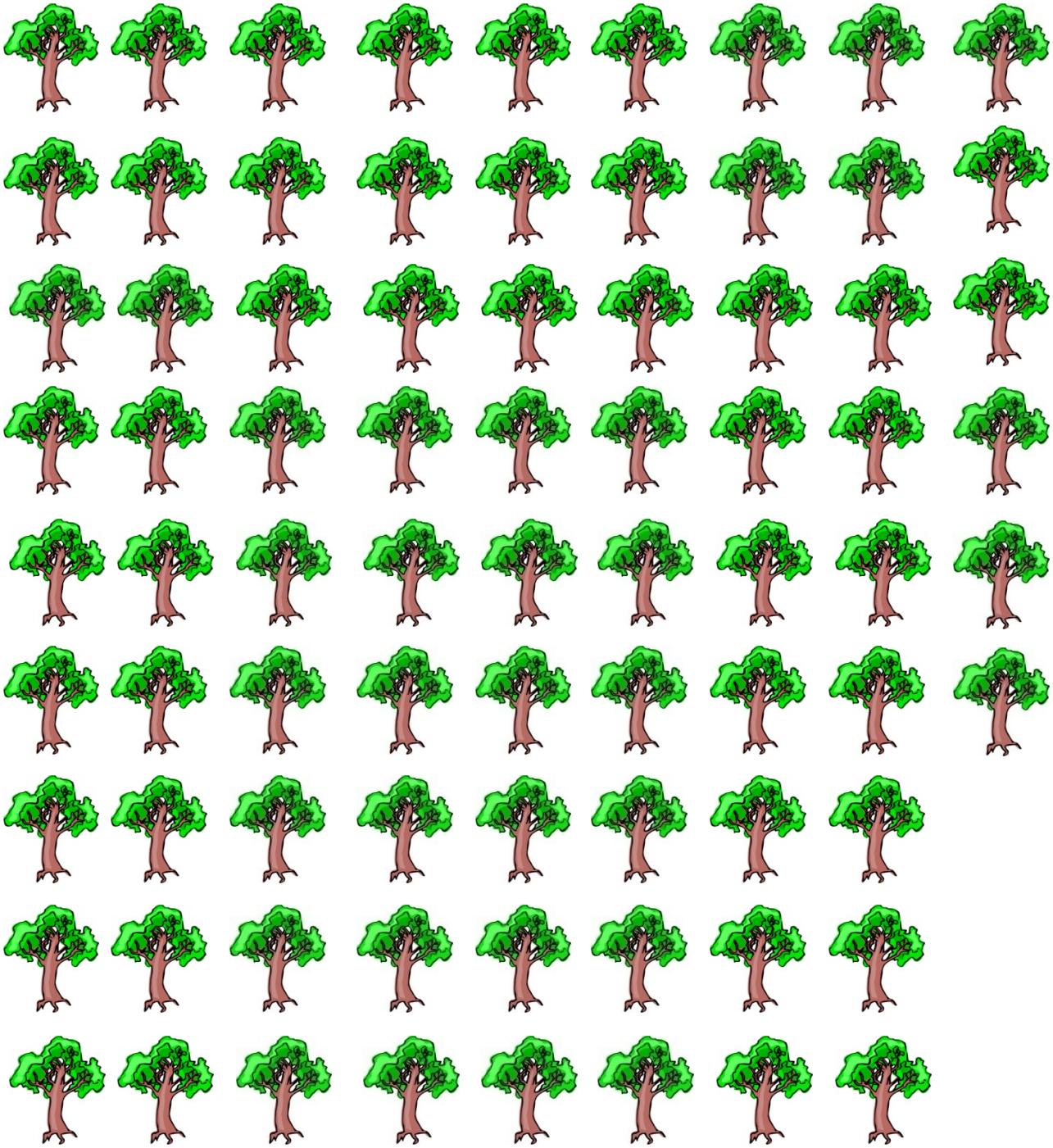

Topic- A. Write in how many groups of ten you have and count up how many trees you have remaining.

There are ___ groups of ten. There are ___trees.

Tons of Free Math Worksheets at: © www.mathworksheetsland.com

Name _____ Date _____

Grouping: Worksheet 2

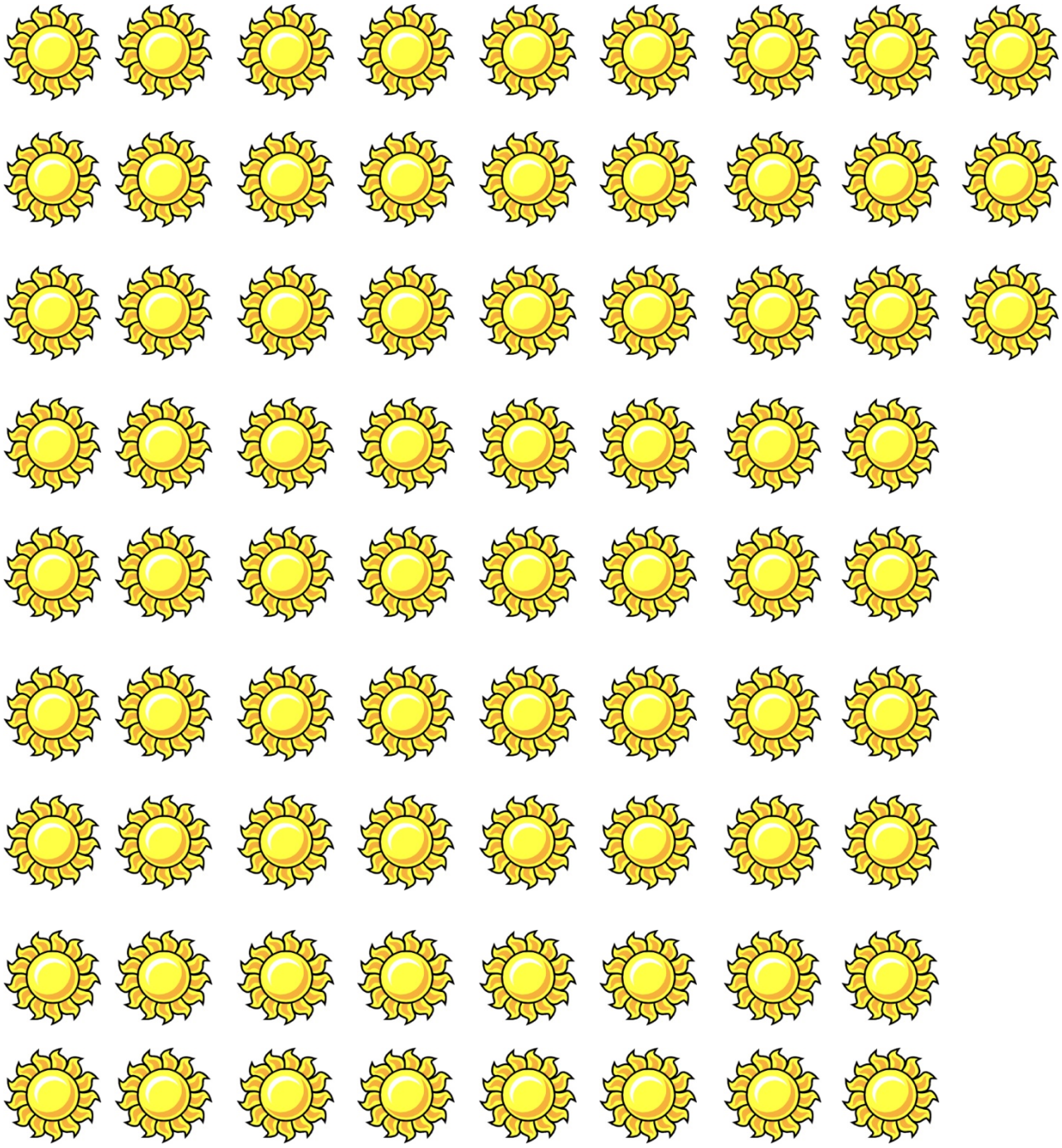

Topic- A. Write in how many groups of ten you have and count up how many sun you have remaining.

There are ___ groups of ten. There are __sun

Tons of Free Math Worksheets at: © www.mathworksheetsland.com

Name _____ Date _____

Grouping: Worksheet 3

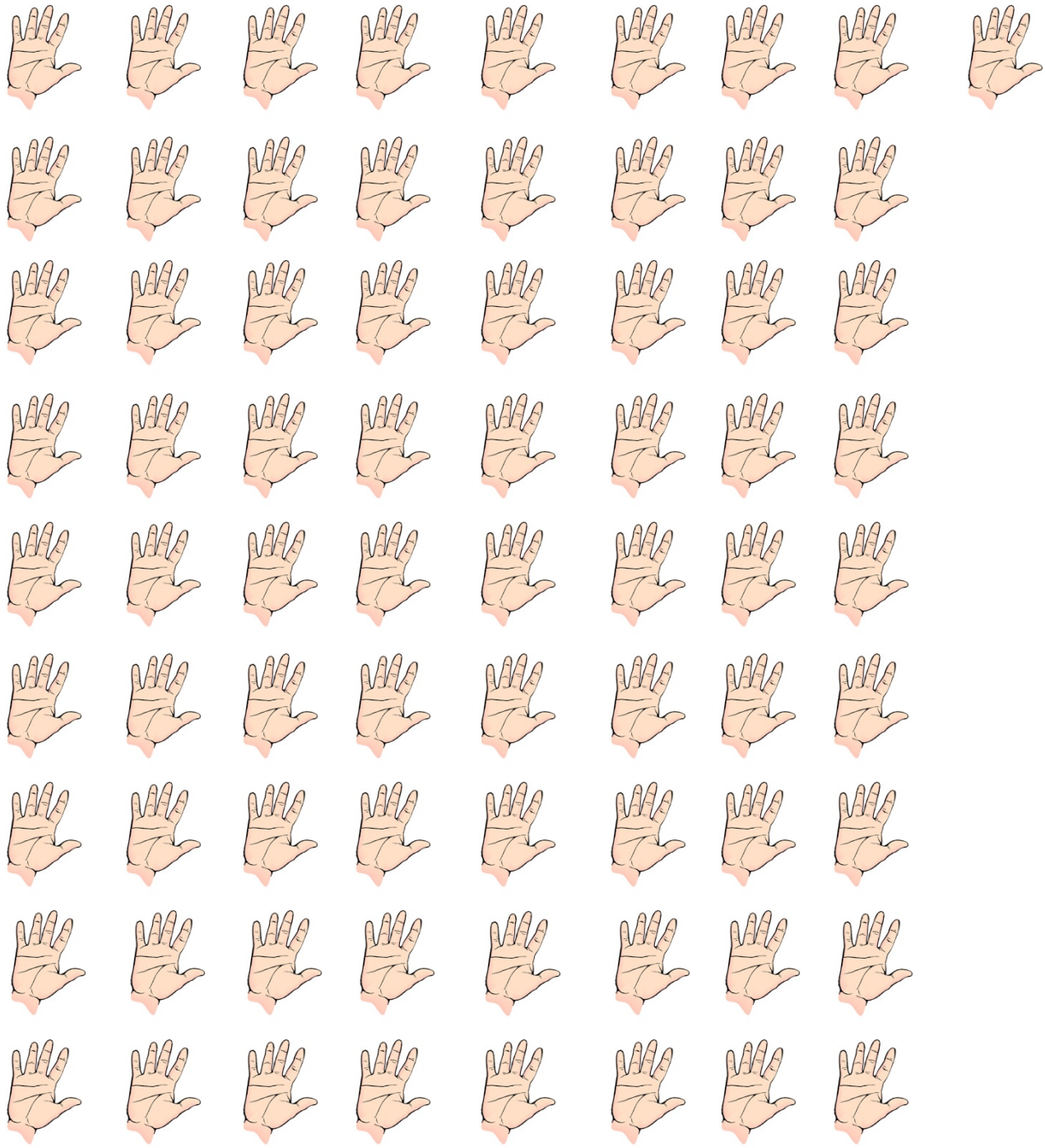

Topic- A. Write in how many groups of ten you have and count up how many hands you have remaining.

There are ___ groups of ten. There are __hands.

Tons of Free Math Worksheets at: © www.mathworksheetsland.com

Name _____ Date _____

Grouping: Worksheet 4

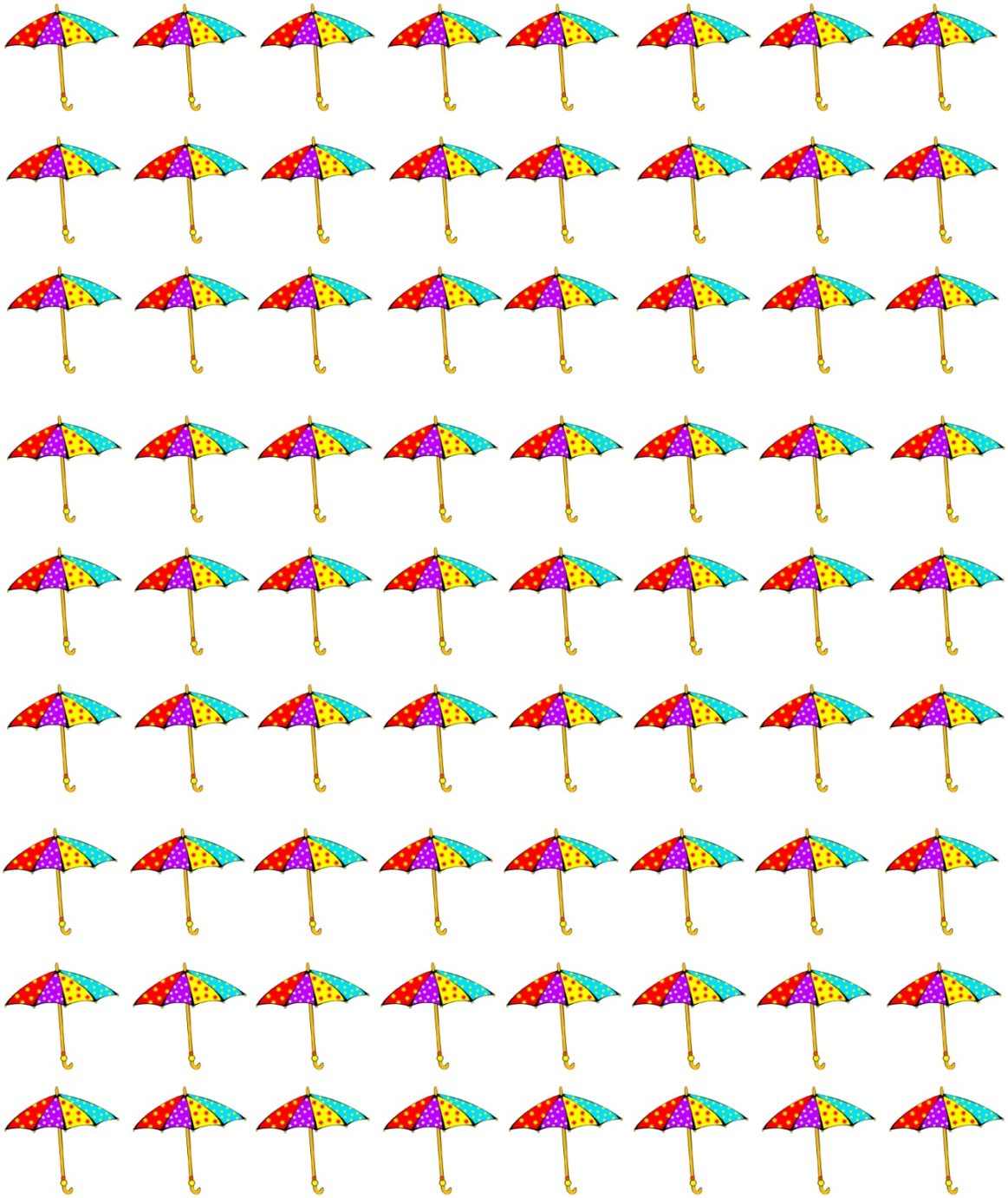

Topic- A. Write in how many groups of ten you have and count up how many umbrellas you have remaining.

There are ___ groups of ten. There are __umbrellas.

Tons of Free Math Worksheets at: © www.mathworksheetsland.com

Name _____ Date _____

Grouping: Worksheet 5

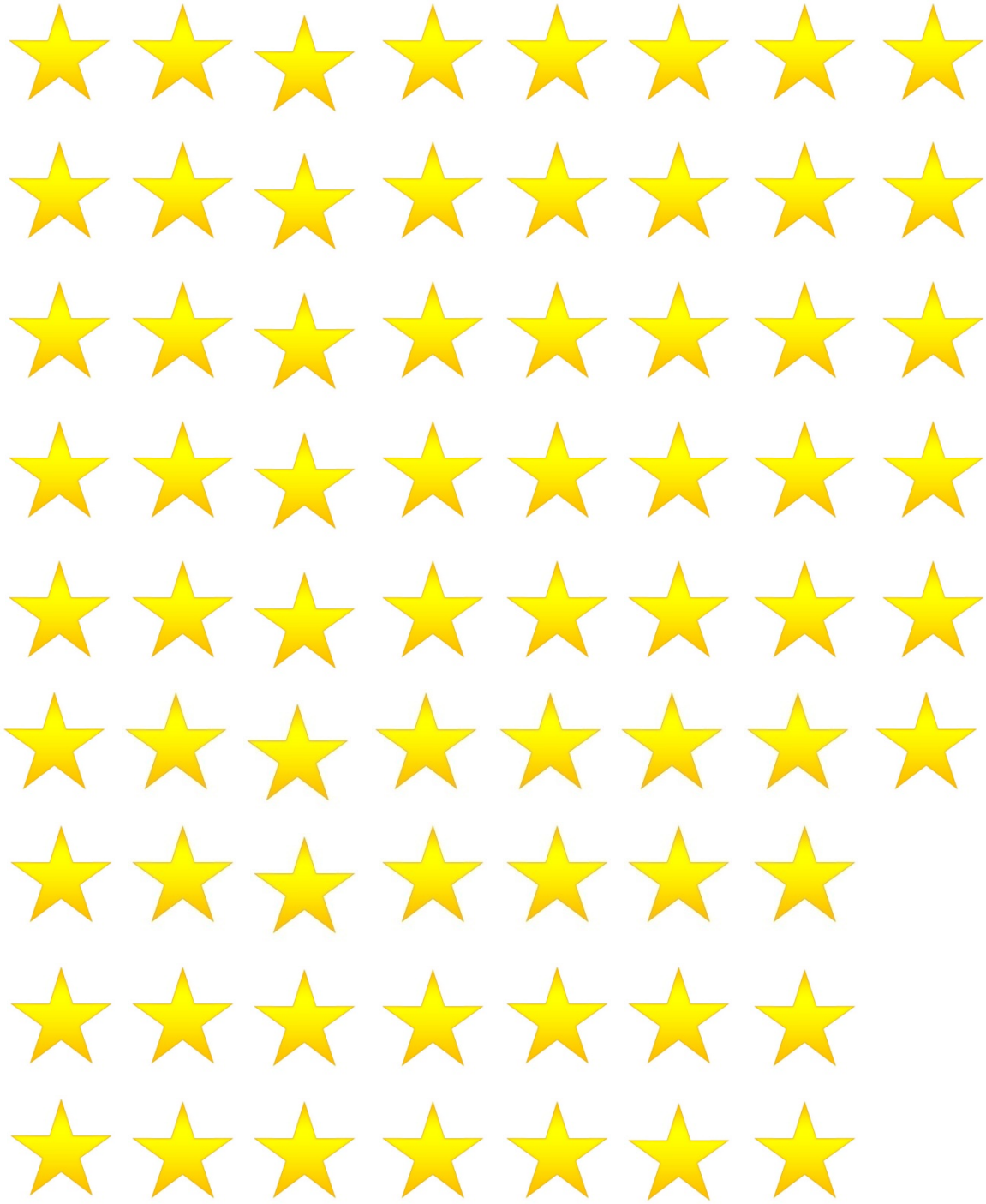

Topic- A. Write in how many groups of ten and the total number of stars.

There are ___ groups of ten. There are __stars.

Tons of Free Math Worksheets at: © www.mathworksheetsland.com