Name _____ Date _____

Subtraction and Unknown Addends (to 20)- Independent Practice Worksheet

Count the blank box. Solve the problems.

1.)

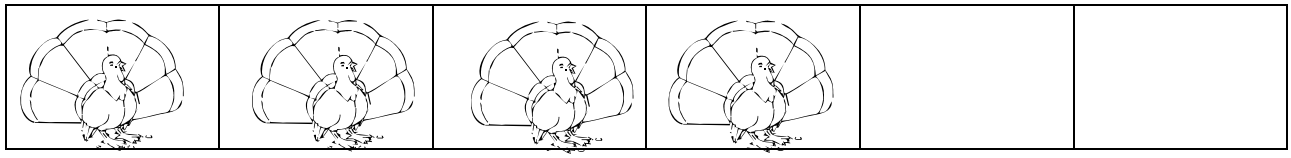

4 + __ = 6

2.)

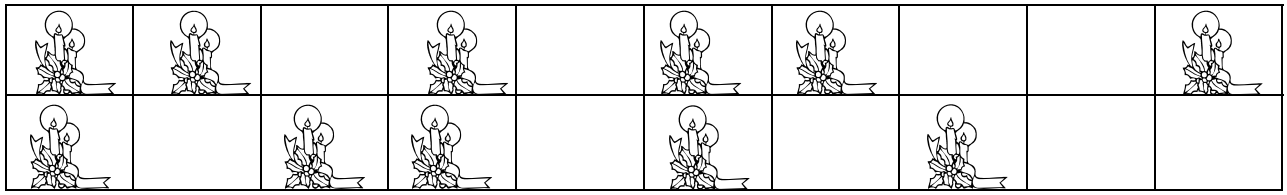

11 + __ = 20

3.)

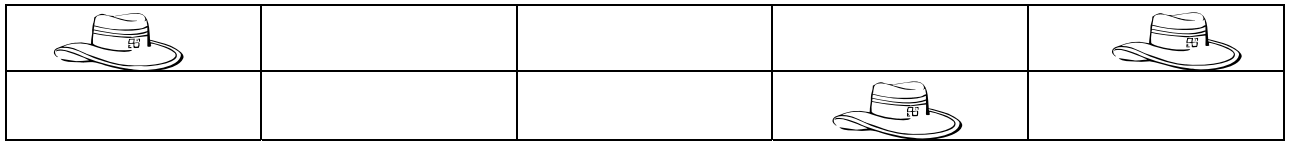

3 + ___ = 10

4.)

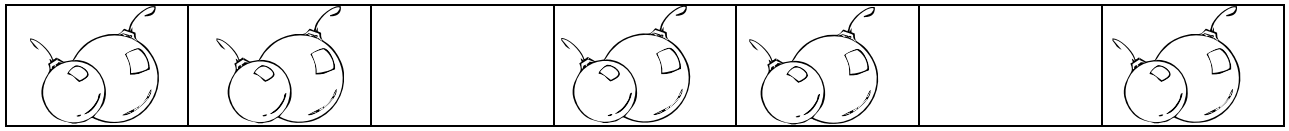

___ + 5 = 7

5.)

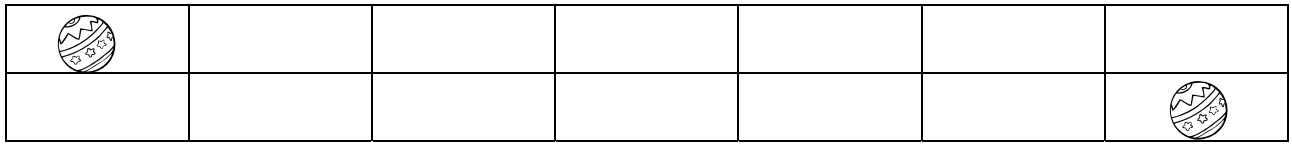

___ + 2 = 14

Tons of Free Math Worksheets at: © www.mathworksheetsland.com

Name _____ Date _____

6.)

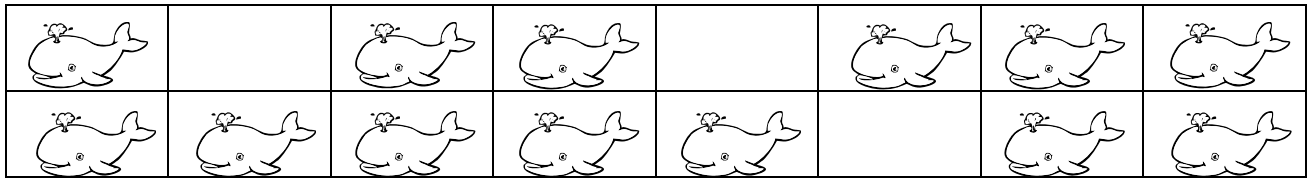

13 + ____ = 16

7.)

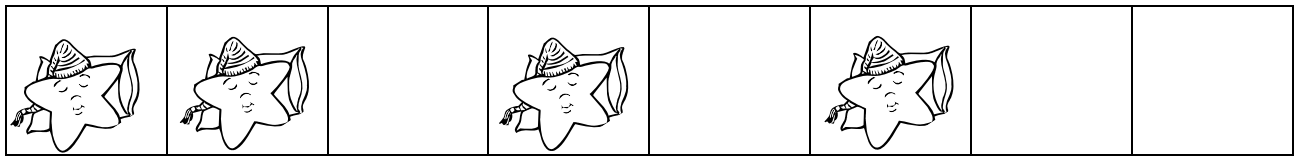

4 + ____ = 8

8.)

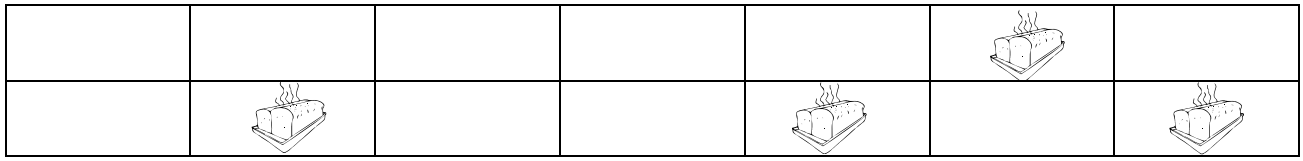

4 + ____ = 14

9.)

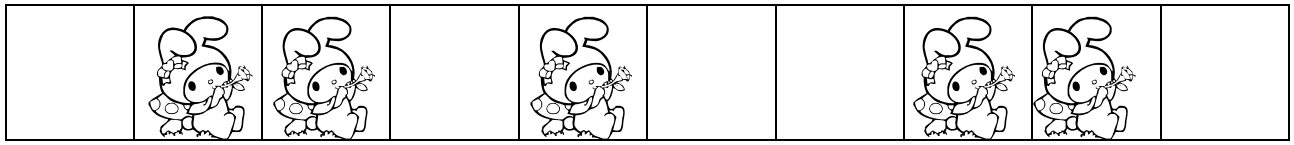

5 + ____ = 10

10.)

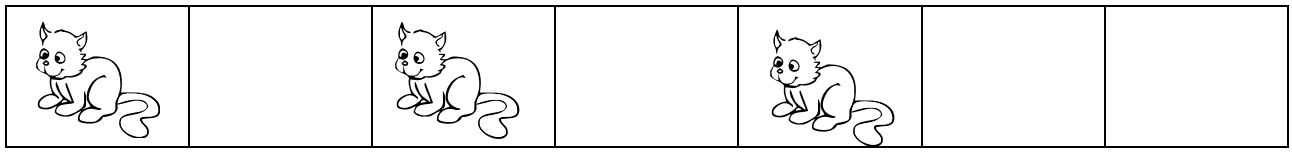

___ + 3 = 7

Tons of Free Math Worksheets at: © www.mathworksheetsland.com