Name _____ Date _____

Horizontal Subtraction Math Facts Story Problem Step-by-Step Lesson

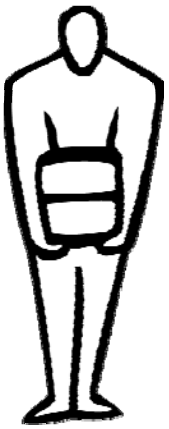

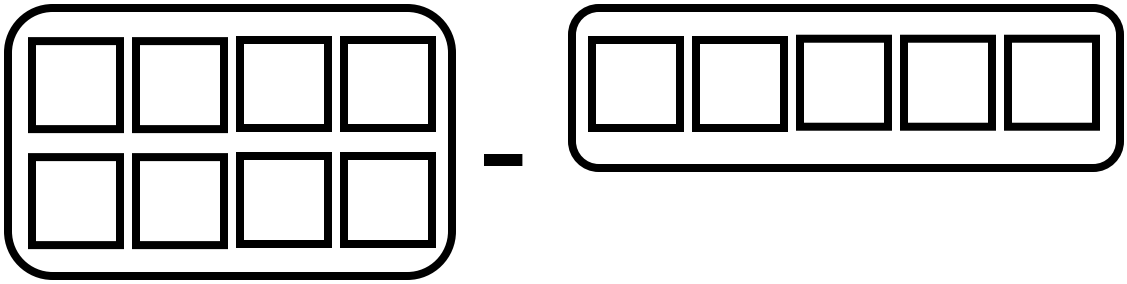

Mike was delivering packages. Mike started the day with 8 packages he delivered 5 packages, how many packages does he have left?

Explanation:

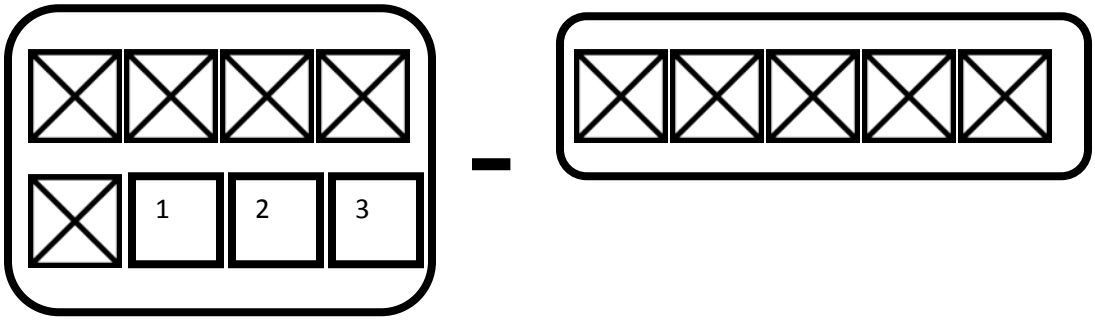

When you have objects drawn out in a subtraction problem, you can simply cross out the number of objects being subtracted. Take a look below. For every package we cross out, one package is being subtracted.

8 - 5 = 3 left over boxes

Tons of Free Math Worksheets at: © www.MathWorksheetsLand.com