Name _____ Date _____

Addition Word Problems to 20 Independent - Practice Worksheet

Complete all the problems. Make sure to draw pictures to help you solve the problems.

1. The camera store around the corner from Owen's house has 3 purple lenses, 3 red lenses, and 1 gold lens. How many lenses does the store have in all?

2. Kurt took a box of pushpins and counted how many there were of each color. There were 2 red pushpins, 4 blue pushpins, and 3 yellow pushpins. How many pushpins were there in all?

3. A game table store sold 1 ping pong table, 2 foosball tables, and 2 bubble hockey games. How many game tables did the store sell in all?

4. The jewelry store in the mall has 3 silver bracelets, 2 gold bracelets, and 2 platinum bracelets. How many bracelets does the store have in all?

5. Tessa counted the construction vehicles at a construction site. She saw 5 dump trucks, 2 forklifts, and 2 bulldozers. How many construction vehicles did Tessa see at the construction site?

Tons of Free Math Worksheets at: © www.mathworksheetsland.com

Name _____ Date _____

6. Riya played a trivia game and earned 2 points on the history questions. She earned 5 points for answering science questions and 6 points for answering sports questions. How many points did Riya score in all?

7.The manager of a furniture store ordered 5 tables, 4 chairs, and 3 benches. How many wooden things did the manager order in all?

8.Samya collected flowers in the park. She collected 2 yellow rose, 5 lilies, and 7 marigold. How many flowers did Samya collect in all?

9.Kallie went on a tour around India. First, she spent 7 days in Delhi and 2 days in Goa. Then she went to Mumbai for 1 day. How long was Kallie's tour?

10.Tom cleaned up the office and found 3 blue pens, 3 bags, and 6 Cds. How many things did Tom find in the office?

Tons of Free Math Worksheets at: © www.mathworksheetsland.com