Name _____ Date _____

## Telling Time – Half and Whole Hour Practice Worksheet

1 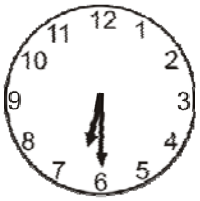 _____

2 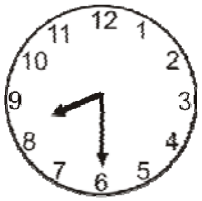 _____

3 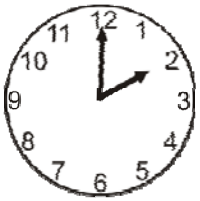 _____

4 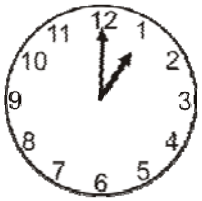 _____

5 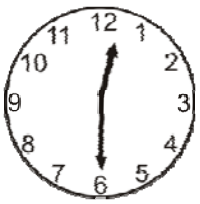 _____

6 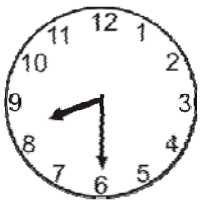 _____

7 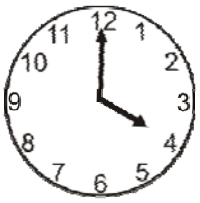 _____

8 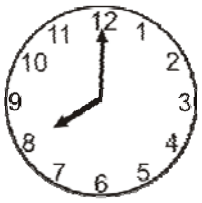 _____

Tons of Free Math Worksheets at: © www.mathworksheetsland.com

Name _____ Date _____

## Answer Key

| | | | |
|---|---|---|---|
| 1 | Half past 6 | 2 | Half past 8 |
| 3 | 2 o'clock | 4 | 1 o'clock |
| 5 | Half past 12 | 6 | Half past 8 |
| 7 | 4 o'clock | 8 | 8 o'clock |

Tons of Free Math Worksheets at: © www.mathworksheetsland.com