Name _____ Date _____

Picture Subtraction - Independent Practice Worksheet

Write a subtraction equation that goes with each problem. Solve each equation.

1. 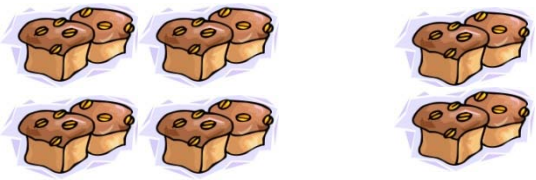

_____ — _____ = _____

2. 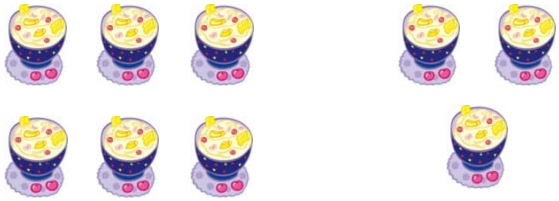

_____ — _____ = _____

3. 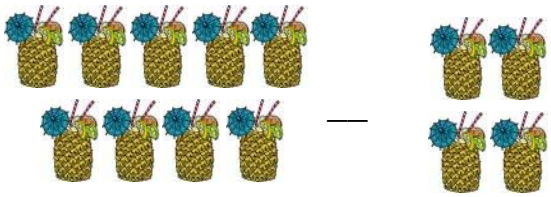

_____ — _____ = _____

4. 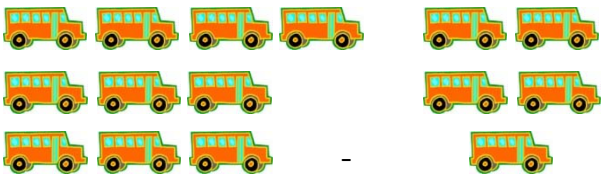

_____ - _____ = _____

Tons of Free Math Worksheets at: © www.mathworksheetsland.com

Name _____ Date _____

5) 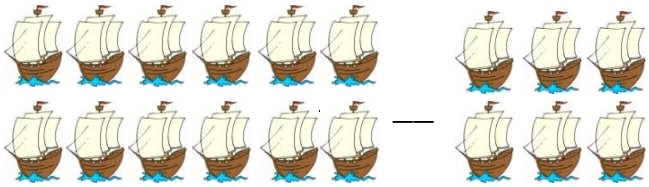

_____ - _____ = _____

6. 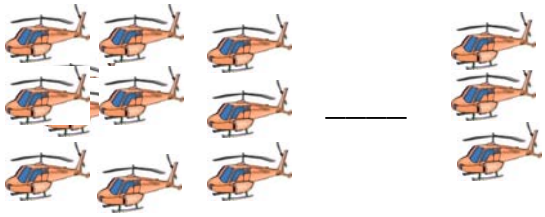

_____ - _____ = _____

7. 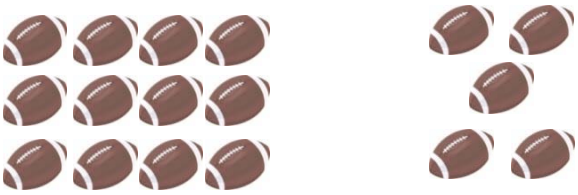

_____ - _____ = _____

8. 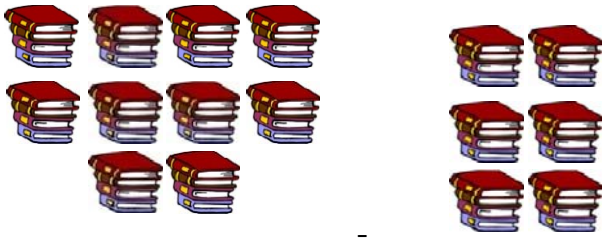

_____ - _____ = _____

9) 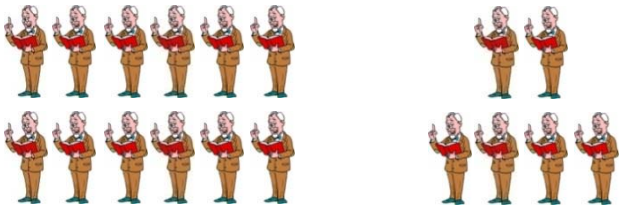

_____ - _____ = _____

Name _____ Date _____

10. 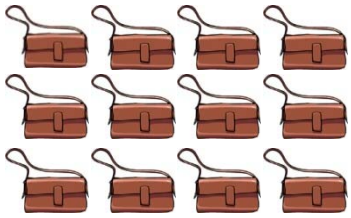 _____ 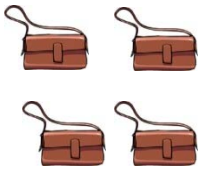

=

_____ _____ _____

Tons of Free Math Worksheets at: © www.mathworksheetsland.com