Name _____ Date _____

Who Weighs More or Less - Step-by-Step Lesson

a.

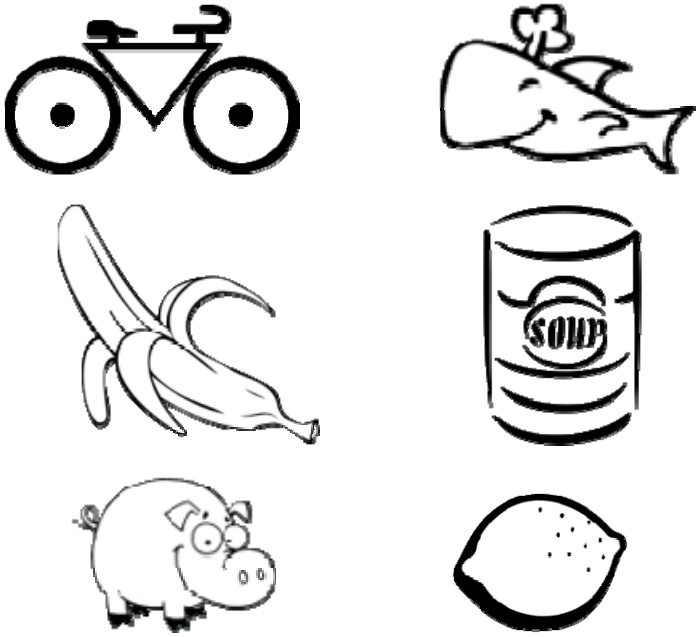

Circle the item that weighs more in each row.

b.

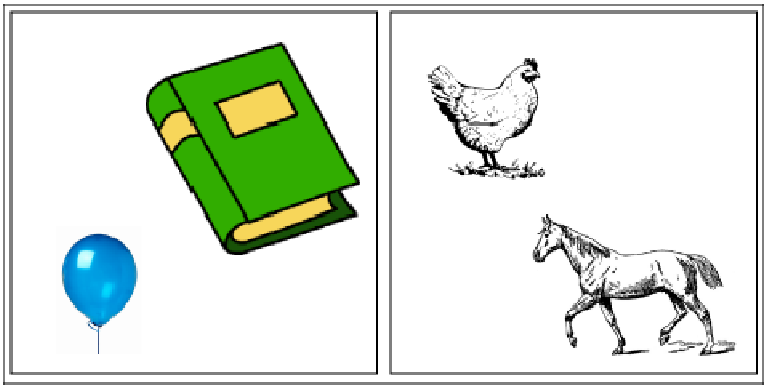

Circle the item that weighs less in each column.

Tons of Free Math Worksheets at: © www.mathworksheetsland.com

Name _____ Date _____

Explanation:

a.

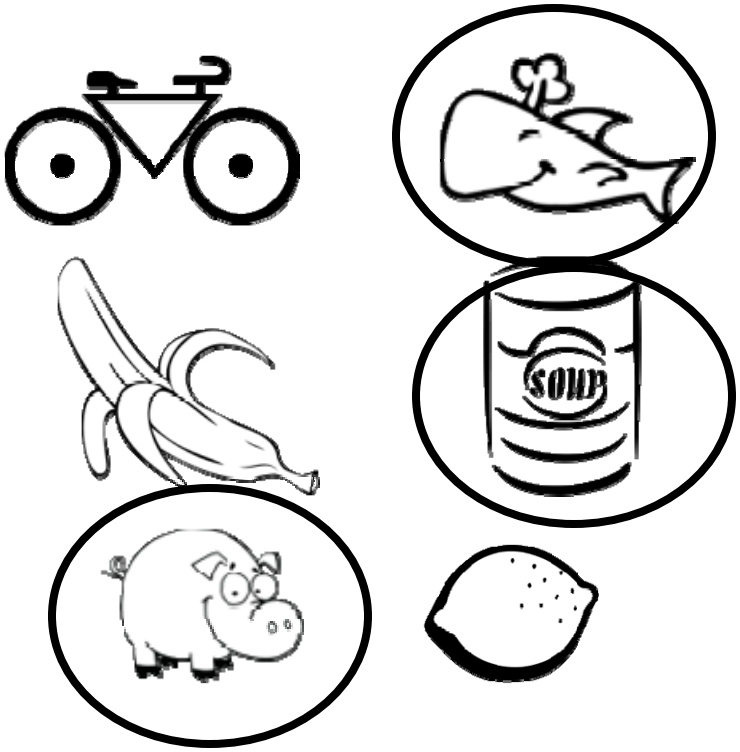

When determining the answers to problems like this I like to think about the concept of weight. I think to myself, "which of these would I definitely not want dropped on my foot?" Not that I want any of these dropped on my foot, but I would circle the item that I definitely don't want on my foot out of the two.

b.

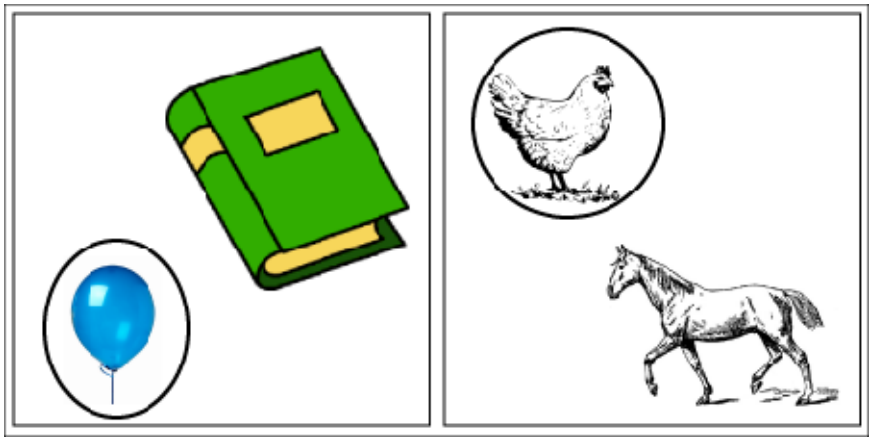

Now I think in the opposite. Which of these would hurt the least, if they were dropped on my foot.