Name _____ Date _____

Mom and Lots of Fruit Worksheet

My mom has to make salad and hence, has to shop for fruit. Put a mark under the matching article in the table corresponding to that article. Put the total in the box below.

Which fruit does she have the least of?

Name _____ Date _____

Answer Key

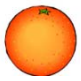	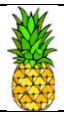	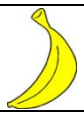	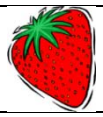
✓	✓	✓	✓
✓	✓	✓	✓
✓	✓	✓	✓
✓		✓	✓
✓		✓	
✓		✓	
✓		✓	
		✓	
		✓	
		✓	
7	3	10	4

Tons of Free Math Worksheets at: © www.mathworksheetsland.com