Name: _____

Reading Metric Volumes on Graduated Cylinders Worksheet

Note: Each mark on the graduated cylinder is 50 ml.

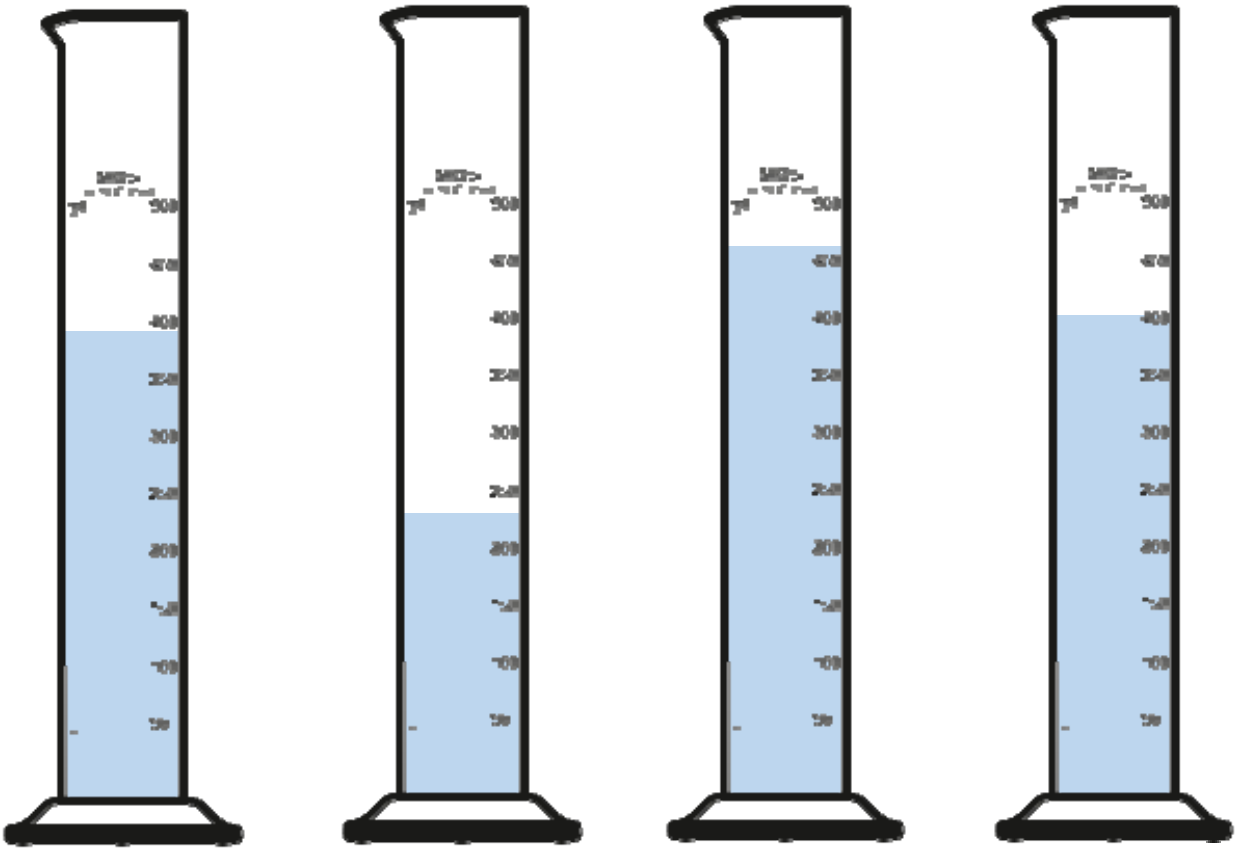

Scientists use metric units of measurement. For each test tube, write the volume below in milliliters (ml). Then, convert it to liters (1000 ml = 1 L)

_____ ml _____ ml _____ ml _____ ml

_____ L _____ L _____ L _____ L

Tons of Free Math Worksheets at: © www.mathworksheetsland.com